Please write clearly in block capitals.

Centre number | | | | | | Candidate number | | | | |

Surname _____

Forename(s) _____

Candidate signature _____
I declare this is my own work.

A-level
PSYCHOLOGY

Paper 2 Psychology in context

Time allowed: 2 hours

Materials
For this paper you may use:
- a calculator.

Instructions
- Use black ink or black ball-point pen.
- Fill in the boxes at the top of this page.
- Answer **all** questions. You must answer the questions in the spaces provided. Do **not** write outside the box around each page or on blank pages.
- If you need extra space for your answer(s), use the lined pages at the end of this book. Write the question number against your answer(s).
- Do all rough work in this book. Cross through any work you do not want to be marked.

Information
- The marks for questions are shown in brackets.
- The maximum mark for this paper is 96.
- Questions should be answered in continuous prose. You will be assessed on your ability to:
  – use good English
  – organise information clearly
  – use specialist vocabulary where appropriate.

For Examiner's Use	
Section	Mark
A	
B	
C	
TOTAL	

Do not write outside the box

Section A

Approaches in psychology

Answer **all** questions in this section.

0 1 Describe psychosexual stages as outlined in the psychodynamic approach.

[6 marks]

Extra space

Do not write outside the box

0 2 At a local school, teachers took part in Active Lifestyle Week to encourage students to become more active. The week involved daily staff netball matches during breaktimes and a step count challenge.

Two of the teachers were talking at the end of the week. Miss Honey said, "That was such a great week! I felt proud to win the staff step count challenge and receive the medal in assembly and demonstrate the joy of sport. My students loved watching us compete, I really think it will inspire them to be more active themselves!"

Mrs Wilson replied, "It's alright for you, you're young and the students like you. My students were so embarrassed to see me tripping over in netball. I think I may have put them off sport forever!"

Apart from mediational processes, use your knowledge of social learning theory to explain Miss Honey's and Mrs Wilson's comments.

[6 marks]

Extra space

Do not write outside the box

0 3 Whether or not students learn to be more active could depend on mediational processes.

Explain how mediational processes might be involved in the students becoming more active.

[4 marks]

0 4 Discuss self-actualisation **and/or** conditions of worth in explaining human behaviour.

[8 marks]

Do not write outside the box

Extra space

Do not write outside the box

24

Do not write outside the box

Section B

Biopsychology

Answer **all** questions in this section.

Only **one** answer per question is allowed.

For each question completely fill in the circle alongside the appropriate answer.

CORRECT METHOD ⬬ WRONG METHODS

If you want to change your answer you must cross out your original answer as shown.

If you wish to return to an answer previously crossed out, ring the answer you now wish to select as shown.

0 5 Which of the following neurons carries electrical impulses towards the brain?

Shade **one** box only.

[1 mark]

A Interneuron

B Motor neuron

C Relay neuron

D Sensory neuron

0 6 Which **one** of the following is **not** a way of studying the brain?

Shade **one** box only.

[1 mark]

A Electrocardiogram (ECG)

B Electroencephalogram (EEG)

C Event-related potentials (ERPs)

D Functional magnetic resonance imaging (fMRI)

Do not write outside the box

0 7 Describe the divisions of the nervous system.

[6 marks]

Extra space

Do not write outside the box

0 8 Discuss localisation of function in the brain.

[16 marks]

You may use this space to plan your answer.

Do not write outside the box

Do not write outside the box

Extra space

Do not write outside the box

24

Do not write outside the box

Section C

Research methods

Answer **all** questions in this section.

A controlled observation was designed to compare the social behaviours of pre-school children of working parents and pre-school children of stay-at-home parents. The sample consisted of 100 children aged three, who were observed separately. Half of the children had working parents and the other half had stay-at-home parents.

The observation took place in a room which looked like a nursery, with a variety of toys available. In the room, there were four children and one supervising adult. Their behaviour was not recorded.

Each child participant was brought into the room and settled by their parent. The parent then left to sit outside. Each child participant's behaviour was observed covertly for five minutes while they played in the room.

The observation was conducted in a controlled environment and a standardised script was used when the children and their parents arrived.

0 9 Explain why the researcher used a controlled observation **and** a standardised script in this study.

[4 marks]

1 0 Identify **one** limitation of controlled observations.

[1 mark]

Do not write outside the box

The researcher used two trained observers to record the social behaviours of each child during the observation.

1 1 Give **two** behavioural categories that the observers could have used in the observation to assess the pre-school children's social behaviour. Explain why your chosen categories are appropriate.

[4 marks]

1 2 Describe how the observers could use time sampling to record the social behaviour of each child during the five-minute period.

[4 marks]

Do not write outside the box

1 3 Explain **one** strength and **one** limitation of using time sampling for this observation.

[4 marks]

1 4 Explain how the reliability of the controlled observation could be assessed through inter-observer reliability.

[4 marks]

Turn over for the next question

Do not write outside the box

The data from the observation was summarised by converting the number of agreed observations into a total social behaviour score for each child.

The researcher then conducted a statistical test to identify whether there was a significant difference between the social behaviour scores for the children of stay-at-home parents and those of working parents.

1 5 Identify an appropriate statistical test that the researcher could use to analyse the social behaviour scores in this study. Explain **three** reasons for your choice in the context of this study.

[7 marks]

Extra space

Do not write outside the box

1 6 Explain **one** reason why collecting quantitative data could reduce the validity of this study.

[2 marks]

The findings of this study might have implications for the economy.

1 7 Explain **one or more** possible implications of this study for the economy.

[3 marks]

This study was written up as a scientific report.

1 8 Describe features of the abstract section in a scientific report.

[3 marks]

Turn over for the next question

Do not write outside the box

A new TV programme has been developed to increase positive social behaviours in pre-school children.

There is a proposal to carry out an experiment to compare the effects of the new TV programme and an existing TV programme, on positive social behaviours in pre-school children.

A sample of 500 pre-school children and their parents is available for the experiment. The parents have given consent for their children to take part in this experiment.

The experiment will take place over an 8-week period. Data on the children's social behaviours will be gathered from the parents using a self-report method.

1 9 Design the experiment to investigate whether watching the new TV programme leads to an increase in positive social behaviours in the children, compared with watching the existing TV programme.

In your answer you will gain credit for providing appropriate details of the following:

- the type of experimental design, with justification
- a self-report method of data collection, with justification
- how to control **one** extraneous variable, with justification as to why this would need to be controlled.

[12 marks]

You may use this space to plan your answer.

Do not write outside the box

Turn over ►

Do not write outside the box

Extra space

Do not write outside the box

END OF QUESTIONS

48

Do not write outside the box

There are no questions printed on this page

DO NOT WRITE ON THIS PAGE
ANSWER IN THE SPACES PROVIDED

Do not write outside the box

Question number	**Additional page, if required.** **Write the question numbers in the left-hand margin.**

Do not write outside the box

Question number	**Additional page, if required.** **Write the question numbers in the left-hand margin.**

Copyright information

For confidentiality purposes, all acknowledgements of third-party copyright material are published in a separate booklet. This booklet is published after each live examination series and is available for free download from www.aqa.org.uk.

Permission to reproduce all copyright material has been applied for. In some cases, efforts to contact copyright-holders may have been unsuccessful and AQA will be happy to rectify any omissions of acknowledgements. If you have any queries please contact the Copyright Team.

Copyright © 2022 AQA and its licensors. All rights reserved.