Please write clearly in block capitals.

Centre number | | | | | | Candidate number | | | | |

Surname _____

Forename(s) _____

Candidate signature _____
I declare this is my own work.

GCSE
PHYSICS

F

Foundation Tier Paper 2

Time allowed: 1 hour 45 minutes

Materials
For this paper you must have:
- a ruler
- a scientific calculator
- a protractor
- the Physics Equations Sheet (enclosed).

Instructions
- Use black ink or black ball-point pen. Pencil should only be used for drawing.
- Fill in the boxes at the top of this page.
- Answer **all** questions in the spaces provided.
- Do not write outside the box around each page or on blank pages.
- Do all rough work in this book. Cross through any work you do not want to be marked.
- If you need extra space for your answer(s), use the lined pages at the end of this book. Write the question number against your answer(s).
- In all calculations, show clearly how you work out your answer.

Information
- The maximum mark for this paper is 100.
- The marks for questions are shown in brackets.
- You are expected to use a calculator where appropriate.
- You are reminded of the need for good English and clear presentation in your answers.

For Examiner's Use	
Question	Mark
1	
2	
3	
4	
5	
6	
7	
8	
9	
TOTAL	

Do not write outside the box

Answer **all** questions in the spaces provided.

0 1 When two magnets are close together they exert a force on each other.

0 1 . 1 Complete **Table 1** to show if the magnets would attract or repel.

[2 marks]

Tick (✓) **one** box in **each** row.

Table 1

	Attract	Repel
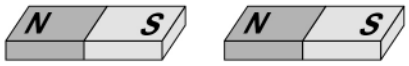		
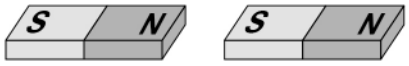		
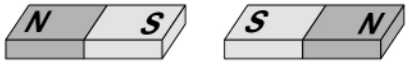		
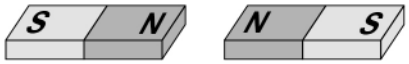		

Do not write outside the box

0 1 . 2

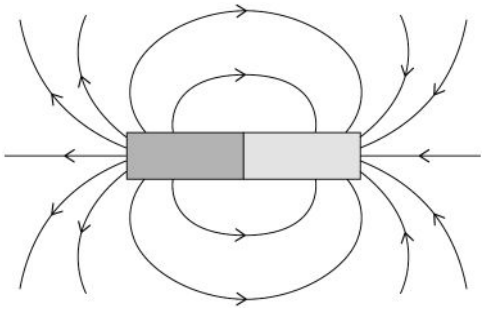

Figure 1

Figure 1 shows the magnetic field around a bar magnet.

Which statements are true for the magnetic field shown in **Figure 1**?

[2 marks]

Tick (✓) **two** boxes.

The magnetic field gets weaker further from the magnet. ☐

The magnetic field is strongest at the poles. ☐

The magnetic field is uniform away from the poles. ☐

The magnetic field lines all meet at a single point. ☐

The magnetic field lines point from south to north. ☐

Question 1 continues on the next page

Do not write outside the box

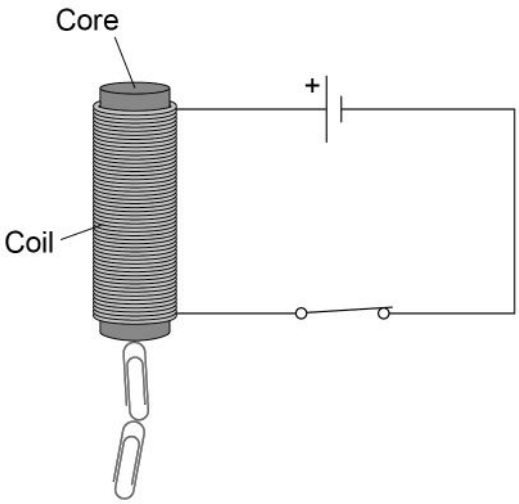

Figure 2

Figure 2 includes an electromagnet.

0 1 . 3 Which metal is used to make the core of the electromagnet?

[1 mark]

Tick (✓) **one** box.

Aluminium ☐

Copper ☐

Iron ☐

Magnesium ☐

0 1 . 4 Complete the sentence.

Choose the answer from the box.

[1 mark]

coil	**metal core**	**paper clip**

The switch is closed. There is a current in the _____.

Do not write outside the box

0 1 . 5 The number of turns on the coil is increased. The current remains the same.

How does this affect the strength of the magnetic field around the electromagnet?

[1 mark]

Tick (✓) **one** box.

The magnetic field would be stronger. ☐

The magnetic field would stay the same. ☐

The magnetic field would be weaker. ☐

0 1 . 6 The metal core was removed. The current remains the same.

How does this affect the strength of the magnetic field around the electromagnet?

[1 mark]

Tick (✓) **one** box.

The magnetic field would be stronger. ☐

The magnetic field would stay the same. ☐

The magnetic field would be weaker. ☐

8

Turn over for the next question

Do not write outside the box

0 2 Hailstones are small balls of ice. Hailstones form in clouds and fall to the ground.

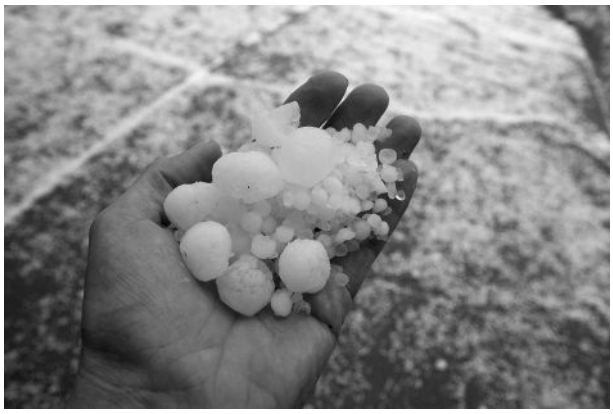

Figure 3

Figure 3 shows different-sized hailstones.

0 2 . 1 Which force causes the hailstones to fall to the ground?

[1 mark]

Tick (✓) **one** box.

Air resistance ☐

Gravitational force ☐

Magnetic force ☐

Tension ☐

Do not write outside the box

0 2 . 2 As the hailstones begin to fall they accelerate.

Which force increases as the hailstones accelerate?

[1 mark]

Tick (✓) **one** box.

Air resistance ☐

Gravitational force ☐

Magnetic force ☐

Tension ☐

0 2 . 3 After a short time hailstones fall at terminal velocity.

Which of the following statements is true at terminal velocity?

[1 mark]

Tick (✓) **one** box.

The hailstones begin to slow down. ☐

The mass of the hailstones increases. ☐

The resultant force on the hailstones is zero. ☐

Question 2 continues on the next page

Do not write outside the box

A scientist investigated how the terminal velocity of hailstones varies with their diameter.

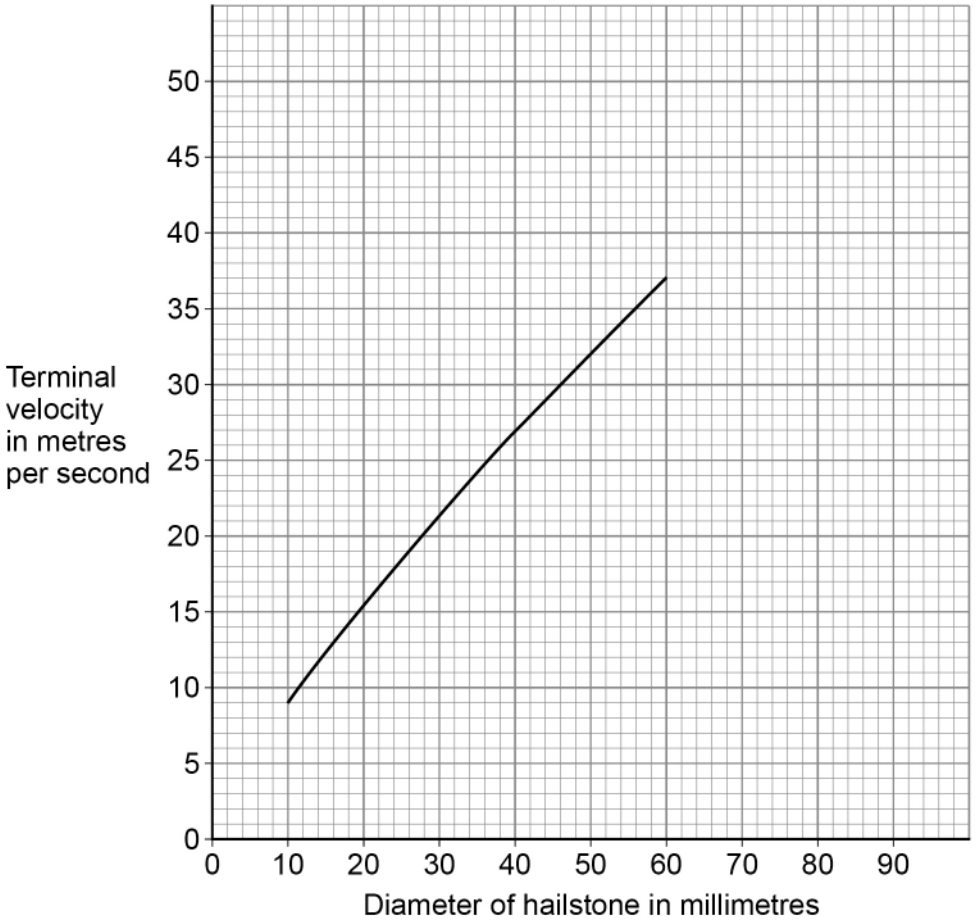

Figure 4

Figure 4 shows the results.

0 2 . 4 Estimate the terminal velocity for a hailstone with a diameter of 80 mm.

Show how you obtain your answer.

[2 marks]

_____

_____

_____

Terminal velocity = _____ m/s

Do not write outside the box

0 2 . 5 Give **one** reason why a hailstone with a large diameter has a greater terminal velocity than a hailstone with a smaller diameter.

[1 mark]

Tick (✓) **one** box.

It has a greater power. ☐

It has a greater pressure. ☐

It has a greater temperature. ☐

It has a greater weight. ☐

Question 2 continues on the next page

Do not write outside the box

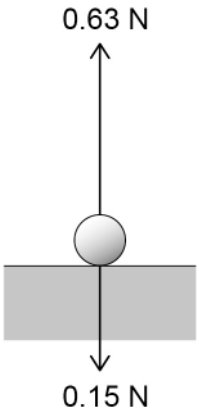

Figure 5

After falling, the hailstone hits the ground.

Figure 5 shows the forces acting on the hailstone at the moment it hits the ground.

0 2 . 6 What is the magnitude of the resultant force on the hailstone in **Figure 5**?

[1 mark]

Tick (✓) **one** box.

- 0.15 N ☐
- 0.48 N ☐
- 0.63 N ☐
- 0.78 N ☐

0 2 . 7 What is the direction of the resultant force on the hailstone in **Figure 5**?

[1 mark]

_____

8

Do not write outside the box

Turn over for the next question

DO NOT WRITE ON THIS PAGE
ANSWER IN THE SPACES PROVIDED

Do not write outside the box

0 3 The Sun is at the centre of our solar system.

0 3 . 1 What type of object is the Sun?

[1 mark]

_____

0 3 . 2 What is the name of the galaxy our solar system is part of?

[1 mark]

Tick (✓) **one** box.

Andromeda ☐

Milky Way ☐

Sombrero ☐

Tadpole ☐

Do not write outside the box

Table 2 gives information about some of the moons in our solar system.

Table 2

Moon	Radius in kilometres
Ganymede	2630
Titan	2570
Europa	1560
Charon	606

0 3 . 3 What is a moon?

[1 mark]

_____

0 3 . 4 A student researched the radius of some planets in the solar system.

radius of largest dwarf planet = 1190 km
radius of smallest planet = 2440 km

The student made the following conclusions:

1. dwarf planets are always smaller than moons
2. planets are always bigger than moons.

Give **one** reason why each of the student's conclusions is wrong.

Use the data given above and in **Table 2**.

[2 marks]

1 _____

_____

2 _____

_____

Question 3 continues on the next page

Do not write outside the box

The Earth's Moon and the International Space Station both orbit the Earth.

0 3 . 5 Give **one other** similarity and **one** difference between the orbit of the Earth's Moon and the orbit of the International Space Station.

[2 marks]

Similarity _____

_____

Difference _____

_____

0 3 . 6 Very few people have been to the International Space Station.

Suggest **one** reason why very few people have been to the International Space Station.

[1 mark]

_____

_____

_____

8

Do not write outside the box

Turn over for the next question

DO NOT WRITE ON THIS PAGE
ANSWER IN THE SPACES PROVIDED

Do not write outside the box

0 4

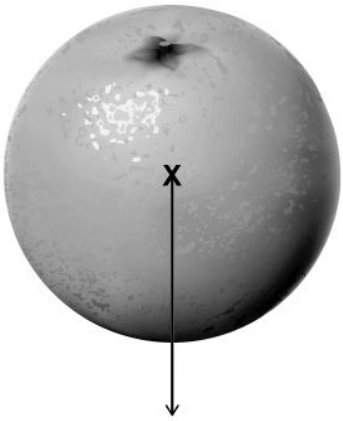

Figure 6

Figure 6 shows the weight of an orange acting from a point labelled **X**.

0 4 . 1 What name is given to point **X** in **Figure 6**?

[1 mark]

Tick (✓) **one** box.

Centre of force ☐

Centre of mass ☐

Centre of balance ☐

Centre of weight ☐

0 4 . 2 Weight and mass are not the same.

The relationship between weight and mass for an object can be written as:

$$\text{weight} \propto \text{mass}$$

Which sentence describes the relationship between weight and mass?

[1 mark]

Tick (✓) **one** box.

Weight is approximately equal to mass. ☐

Weight is directly proportional to mass. ☐

Weight is less than mass. ☐

Do not write outside the box

Figure 7 shows a balance used to measure the mass of 5 oranges.

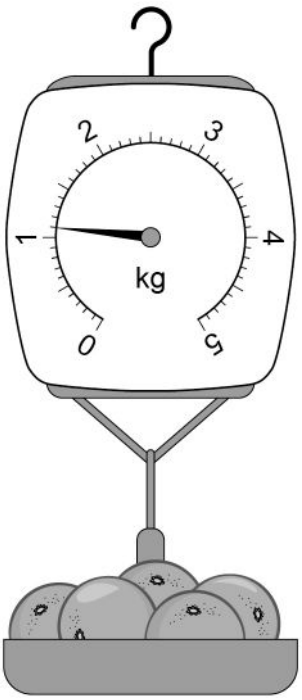

Figure 7

0 4 . 3 All 5 of the oranges have the same mass.

Determine the mass of 1 orange.

[2 marks]

Mass = _____ kg

0 4 . 4 Calculate the weight of 1 orange.

gravitational field strength = 9.8 N/kg

Use the equation:

weight = mass × gravitational field strength

[2 marks]

Weight = _____ N

Do not write outside the box

The balance shown in **Figure 7** contains a spring.

Figure 8 shows the spring with no force acting on it and with a force of 6.0 N acting on it.

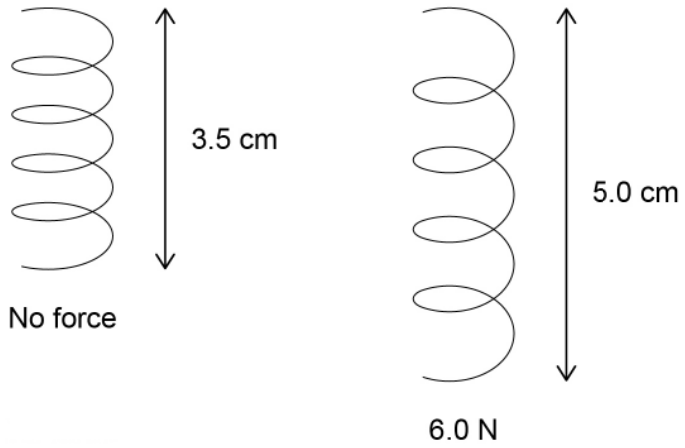

Figure 8

0 4 . 5 What is the extension of the spring when a force of 6.0 N acts on it?

[1 mark]

Tick (✓) **one** box.

0.015 m ☐

0.035 m ☐

0.050 m ☐

0.085 m ☐

0 4 . 6 Calculate the spring constant of the spring.

Use the equation:

$$\text{spring constant} = \frac{\text{force}}{\text{extension}}$$

[2 marks]

Spring constant = _____ N/m

Do not write outside the box

0 4 . 7 What will happen to the spring when the force is removed?

[1 mark]

_____

_____

10

Turn over for the next question

Do not write outside the box

0 5 Ultraviolet and visible light are both parts of the electromagnetic spectrum.

0 5 . 1 How does the speed of ultraviolet in a vacuum compare to the speed of visible light in a vacuum?

[1 mark]

Tick (✓) **one** box.

Ultraviolet travels at a faster speed than visible light. ☐

Ultraviolet travels at a slower speed than visible light. ☐

Ultraviolet travels at the same speed as visible light. ☐

0 5 . 2 **Figure 9** shows parts of the electromagnetic spectrum.

Figure 9

Radio waves	**A**	**B**	**C**	**D**	**X-rays**	**Gamma rays**

Which letters represent the positions of ultraviolet and visible light in the electromagnetic spectrum?

[2 marks]

Ultraviolet _____

Visible light _____

Do not write outside the box

0 5 . 3 **Table 3** shows the range of wavelengths for different types of ultraviolet.

Table 3

Type	**Range of wavelength in nanometres**
Ultraviolet **A** (UVA)	315–400
Ultraviolet **B** (UVB)	280–315
Ultraviolet **C** (UVC)	100–280

Determine which type of ultraviolet shown in **Table 3** has the largest range of wavelengths.

To gain full marks you must calculate the range of wavelengths for each type of ultraviolet.

[3 marks]

_____

_____

_____

_____

Type of ultraviolet with the largest range of wavelengths _____

Question 5 continues on the next page

Do not write outside the box

Figure 10 shows how different types of ultraviolet are absorbed by the ozone layer in the Earth's atmosphere.

Table 4 shows the relative ionising power from each type of ultraviolet.

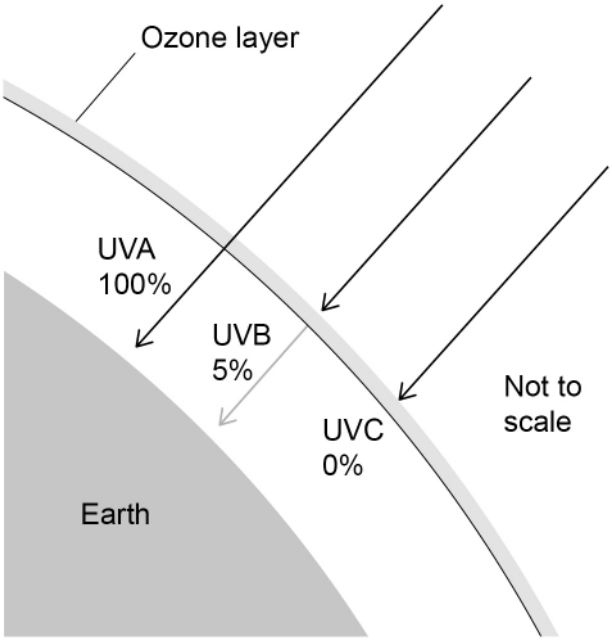

Figure 10

Table 4

Type	Relative ionising power
UVA	Low
UVB	Medium
UVC	High

0 5 . 4 Explain the importance of the ozone layer in reducing the risk to people from all types of ultraviolet.

Use **Figure 10** and **Table 4**.

[4 marks]

Do not write outside the box

0 5 . 5 The Sun emits visible light.

A student concludes that visible light is **not** absorbed by the ozone layer.

Give **one** piece of evidence that shows the student's conclusion is correct.

[1 mark]

_____

_____

0 5 . 6

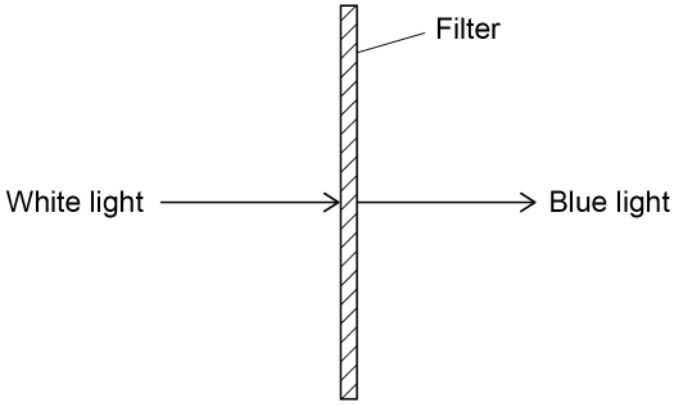

Figure 11

Figure 11 shows white light incident on a colour filter.

Complete the sentence.

Choose the answers from the box.

[2 marks]

absorbed	**radiated**	**reflected**	**refracted**	**transmitted**

When white light is incident on the filter, only blue light is _____

and all other colours of light are _____ .

13

Do not write outside the box

There are no questions printed on this page

DO NOT WRITE ON THIS PAGE
ANSWER IN THE SPACES PROVIDED

Do not write outside the box

0 6 The Earth is surrounded by an atmosphere.

0 6 . 1 The radius of the Earth is 6400 km.

Which of the following could be an approximate depth of the Earth's atmosphere?

[1 mark]

Tick (✓) **one** box.

100 km ☐

6400 km ☐

100 000 km ☐

640 000 km ☐

0 6 . 2 What state of matter is most of the Earth's atmosphere?

[1 mark]

Tick (✓) **one** box.

Gas ☐

Liquid ☐

Solid ☐

Question 6 continues on the next page

Do not write outside the box

Figure 12 shows how atmospheric pressure varies with height above sea level.

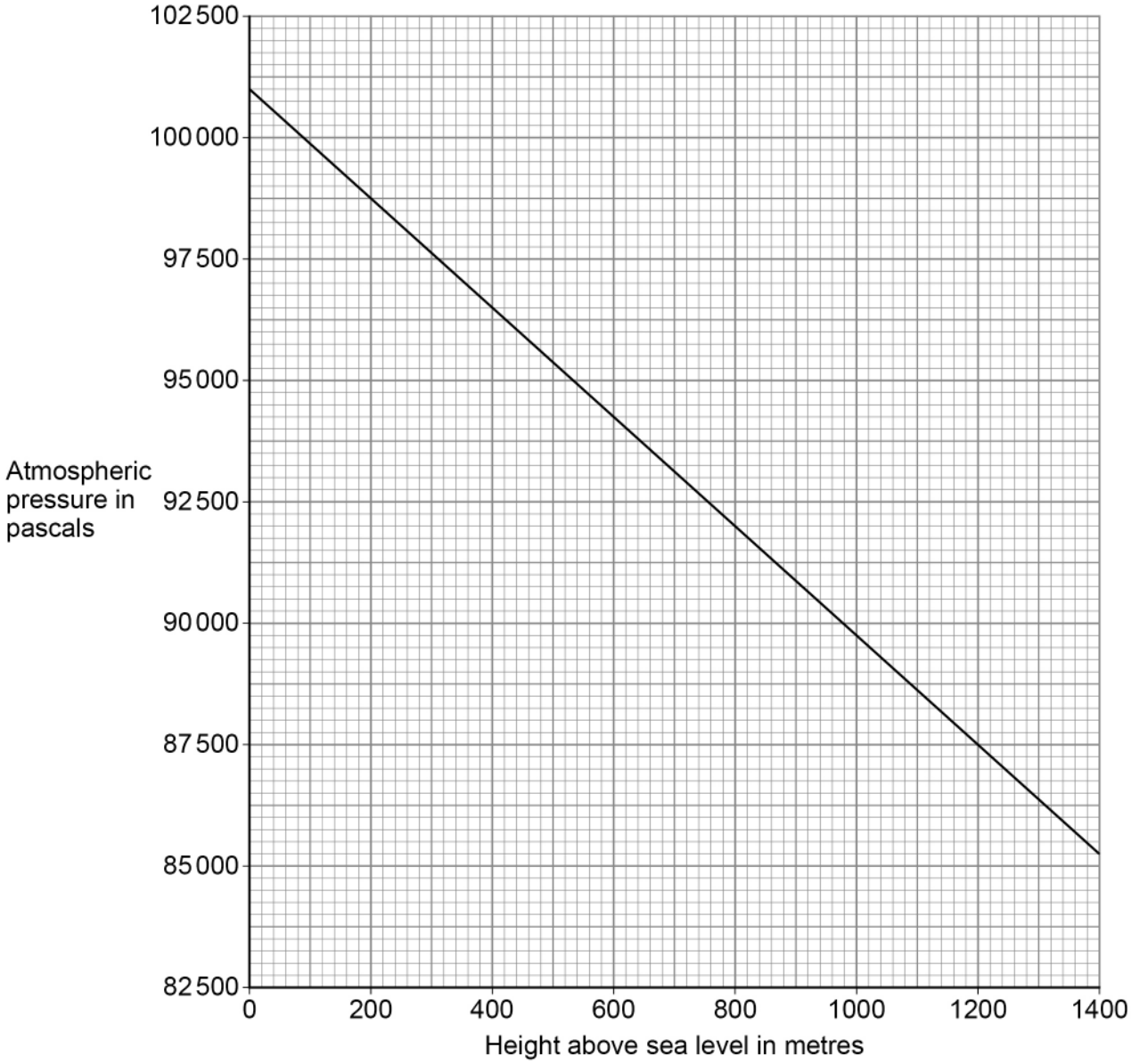

Figure 12

Do not write outside the box

0 6 . 3 The highest point above sea level in England is the top of a mountain called Scafell Pike.

The height above sea level of Scafell Pike is 978 m.

Determine the atmospheric pressure at the top of Scafell Pike.

Use **Figure 12**.

[1 mark]

Atmospheric pressure = _____ Pa

0 6 . 4 Determine the difference between the atmospheric pressure at sea level and at the top of Scafell Pike.

Use **Figure 12** and your answer from Question **06.3**

[1 mark]

Difference in atmospheric pressure = _____ Pa

0 6 . 5 A student climbs Scafell Pike.

Why does the atmospheric pressure decrease as the student climbs higher?

[2 marks]

Tick (✓) **two** boxes.

- The air exerts a greater force on the student. ☐
- The density of the air decreases. ☐
- The mass of air above the student decreases. ☐
- The temperature of the air increases. ☐
- The volume of air above the student increases. ☐

Question 6 continues on the next page

Do not write outside the box

0 6 . 6

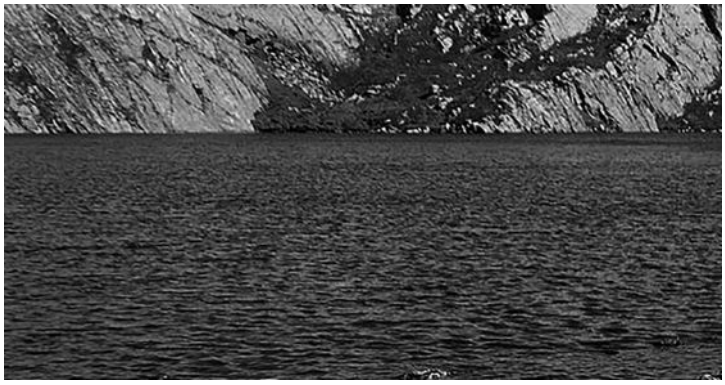

Figure 13

Figure 13 shows a mountain lake.

The lake has a surface area of 2000 m^2.

Atmospheric pressure exerts a force of 188 000 000 N on the surface of the lake.

Calculate the atmospheric pressure at the surface of the lake.

Use the equation:

$$\text{pressure} = \frac{\text{force}}{\text{area}}$$

[2 marks]

Atmospheric pressure = _____ Pa

8

Do not write outside the box

0 7 Sound travels as longitudinal waves.

0 7 . 1 Complete the sentences.

Choose the answers from the box.

[2 marks]

amplitude	**frequency**	**speed**	**wavelength**

The distance between the centre of one compression of a sound wave and the centre of the next compression is called the _____ .

The number of waves passing a point each second is called the

_____ .

0 7 . 2 Complete the sentence.

Choose the answer from the box.

[1 mark]

opposite	**perpendicular**	**parallel**

In a longitudinal wave, the oscillations are _____

to the direction of energy transfer.

Question 7 continues on the next page

Do not write outside the box

0 7 . 3 A sound wave has a frequency of 8.0 kHz.

Which of the following is the same as 8.0 kHz?

[1 mark]

Tick (✓) **one** box.

0.0080 Hz ☐

8.0 Hz ☐

8000 Hz ☐

800 000 Hz ☐

0 7 . 4 Calculate the period of a sound wave with a frequency of 8.0 kHz.

Use the Physics Equations Sheet.

[2 marks]

_____

_____

Period = _____ s

Do not write outside the box

0 7 . 5 Calculate the wavelength of a sound wave with a frequency of 6600 Hz.

speed of sound = 330 m/s

Use the equation:

$$\text{wavelength} = \frac{\text{speed}}{\text{frequency}}$$

Choose the unit from the box.

[3 marks]

kg	**m**	**N**

Wavelength = _____ Unit _____

Question 7 continues on the next page

Do not write outside the box

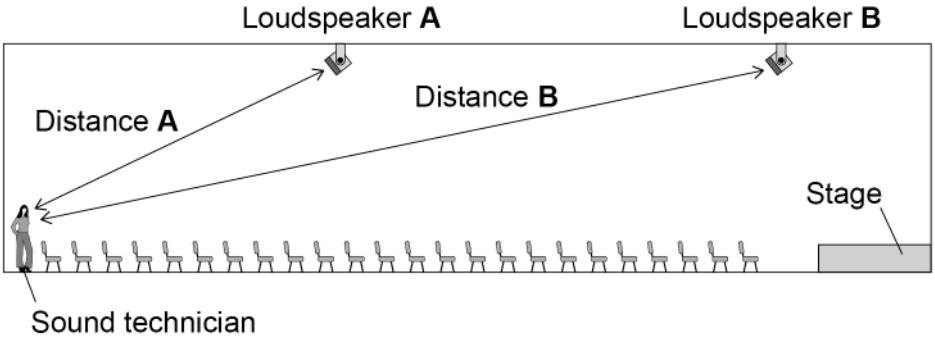

Figure 14

Figure 14 shows the arrangement of two loudspeakers at a concert venue.

The loudspeakers in **Figure 14** are tested by playing the same song through both loudspeakers.

A sound technician listens to the song.

Use the Physics Equations Sheet to answer questions **07.6** and **07.7**.

0 7 . 6 Write down the equation which links distance (s), speed (v) and time (t).

[1 mark]

_____

0 7 . 7 Distance **A** on **Figure 14** is 13.2 m.

speed of sound = 330 m/s

Calculate the time taken for the sound to travel from loudspeaker **A** to the technician.

[3 marks]

_____

_____

_____

_____

_____

Time taken = _____ s

Do not write outside the box

0 7 . 8 The sound from each loudspeaker travels at the same speed.

For the sound technician to hear the song clearly, the sound from loudspeaker **B** should be emitted slightly before the sound from loudspeaker **A**.

Explain why.

[3 marks]

_____

_____

_____

_____

_____

_____

16

Turn over for the next question

Do not write outside the box

0 8

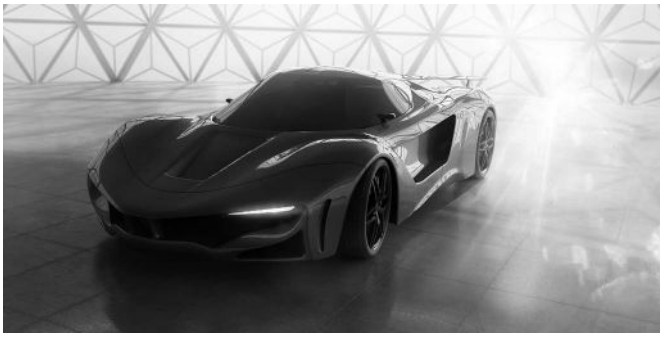

Figure 15

Figure 15 shows an electric super-car.

0 8 . 1 The battery in an electric car needs to be recharged.

Suggest **two** factors that affect the distance an electric car can travel before the battery needs to be recharged.

[2 marks]

1 _____

2 _____

Do not write outside the box

Use the Physics Equations Sheet to answer questions **08.2** and **08.3**.

0 8 . 2 Write down the equation which links acceleration (a), change in velocity (Δv) and time taken (t).

[1 mark]

_____

0 8 . 3 The maximum acceleration of the car is 20 m/s^2.

Calculate the time taken for the speed of the car to change from 0 m/s to 28 m/s at its maximum acceleration.

[3 marks]

_____

_____

_____

_____

_____

Time taken = _____ s

Question 8 continues on the next page

Do not write outside the box

0 8 . 4 In a trial run, the car accelerates at 10 m/s^2 until it reaches its final velocity.

distance travelled by the car = 605 m

initial velocity of the car = 0 m/s

Calculate the final velocity of the car.

Use the Physics Equations Sheet.

[3 marks]

Final velocity = _____ m/s

Do not write outside the box

Use the Physics Equations Sheet to answer questions **08.5** and **08.6**.

0 8 . 5 Write down the equation which links distance (*s*), force (*F*) and work done (*W*).

[1 mark]

_____

0 8 . 6 When travelling at its maximum speed the air resistance acting on the car is 4000 N.

Calculate the work done against air resistance when the car travels a distance of 7.5 km at its maximum speed.

[3 marks]

_____

_____

_____

_____

Work done = _____ J

13

Turn over for the next question

Do not write outside the box

0 9 A student used a ray box to shine a ray of light through air into a glass block.

The student investigated how the angle of refraction varied with the angle of incidence.

Table 5 shows the results.

Table 5

Angle of incidence in degrees	Angle of refraction in degrees
10	5
20	10
30	14
40	19
50	23
60	26
70	28
80	29

0 9 . 1 Describe a method the student could have used to obtain the results in **Table 5**.

Your answer may include a labelled diagram.

[6 marks]

Do not write outside the box

0 9 . 2

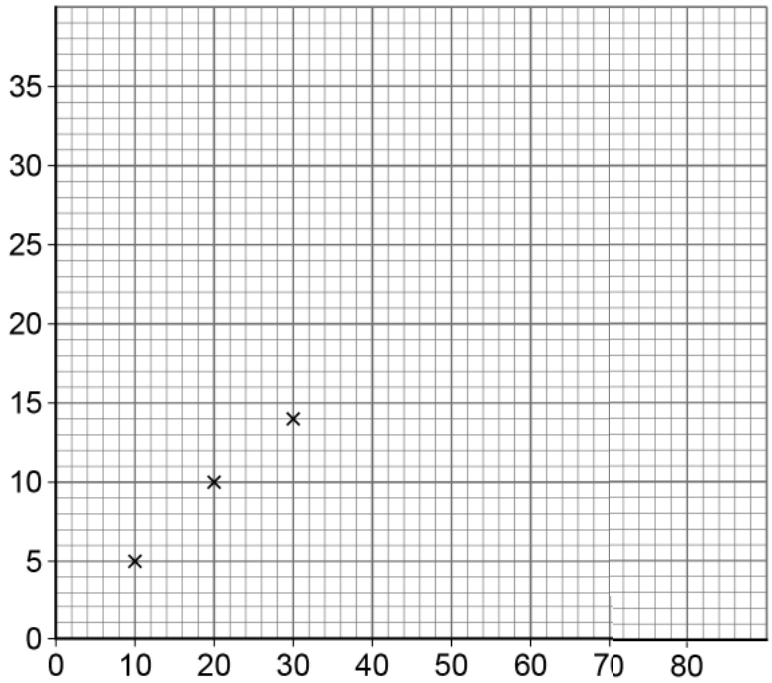

Figure 16

Figure 16 is an incomplete graph of the results.

Complete **Figure 16** using data from **Table 5**.

- Label the axes.
- Plot the remaining data.
- Draw a line of best fit.

[4 marks]

Question 9 continues on the next page

Do not write outside the box

0 9 . 3

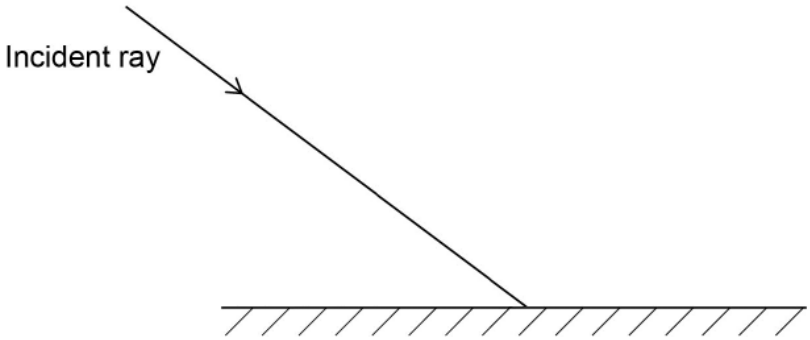

Figure 17

Complete the ray diagram in **Figure 17** to show the reflection of light from the surface of a plane mirror.

You should:

- draw the normal line
- draw the reflected ray.

[2 marks]

Do not write outside the box

0 9 . 4

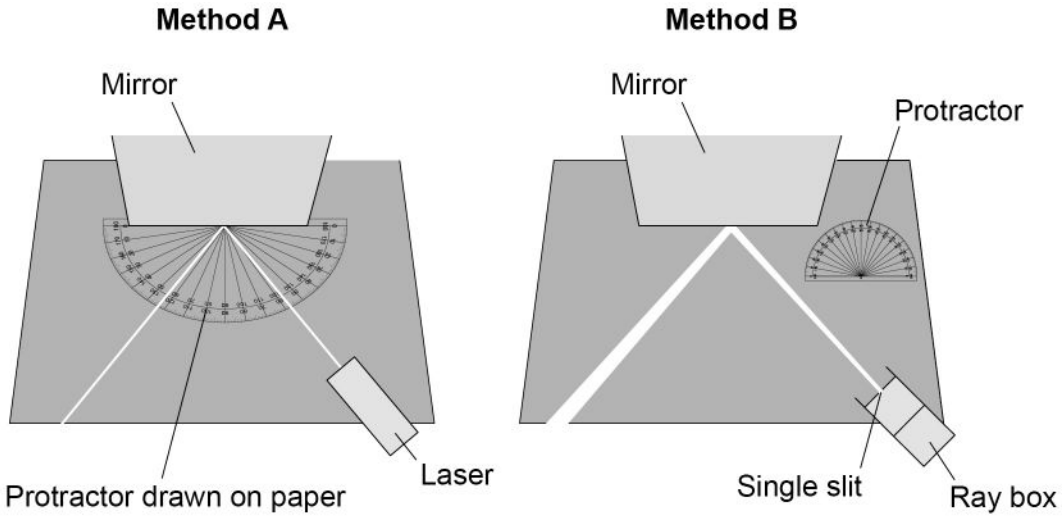

Figure 18

Two students investigated the reflection of light by a plane mirror.

Figure 18 shows the different equipment the students used.

Explain **two** ways that **Method A** is better than **Method B**.

[4 marks]

1 _____

_____

_____

_____

2 _____

_____

_____

_____

16

END OF QUESTIONS

Do not write outside the box

There are no questions printed on this page

DO NOT WRITE ON THIS PAGE
ANSWER IN THE SPACES PROVIDED

Do not write outside the box

Question number	**Additional page, if required.** **Write the question numbers in the left-hand margin.**

Do not write outside the box

Question number	**Additional page, if required.** **Write the question numbers in the left-hand margin.**

Copyright information

For confidentiality purposes, all acknowledgements of third-party copyright material are published in a separate booklet. This booklet is published after each live examination series and is available for free download from www.aqa.org.uk.

Permission to reproduce all copyright material has been applied for. In some cases, efforts to contact copyright-holders may have been unsuccessful and AQA will be happy to rectify any omissions of acknowledgements. If you have any queries please contact the Copyright Team.

Copyright © 2022 AQA and its licensors. All rights reserved.