AQA

GCSE
GEOGRAPHY

Paper 2 Challenges in the Human Environment

Insert

This insert contains Ordnance Survey (OS) map extracts plus a key:

- Figure 3 for use with Question 1
- Figure 4 for use with Question 1.

OS map extract key

ROADS AND PATHS

Not necessarily rights of way

Junction number
Service area
Elevated
M1
Motorway (dual carriageway)

Unfenced
A 470
Dual carriageway
Primary Route
(A network of recommended through routes which complement the motorway system)

A 493
Footbridge
Main road

Road under construction

B 4518
Secondary road

A 855
Bridge
B 885
Narrow road with passing places

Road generally more than 4m wide

Road generally less than 4m wide

Path / Other road, drive or track

Gradient: steeper than 20% (1 in 5), 14% to 20% (1 in 7 to 1 in 5)

Gates, Road tunnel

Ferry P
Ferry V
Ferry (passenger), Ferry (vehicle)

TOURIST INFORMATION

- Camp site / caravan site
- Garden/aboretum
- Golf course or links
- Information centre (all year / seasonal)
- Nature reserve
- Parking, Park and ride (all year / seasonal)
- Picnic site
- Recreation / leisure / sports centre
- Selected places of tourist interest
- Phone, public / emergency
- Viewpoint
- Visitor centre
- Walks / Trails
- World Heritage site or area
- Youth hostel

RAILWAYS

- Track multiple or single
- Track under construction
- Siding
- Tunnel, cuttings
- Narrow gauge, tramway or light rail system
- Bridges, footbridge
- Level crossing
- Viaduct, embankment
- Station, (a) principal
- Light rail station

WATER FEATURES

Marsh or salting
Towpath
Lock
Slopes
Cliff
Shingle
Aqueduct
Canal
Ford
Beacon
Flat rock
Lighthouse (in use)
Lighthouse (disused)
Sand Dunes
Weir
Normal tidal limit
Low water mark
Lake
Footbridge
Bridge
Mud
High water mark
Canal (dry)

LAND FEATURES

- Electricity transmission line (pylons shown at standard spacing)
- Pipe line (arrow indicates direction of flow)
- Buildings
- Important building (selected)
- Bus or coach station
- Current or former place of worship: with tower; with spire, minaret or dome
- Place of worship
- Glass structure
- Heliport
- Triangulation pillar
- Mast
- Wind pump, Wind turbine
- Windmill with or without sails
- Graticule intersection at 5′ intervals
- Cutting, embankment
- Landfill site or slag/spoil heap
- Coniferous wood
- Non-coniferous wood
- Mixed wood
- Orchard
- Park or ornamental ground
- Access land (symbols indicate owner or agency – see below)
- Forestry and Land Scotland, Forestry England
- Natural Resources Wales
- National Trust; always open, limited access – observe local signs
- National Trust for Scotland; always open, limited access – observe local signs

HEIGHTS

1 metre = 3·2808 feet

- Contours are at 10 metres vertical interval
- ·144 Heights are to the nearest metre above mean sea level

Where two heights are shown, the first is the height of the natural ground in the location of the triangulation pillar, and the second (in brackets) to a separate point which is the natural summit.

ROCK FEATURES

Outcrop
650
Cliff
600
Scree

PUBLIC RIGHTS OF WAY

- Footpath
- Bridleway
- Restricted byway (not for use by mechanically propelled vehicles)
- Byway open to all traffic

The symbols show the defined route so far as the scale of mapping will allow.

The representation on this map of any other road, track or path is no evidence of the existence of a right of way. Not shown on maps of Scotland

Danger Area — Firing and Test Ranges in the area. Danger! Observe warning notices.

OTHER PUBLIC ACCESS

- Other route with public access (not normally shown in urban areas). Alignments are based on the best information available. These routes are not shown on maps of Scotland.
- On-road cycle route
- Traffic-free cycle route
- 4 National Cycle Network number
- 8 Regional Cycle Network number
- National Trail, Scotland's Great Trails, European Long Distance Path and selected Recreational Routes

BOUNDARIES	
National	
District	
County, Unitary Authority, Metropolitan District or London Borough	
National Park	

ANTIQUITIES	
+	Site of antiquity
	Site of Battle (with date)
☆	Visible earthwork
VILLA	Roman
Castle	Non-Roman

ABBREVIATIONS			
Br	Bridge	MS	Milestone
Cemy	Cemetery	Mus	Museum
CG	Cattle grid	P	Post office
CH	Clubhouse	PC	Public convenience (in rural areas)
Fm	Farm	PH	Public house
Hospl	Hospital	Sch	School
Ho	House	TH	Town Hall, Guildhall or equivalent
MP	Milepost	Univ	University

Figure 3

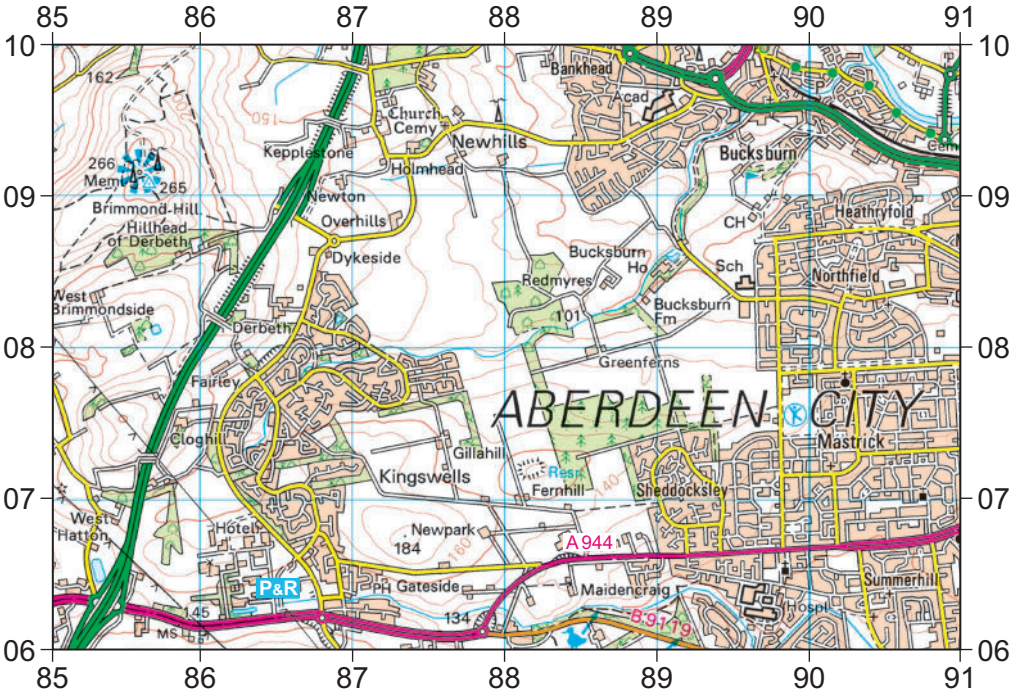

N

Scale 1: 50 000
2 centimetres to 1 kilometre
(one grid square)

0 Kilometres 1

Figure 4

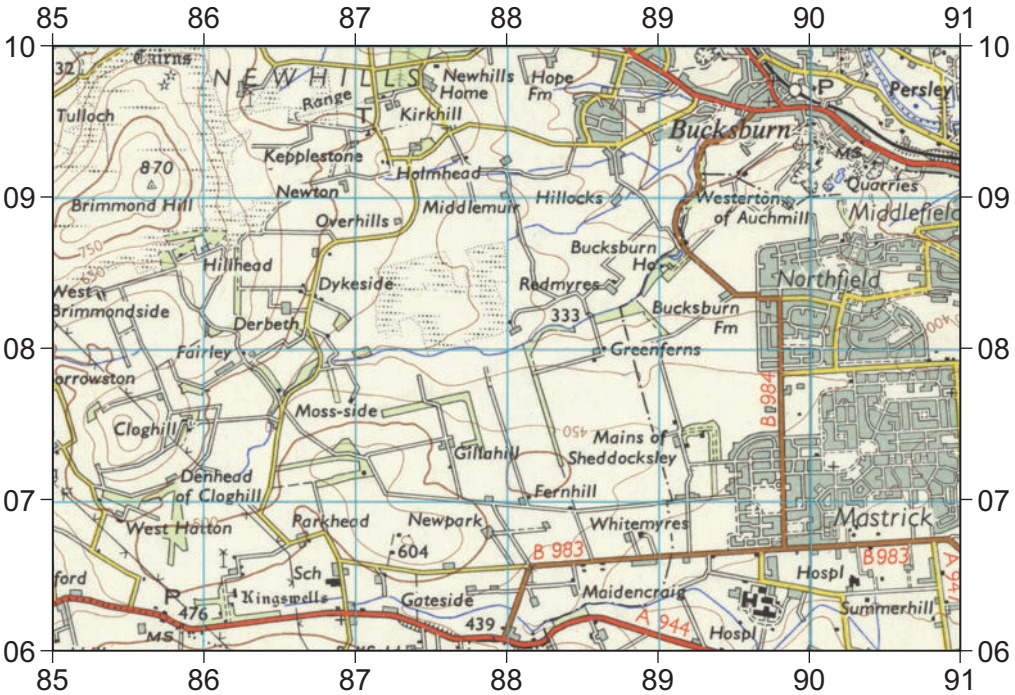

N

Scale 1: 50 000
2 centimetres to 1 kilometre
(one grid square)

0 Kilometres 1

There is no resource material printed on this page

Copyright information

For confidentiality purposes, all acknowledgements of third-party copyright material are published in a separate booklet. This booklet is published after each live examination series and is available for free download from www.aqa.org.uk.

Map extracts and key reproduced by permission of Ordnance Survey on behalf of HMSO. © Crown copyright 2021. All rights reserved. Ordnance Survey Licence number 100041328.

Permission to reproduce all copyright material has been applied for. In some cases, efforts to contact copyright-holders may have been unsuccessful and AQA will be happy to rectify any omissions of acknowledgements. If you have any queries please contact the Copyright Team.

Copyright © 2021 AQA and its licensors. All rights reserved.