Please write clearly in block capitals.

Centre number | | | | | | Candidate number | | | | |

Surname _____

Forename(s) _____

Candidate signature _____
I declare this is my own work.

GCSE
COMBINED SCIENCE: TRILOGY

F

Foundation Tier
Biology Paper 1F

Time allowed: 1 hour 15 minutes

Materials
For this paper you must have:
- a ruler
- a scientific calculator.

Instructions
- Use black ink or black ball-point pen.
- Pencil should only be used for drawing.
- Fill in the boxes at the top of this page.
- Answer **all** questions in the spaces provided.
- If you need extra space for your answer(s), use the lined pages at the end of this book. Write the question number against your answer(s).
- Do all rough work in this book. Cross through any work you do not want to be marked.
- In all calculations, show clearly how you work out your answer.

Information
- The maximum mark for this paper is 70.
- The marks for questions are shown in brackets.
- You are expected to use a calculator where appropriate.
- You are reminded of the need for good English and clear presentation in your answers.

For Examiner's Use	
Question	Mark
1	
2	
3	
4	
5	
6	
TOTAL	

Do not write outside the box

0 1 Cells are the building blocks of life.

0 1 . 1 Draw **one** line from each type of organism to the diagram of one of its cells.

[3 marks]

Type of organism	**Diagram of one cell**
	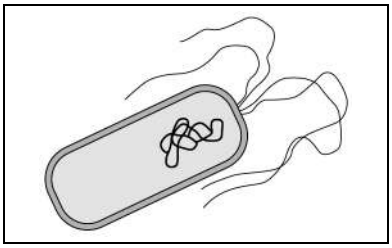
Animal	
	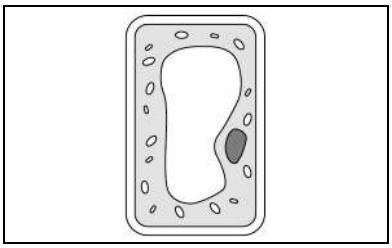
Bacterium	
	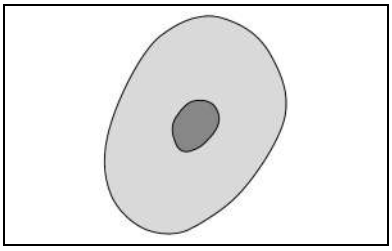
Plant	
	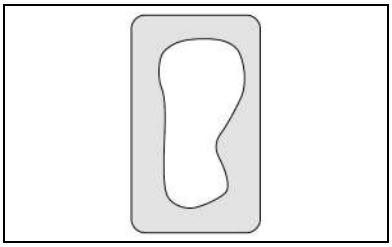

Do not write outside the box

0 1 . 2 Cells contain structures. These structures have different functions.

Draw **one** line from each function to the correct structure.

[3 marks]

Function	Structure
	Cell membrane
Contains genetic information	
	Cell wall
Controls what enters and leaves a cell	
	Chloroplast
Where photosynthesis happens	
	Nucleus

Question 1 continues on the next page

Do not write outside the box

0 1 . 3 Chemicals are produced in cells.

Complete the sentences.

Choose answers from the box.

[4 marks]

cellulose	**DNA**	**glycogen**	**starch**	**urea**

A chemical excreted by animals is _____ .

A chemical stored in animal cells is _____ .

A chemical stored in plant cells is _____ .

A chemical that strengthens plant cell walls is _____ .

Do not write outside the box

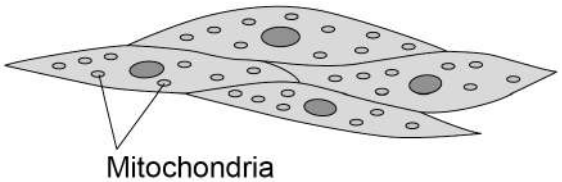

Figure 1

Figure 1 shows a diagram of muscle cells.

0 1 . 4 Give **one** function of muscle cells.

[1 mark]

_____

_____

0 1 . 5 Explain how muscle cells are adapted for their function.

Use **Figure 1**.

[2 marks]

_____

_____

_____

_____

Question 1 continues on the next page

Do not write outside the box

0 1 . 6 One muscle cell was 0.05 mm wide.

When viewed using a microscope the image of the muscle cell was 2 mm wide.

Calculate the magnification used to view the cell.

Use the equation:

$$\text{magnification} = \frac{\text{width of image}}{\text{width of real cell}}$$

[2 marks]

Magnification = × _____

15

Do not write outside the box

Turn over for the next question

DO NOT WRITE ON THIS PAGE
ANSWER IN THE SPACES PROVIDED

Do not write outside the box

0 2 Antibiotics are used to treat bacterial infections.

0 2 . 1 Which substance is used as an antibiotic?

[1 mark]

Tick (✓) **one** box.

Aspirin ☐

Digitalis ☐

Penicillin ☐

Gonorrhoea and chlamydia are two sexually transmitted infections.

Gonorrhoea and chlamydia infections can be treated with antibiotics.

0 2 . 2 Give **one** symptom of gonorrhoea.

[1 mark]

_____

_____

Do not write outside the box

A scientist investigated which antibiotics were most effective at treating gonorrhoea and chlamydia.

This is the method used.

1. Grow gonorrhoea bacteria in a Petri dish.

2. Prepare four different antibiotic solutions, **A**, **B**, **C** and **D**, of the same concentration.

3. Cut four filter paper discs to the same size.

4. Soak each paper disc in a different antibiotic solution.

5. Put the four paper discs into the Petri dish.

6. Repeat steps 3 to 5 using a Petri dish with chlamydia bacteria growing in it.

7. Keep both Petri dishes at 25 °C for 3 days.

0 2 . 3 Give **two** control variables used in this investigation.

[2 marks]

1 _____

_____

2 _____

_____

Question 2 continues on the next page

Do not write outside the box

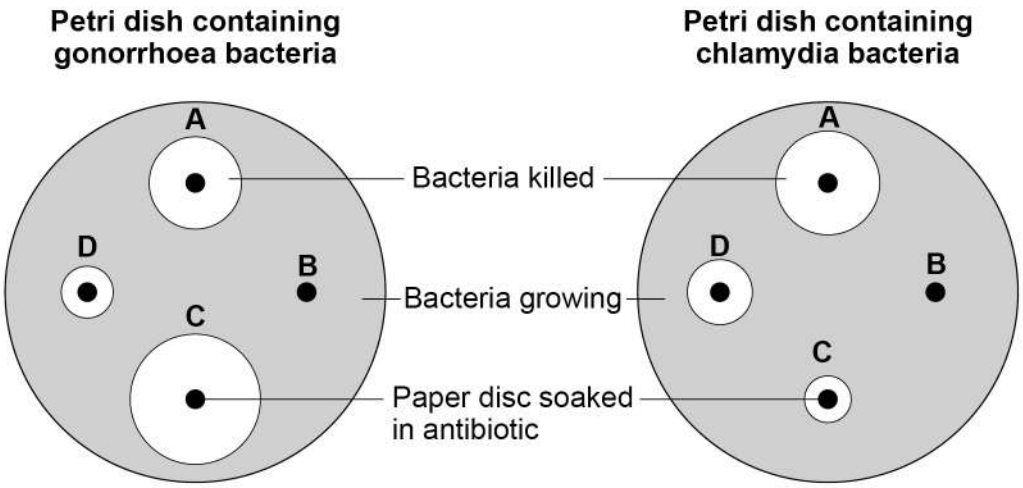

Figure 2

Figure 2 shows the results.

A clear area around a paper disc is where the antibiotic has killed the bacteria.

0 2 . 4 Which antibiotic did **not** kill either type of bacterium?

[1 mark]

Tick (✓) **one** box.

A ☐ **B** ☐ **C** ☐ **D** ☐

0 2 . 5 Which antibiotic would be the most effective to treat a person with a **gonorrhoea** infection?

[1 mark]

Tick (✓) **one** box.

A ☐ **B** ☐ **C** ☐ **D** ☐

Do not write outside the box

0 2 . 6 Which antibiotic would be the most effective to treat a person who had both gonorrhoea **and** chlamydia infections?

[1 mark]

Tick (✓) **one** box.

A ☐ **B** ☐ **C** ☐ **D** ☐

0 2 . 7 Antibiotics **cannot** be used to treat HIV infections.

Suggest **one** reason why.

[1 mark]

Fungi can cause an infection of the fingernails and toenails.

Fungal nail infections can spread from one person to another person.

0 2 . 8 Some people go to nail salons to have their nails shaped and painted.

Suggest **one** way workers in nail salons can reduce the risk of infections being spread.

[1 mark]

0 2 . 9 Suggest **one** reason why fungal infection of toenails is more common than fungal infection of fingernails.

[1 mark]

10

Do not write outside the box

0 3 Anaerobic respiration in yeast is called fermentation.

The equation for fermentation is:

glucose → ethanol + carbon dioxide

0 3 . 1 How does the equation show that fermentation is an **anaerobic** reaction?

[1 mark]

Fermentation in yeast is used in the manufacture of beer, wine and bread.

0 3 . 2 Why is fermentation used when making beer and wine?

[1 mark]

0 3 . 3 Explain why fermentation is used when making bread.

[2 marks]

Do not write outside the box

A student investigated fermentation in yeast.

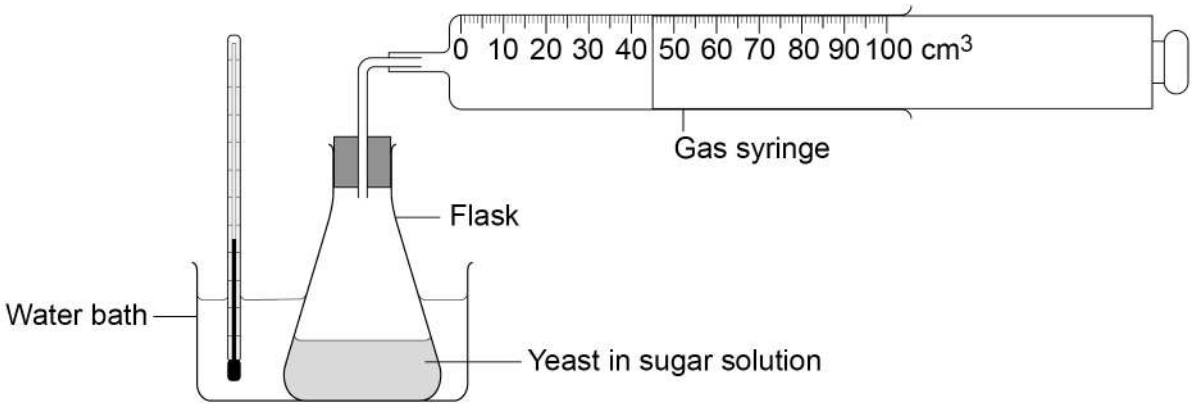

Figure 3

Figure 3 shows the apparatus.

This is the method used.

1. Mix yeast with sugar solution in a flask.
2. Put the flask in a water bath at 35 °C.
3. After 10 minutes attach a gas syringe to the flask.
4. Record the volume of carbon dioxide collected every 5 minutes for 1 hour.

0 3 . 4 What volume of carbon dioxide has been collected in the gas syringe in **Figure 3**?

[1 mark]

Volume of carbon dioxide = _____ cm^3

0 3 . 5 Why did the student wait 10 minutes before attaching the gas syringe?

[1 mark]

Tick (✓) **one** box.

To allow time for the mixture to reach 35 °C ☐

To allow time for the sugar to dissolve ☐

To allow time to draw a results table ☐

Do not write outside the box

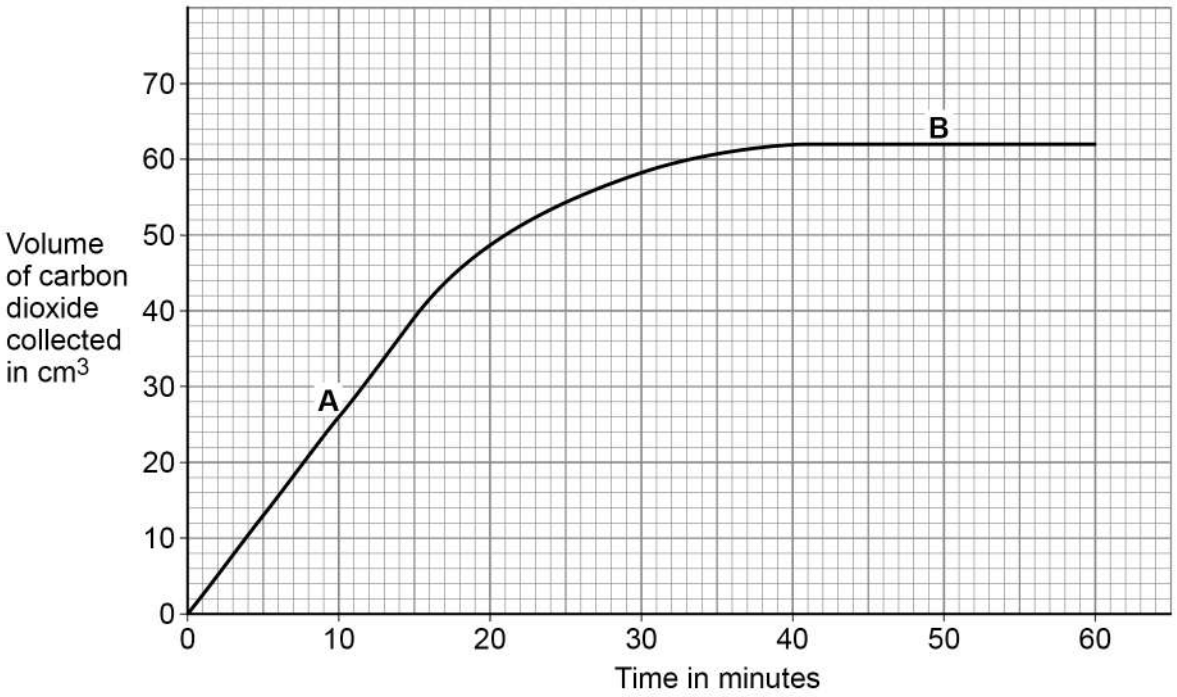

Figure 4

Figure 4 shows the results.

Do not write outside the box

0 3 . 6 **A** and **B** are different parts of the graph in **Figure 4**.

Draw **one** line from each part of the graph to the description of the reaction.

[2 marks]

Part of the graph	**Description of the reaction**
	Carbon dioxide is **not** being produced
A	
	Carbon dioxide production is **fastest**
B	
	Carbon dioxide production is **slowing down**

Question 3 continues on the next page

Do not write outside the box

The equation for fermentation is repeated here.

glucose → ethanol + carbon dioxide

0 3 . 7 Suggest **one** reason why fermentation in the flask stopped.

[1 mark]

_____

_____

0 3 . 8 Fermentation is controlled by enzymes.

The investigation was repeated at 2 °C and at 75 °C.

No carbon dioxide was produced at either of these temperatures.

Suggest why **no** carbon dioxide was produced at 2 °C or at 75 °C.

[2 marks]

Reason at 2 °C _____

_____

Reason at 75 °C _____

_____

0 3 . 9 Anaerobic respiration also happens in animal cells.

Complete the equation for anaerobic respiration in animal cells.

Choose answers from the box.

[2 marks]

carbon dioxide	**ethanol**	**glucose**	**lactic acid**	**water**

_____ → _____

13

Do not write outside the box

Turn over for the next question

DO NOT WRITE ON THIS PAGE
ANSWER IN THE SPACES PROVIDED

Do not write outside the box

0 4 This question is about plant transport systems.

0 4 . 1 Which **organ** in a plant absorbs water from the soil?

[1 mark]

_____

0 4 . 2 The concentration of nitrate ions in the soil is lower than the concentration of nitrate ions inside a plant.

How would the nitrate ions move from the soil into the cells of this plant?

[1 mark]

Tick (✓) **one** box.

By active transport ☐

By diffusion ☐

By osmosis ☐

Do not write outside the box

Dissolved sugars are transported in the phloem.

0 4 . 3 What is the name of the process that moves dissolved sugars through the phloem?

[1 mark]

Tick (✓) **one** box.

Evaporation ☐

Osmosis ☐

Translocation ☐

0 4 . 4 Give **one** use of sugars in a plant.

[1 mark]

_____

_____

Question 4 continues on the next page

Do not write outside the box

Stomata are openings on the surface of a leaf.

Stomata allow gases to move into and out of a leaf.

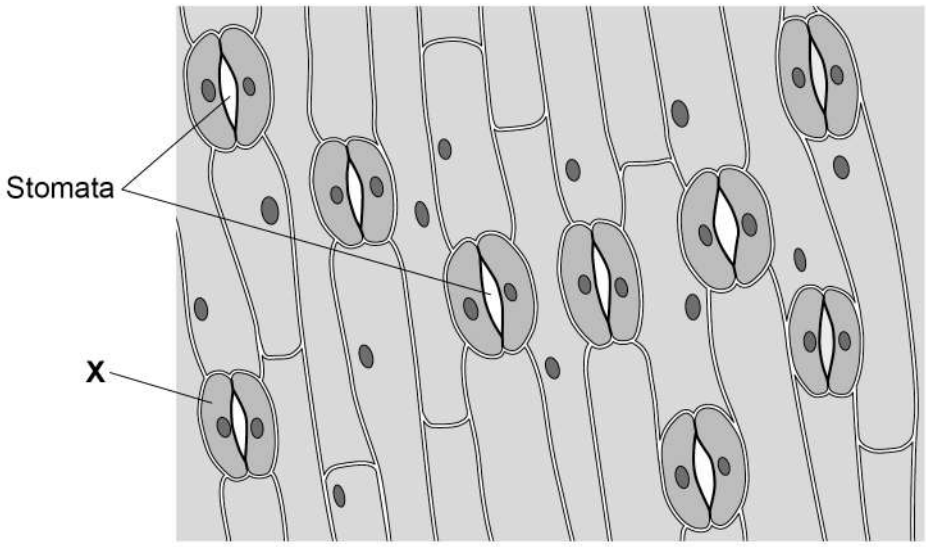

Figure 5

Figure 5 shows the surface of a leaf.

0 4 . 5 What is cell **X**?

[1 mark]

Tick (✓) **one** box.

Guard cell ☐

Meristem cell ☐

Palisade cell ☐

Do not write outside the box

0 4 . 6 Why do the stomata open during the day?

[1 mark]

Tick (✓) **one** box.

To allow carbon dioxide in ☐

To allow nitrogen in ☐

To allow oxygen in ☐

0 4 . 7 The area of the leaf shown in **Figure 5** is 0.25 mm^2.

Calculate the number of stomata per mm^2 for the leaf in **Figure 5**.

Use the equation:

$$\text{number of stomata per mm}^2 = \frac{\text{number of stomata}}{\text{area in mm}^2}$$

[2 marks]

_____

_____

_____

Number of stomata per mm^2 = _____

Question 4 continues on the next page

Do not write outside the box

A student investigated the number of stomata per mm^2 on the upper and lower surfaces of leaves.

The leaves were taken from the same plant.

Table 1 shows the results.

Table 1

Leaf	**Number of stomata per mm^2**	
	Upper surface	**Lower surface**
1	0	37
2	1	36
3	2	30
4	1	32
5	1	35
Mean	1	**X**

0 4 . 8 Calculate mean value **X** in **Table 1**.

[2 marks]

_____

_____

_____

X = _____

Do not write outside the box

0 4 . 9 Water vapour is lost through stomata.

Explain the difference in the number of stomata on the upper and lower surfaces of the leaves.

Use **Table 1**.

[3 marks]

_____

_____

_____

_____

_____

_____

13

Turn over for the next question

Do not write outside the box

0 5 Plants absorb light for photosynthesis.

0 5 . 1 Which is the equation for photosynthesis?

[1 mark]

Tick (✓) **one** box.

$C_6H_{12}O_6 + 6\,O_2 \rightarrow 6\,CO_2 + 6\,H_2O$ ☐

$6\,CO_2 + 6\,H_2O \rightarrow C_6H_{12}O_6 + 6\,O_2$ ☐

$6\,H_2O + 6\,O_2 \rightarrow C_6H_{12}O_6 + 6\,CO_2$ ☐

$6\,O_2 + 6\,CO_2 \rightarrow C_6H_{12}O_6 + 6\,H_2O$ ☐

A student investigated the effect of light intensity on the rate of photosynthesis.

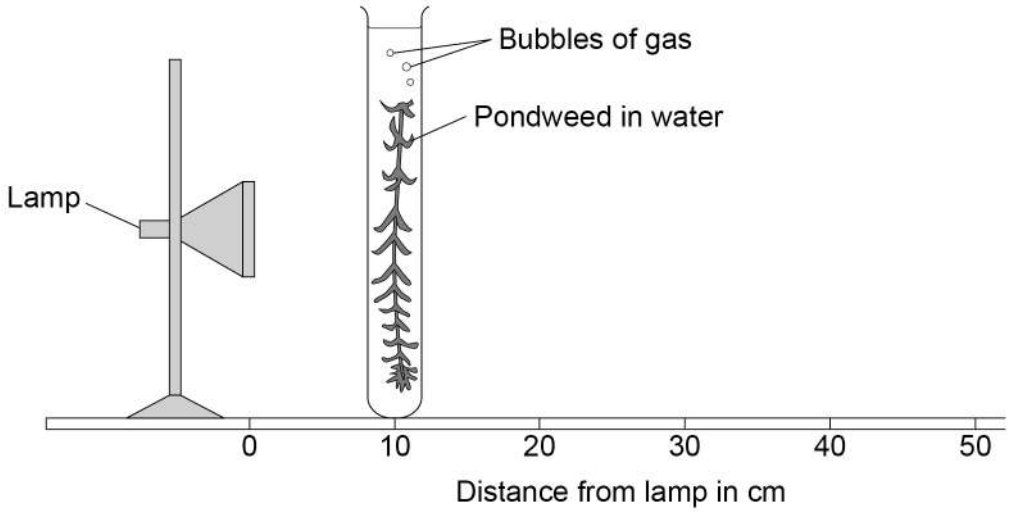

Figure 6

Figure 6 shows the apparatus.

Do not write outside the box

This is the method used.

1. Set up the apparatus as shown in **Figure 6**.
2. Place the pondweed 10 cm away from the lamp.
3. Switch on the lamp.
4. Record the number of bubbles of gas produced in 5 minutes.
5. Repeat steps 2 to 4 with the pondweed at different distances from the lamp.

0 5 . 2 What was the independent variable in this investigation?

[1 mark]

Tick (✓) **one** box.

- [ ] Distance of the pondweed from the lamp
- [ ] Length of the piece of pondweed
- [ ] Number of bubbles of gas produced
- [ ] Time taken to collect the gas

Question 5 continues on the next page

Do not write outside the box

The lamp gets warm when it is on. This causes the temperature of the water to increase.

0 5 . 3 Explain how an increase in temperature would affect the results of this investigation.

[2 marks]

_____

_____

_____

_____

0 5 . 4 Suggest **one** way the investigation could be improved so the temperature of the water does **not** increase.

[1 mark]

_____

_____

0 5 . 5 Suggest **two** improvements to the investigation so the results would be more valid.

Do **not** refer to controlling the temperature of the water.

[2 marks]

1 _____

_____

2 _____

_____

Do not write outside the box

Question 5 continues on the next page

DO NOT WRITE ON THIS PAGE
ANSWER IN THE SPACES PROVIDED

Do not write outside the box

Table 2 shows the results.

Table 2

Distance of pondweed from the lamp in cm	Number of bubbles of gas produced in 5 minutes
10	120
20	56
30	31
40	16
50	10

0 5 . 6 Calculate the rate of photosynthesis when the pondweed was 40 cm from the lamp.

Give the rate of photosynthesis as the number of bubbles of gas produced per minute.

[1 mark]

Rate = _____ bubbles of gas produced per minute

0 5 . 7 Give **one** conclusion that can be made from **Table 2**.

[1 mark]

Do not write outside the box

0 5 . 8

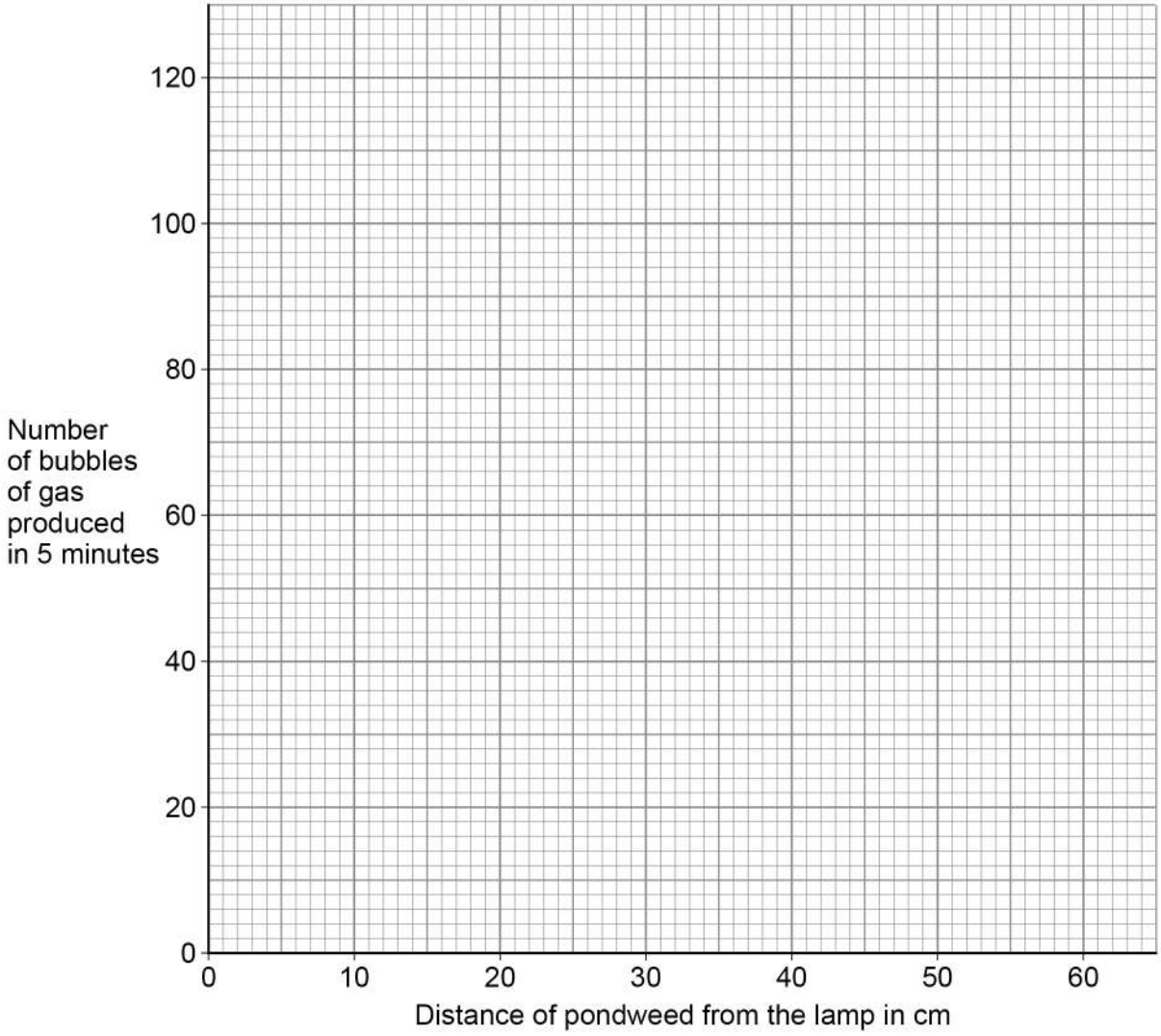

Figure 7

Plot the data from **Table 2** on **Figure 7**.

Draw a line of best fit.

[3 marks]

0 5 . 9 Predict the number of bubbles that would be produced in 5 minutes if the pondweed was 60 cm from the lamp.

Use **Figure 7**.

[1 mark]

Number of bubbles produced in 5 minutes = _____

13

Turn over ►

Do not write outside the box

0 6 Describe how to test a sample of food for protein, starch and sugar.

Give the colours that would be seen if the food sample contained protein, starch and sugar.

[6 marks]

6

END OF QUESTIONS

Do not write outside the box

There are no questions printed on this page

DO NOT WRITE ON THIS PAGE
ANSWER IN THE SPACES PROVIDED

Do not write outside the box

Question number	**Additional page, if required.** **Write the question numbers in the left-hand margin.**

Do not write outside the box

Question number	**Additional page, if required.** **Write the question numbers in the left-hand margin.**

Do not write outside the box

Question number	**Additional page, if required.** **Write the question numbers in the left-hand margin.**

Do not write outside the box

Question number	**Additional page, if required.** **Write the question numbers in the left-hand margin.**

Do not write outside the box

There are no questions printed on this page

DO NOT WRITE ON THIS PAGE
ANSWER IN THE SPACES PROVIDED

Copyright information

For confidentiality purposes, all acknowledgements of third-party copyright material are published in a separate booklet. This booklet is published after each live examination series and is available for free download from www.aqa.org.uk.

Permission to reproduce all copyright material has been applied for. In some cases, efforts to contact copyright-holders may have been unsuccessful and AQA will be happy to rectify any omissions of acknowledgements. If you have any queries please contact the Copyright Team.

Copyright © 2021 AQA and its licensors. All rights reserved.