Please write clearly in block capitals.

Centre number | | | | | | Candidate number | | | | |

Surname _____

Forename(s) _____

Candidate signature _____
I declare this is my own work.

A-level
PHYSICS

Paper 3
Section A

Time allowed: The total time for both sections of this paper is 2 hours. You are advised to spend approximately 70 minutes on this section.

Materials

For this paper you must have:
- a pencil and a ruler
- a scientific calculator
- a Data and Formulae Booklet
- a protractor.

Instructions
- Use black ink or black ball-point pen.
- Fill in the boxes at the top of this page.
- Answer **all** questions.
- You must answer the questions in the spaces provided. Do not write outside the box around each page or on blank pages.
- If you need extra space for your answer(s), use the lined pages at the end of this book. Write the question number against your answer(s).
- Do all rough work in this book. Cross through any work you do not want to be marked.
- Show all your working.

Information
- The marks for questions are shown in brackets.
- The maximum mark for this paper is 45.
- You are expected to use a scientific calculator where appropriate.
- A Data and Formulae Booklet is provided as a loose insert.

For Examiner's Use	
Question	Mark
1	
2	
3	
TOTAL	

Do not write outside the box

Section A

Answer **all** questions in this section.

0 1 **Figure 1** shows apparatus used to investigate the inverse-square law for gamma radiation.

Figure 1

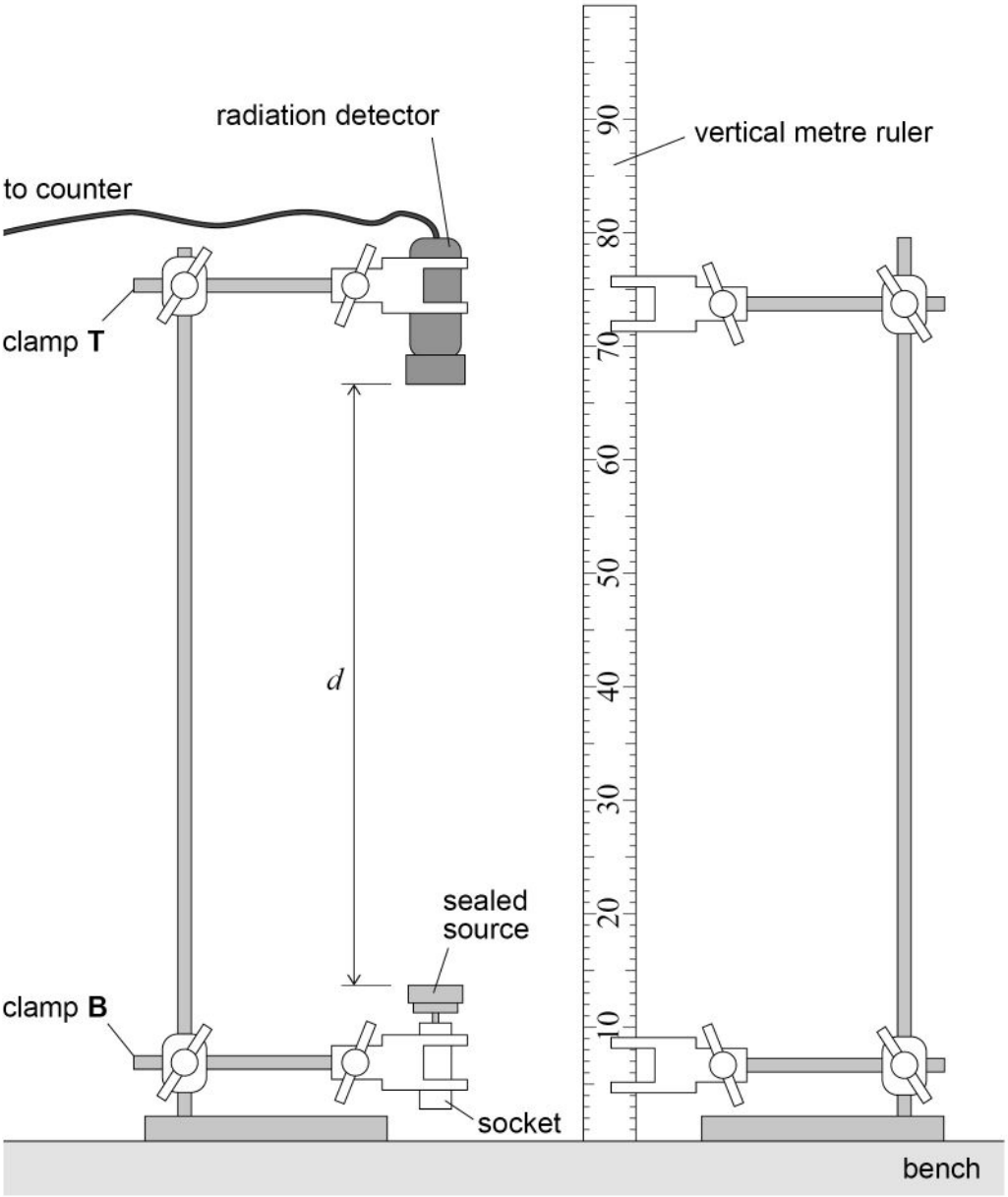

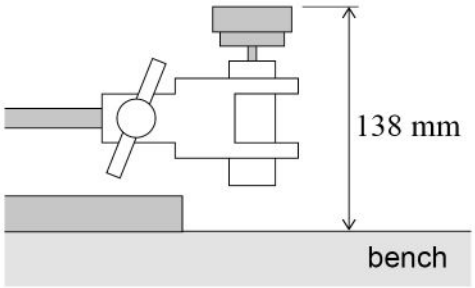

detail showing source, socket and clamp **B**

Do not write outside the box

A sealed source that emits gamma radiation is held in a socket attached to clamp **B**. The vertical distance between the open end of the source and the bench is $138\ \mathrm{mm}$. A radiation detector, positioned vertically above the source, is attached to clamp **T**.

A student is told **not** to move the stands closer together.

0 1 . 1 Describe a procedure for the student to find the value of d, the vertical distance between the open end of the source and the radiation detector.

In your answer, annotate **Figure 1** to show how a set-square can be used in this procedure.

[2 marks]

Question 1 continues on the next page

Do not write outside the box

0 1 . 2 Before the source was brought into the room, a background count C_b was recorded.

$C_b = 630$ counts in 15 minutes

With the source and detector in the positions shown in **Figure 1**, $d = 530$ mm.
Separate counts C_1, C_2 and C_3 are recorded.

$C_1 = 90$ counts in 100 s
$C_2 = 117$ counts in 100 s
$C_3 = 102$ counts in 100 s

R_C is the mean count rate corrected for background radiation.

Show that when $d = 530$ mm, R_C is about $0.3\ s^{-1}$.

[2 marks]

Do not write outside the box

0 1 . 3 The apparatus is adjusted so that $d = 380$ mm.
Counts are made that show $R_C = 0.76\ s^{-1}$.

The student predicts that:

$$R_C = \frac{k}{d^2}$$

where k is a constant.

Explain whether the values of R_C in Questions **01.2** and **01.3** support the student's prediction.

[2 marks]

0 1 . 4 Describe a safe procedure to reduce d. Give a reason for your procedure.

[2 marks]

Question 1 continues on the next page

Do not write outside the box

The student determines R_C for further values of d.

The values of d change by the same amount Δd between each measurement.

Figure 2 shows these data.

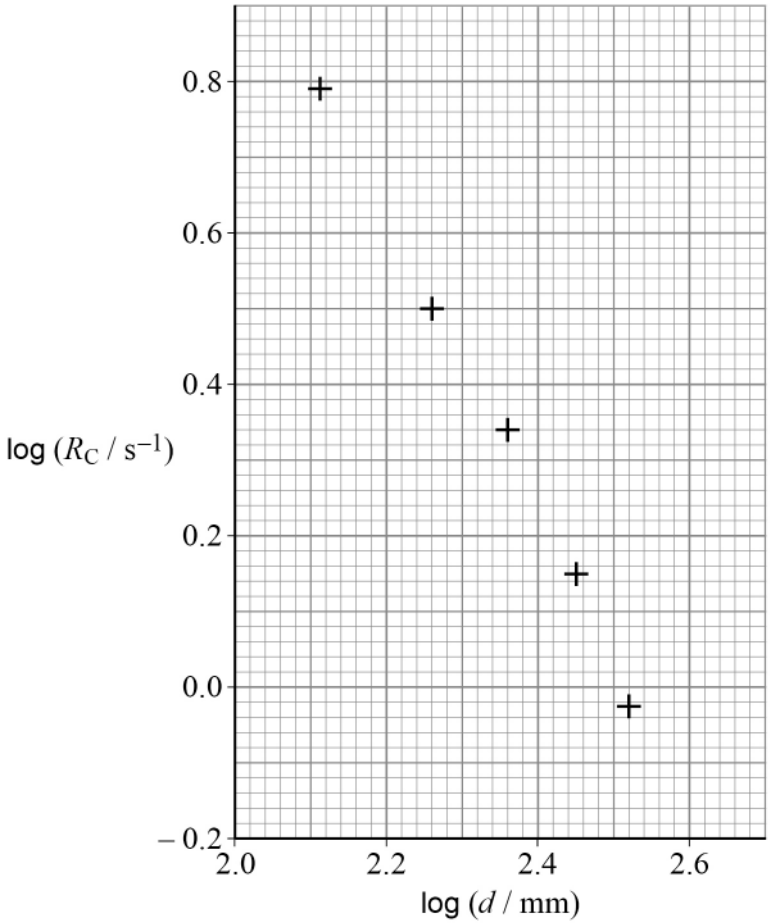

Figure 2

0 1 . 5 Determine Δd.

[2 marks]

Δd = _____ mm

Do not write outside the box

0 1 . 6 Explain how the student could confirm whether **Figure 2** supports the prediction:

$$R_C = \frac{k}{d^2}$$

No calculation is required.

[3 marks]

Question 1 continues on the next page

Do not write outside the box

When a gamma photon is detected by the detector, another photon cannot be detected for a time t_d called the dead time.

It can be shown that:

$$t_d = \frac{R_2 - R_1}{R_1 \times R_2}$$

where R_1 is the measured count rate
R_2 is the count rate when R_1 is corrected for dead time error.

0 1 . 7 The distance between the source and the detector is adjusted so that d is very small and R_1 is $100\ \text{s}^{-1}$.
On average, two of the gamma photons that enter the detector every second are not detected.

Calculate t_d for this detector.

[1 mark]

$t_d =$ _____ s

0 1 . 8 A student says that if 100 gamma photons enter a detector in one second and t_d is 0.01 s, all the photons should be detected.

Explain, with reference to the nature of radioactive decay, why this idea is **not** correct.

[2 marks]

_____

_____

_____

_____

_____

_____

16

Do not write outside the box

Turn over for the next question

DO NOT WRITE ON THIS PAGE
ANSWER IN THE SPACES PROVIDED

Do not write outside the box

0 2

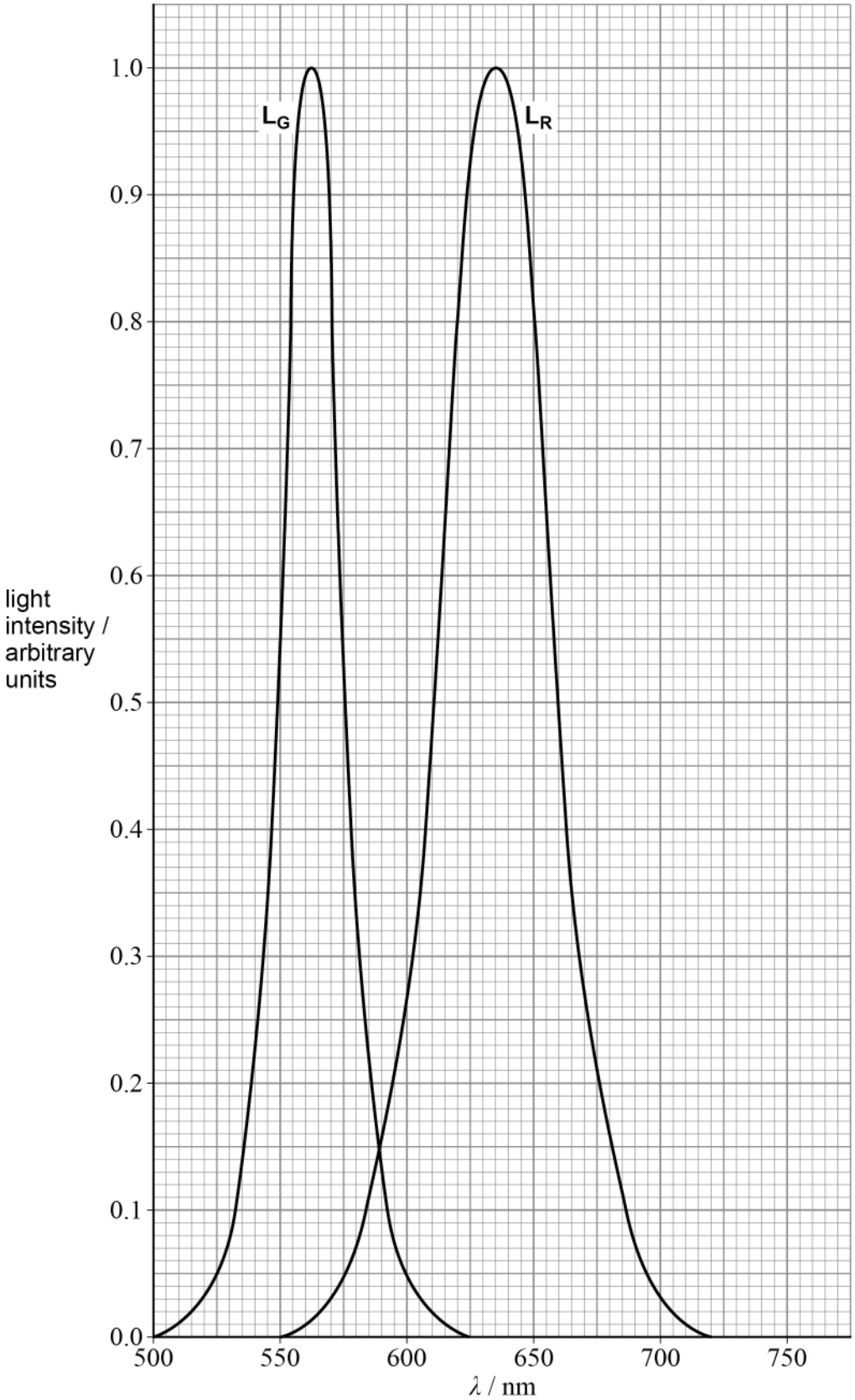

Figure 3

A light-emitting diode (LED) emits light over a narrow range of wavelengths. These wavelengths are distributed about a peak wavelength λ_p.

Two LEDs $\mathbf{L_G}$ and $\mathbf{L_R}$ are adjusted to give the same maximum light intensity. $\mathbf{L_G}$ emits green light and $\mathbf{L_R}$ emits red light.

Figure 3 shows how the light output of the LEDs varies with the wavelength λ.

Do not write outside the box

Question 2 continues on the next page

Do not write outside the box

0 2 . 1 Light from $\mathbf{L_R}$ is incident normally on a plane diffraction grating.
The fifth-order maximum for light of wavelength λ_p occurs at a diffraction angle of $76.3°$.

Determine N, the number of lines per metre on the grating.

[3 marks]

$N =$ _____ m^{-1}

0 2 . 2 Suggest **one** possible disadvantage of using the fifth-order maximum to determine N.

[1 mark]

_____

_____

_____

_____

_____

Do not write outside the box

0 2 . 3

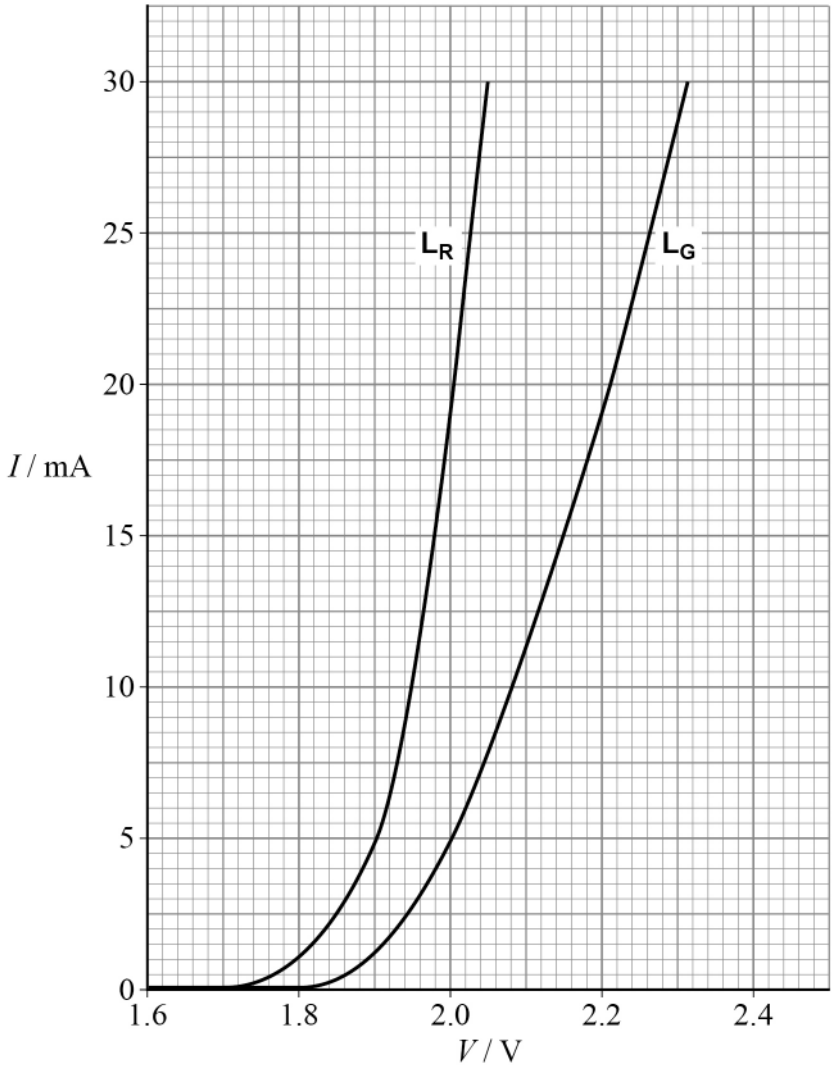

Figure 4

Figure 4 shows part of the current−voltage characteristics for **L_R** and **L_G**.

When the linear part of the characteristic is extrapolated, the point at which it meets the horizontal axis gives the activation voltage V_A for the LED.
V_A for **L_G** is 2.00 V.

Determine, using **Figure 4**, V_A for **L_R**.

[2 marks]

V_A for **L_R** = _____ V

Question 2 continues on the next page

Do not write outside the box

0 2 . 4 It can be shown that:

$$V_A = \frac{hc}{e\lambda_p}$$

where h = the Planck constant.

Deduce a value for the Planck constant based on the data given about the LEDs.

[2 marks]

h = _____ J s

Do not write outside the box

0 2 . 5

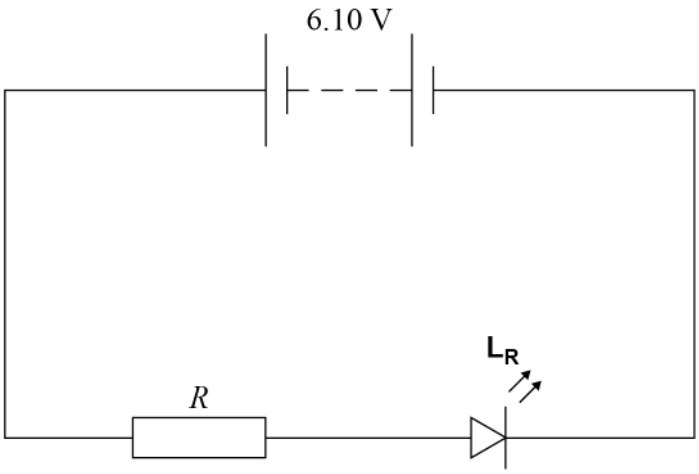

Figure 5

Figure 5 shows a circuit with $\mathbf{L_R}$ connected to a resistor of resistance R.

The power supply has emf $6.10\ \mathrm{V}$ and negligible internal resistance.
The current in $\mathbf{L_R}$ must not exceed $21.0\ \mathrm{mA}$.

Deduce the minimum value of R.

[2 marks]

minimum value of R = _____ Ω

10

Turn over ►

Do not write outside the box

0 3

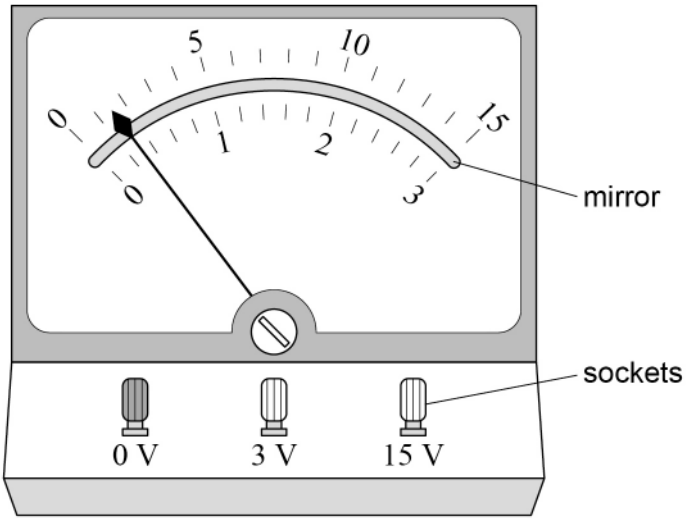

Figure 6

An analogue voltmeter has a resistance that is much less than that of a modern digital voltmeter.
Analogue meters can be damaged if the full-scale reading is exceeded.
Figure 6 shows a dual-range analogue voltmeter with a zero error.

0 3 . 1 The voltmeter is set to the **more sensitive** range and then used in a circuit.

What is the potential difference (pd) between the terminals of the voltmeter when a full-scale reading is indicated?

Tick (✓) **one** box.

[1 mark]

2.7 V ☐

3.3 V ☐

13.5 V ☐

16.5 V ☐

Do not write outside the box

0 3 . 2 Explain the use of the mirror when reading the meter.

[2 marks]

Question 3 continues on the next page

Do not write outside the box

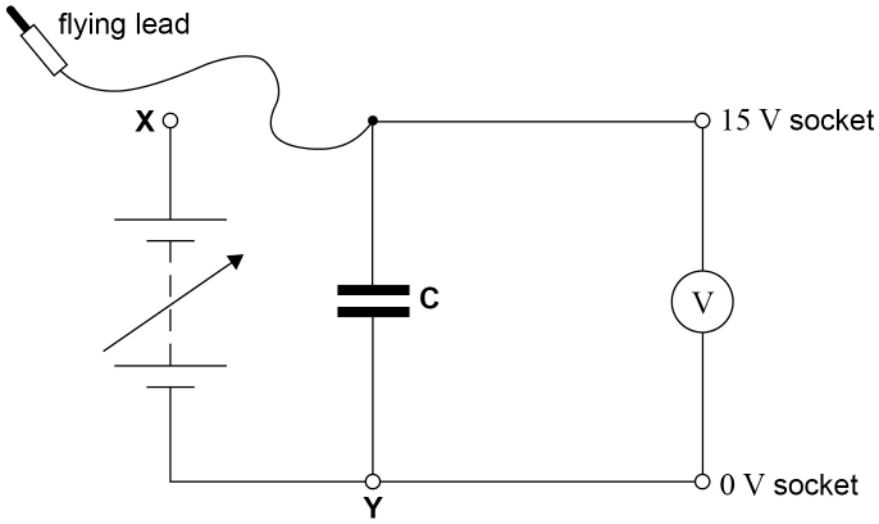

Figure 7

A student corrects the zero error on the meter and then assembles the circuit shown in **Figure 7**.
The capacitance of the capacitor **C** is not known.

The output pd of the power supply is set to zero.
The student connects the flying lead to socket **X** and adjusts the output pd until the voltmeter reading is full scale (15 V).
She disconnects the flying lead from socket **X** so that **C** discharges through the voltmeter.

She measures the time $T_{½}$ for the voltmeter reading V to fall from 10 V to 5 V.

She repeats this process several times.

Table 1 shows the student's results, **none** of which is anomalous.

Table 1

$T_{½}$ / s	12.00	11.94	12.06	12.04	12.16

Do not write outside the box

0 3 . 3 Determine the percentage uncertainty in $T_{½}$.

[2 marks]

percentage uncertainty = _____ %

0 3 . 4 Show that the time constant for the discharge circuit is about 17 s.

[1 mark]

Question 3 continues on the next page

Do not write outside the box

0 3 . 5 The student thinks that the time constant of the circuit in **Figure 7** is directly proportional to the range of the meter.
To test her theory, she repeats the experiment with the voltmeter set to the 3 V range.
She expects $T_{½}$ to be about 2.5 s.

Explain:

- what the student should do, before connecting capacitor **C** to the 0 V and 3 V sockets, to avoid exceeding the full-scale reading on the voltmeter
- how she should develop her procedure to get an accurate result for the time constant
- how she should use her result to check whether her theory is correct.

[4 marks]

Do not write outside the box

The student wants to find the resistance of the voltmeter when it is set to the 15 V range.
She replaces **C** with an 820 μF capacitor and charges it to 15 V.
She discharges the capacitor through the voltmeter, starting a stopwatch when V is 14 V.
She records the stopwatch reading t at other values of V as the capacitor discharges.

Table 2 shows her results.

Table 2

V / V	14	11	8	6	4	3	2
t / s	0.0	3.1	7.2	11.0	16.2	19.9	25.2

0 3 . 6 Suggest **two** reasons why the student selected the values of V shown in **Table 2**.
Explain each of your answers.

[4 marks]

1 _____

_____

_____

_____

_____

_____

2 _____

_____

_____

_____

_____

_____

Question 3 continues on the next page

Do not write outside the box

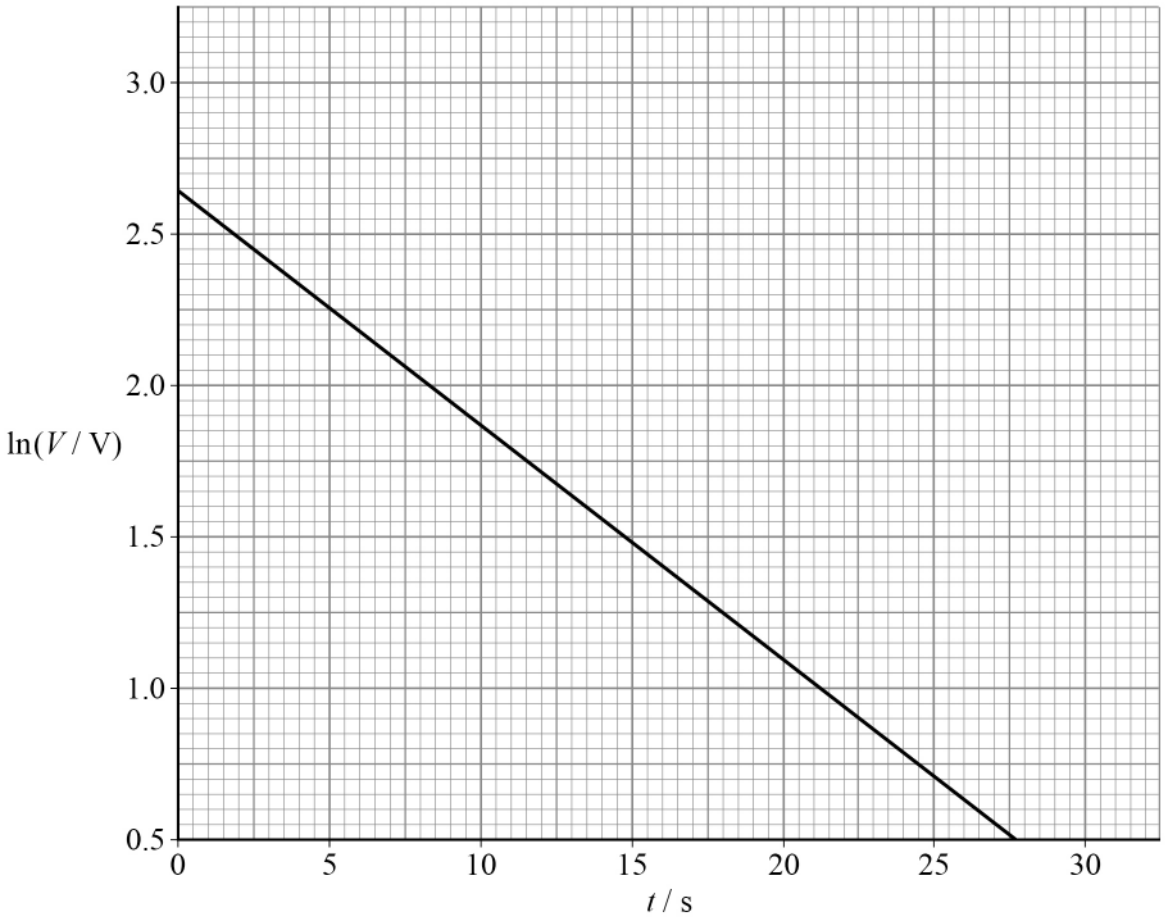

Figure 8

Figure 8 shows a graph of the experimental data.

Do not write outside the box

0 3 . 7 Show, using **Figure 8**, that the resistance of the voltmeter is about $16\ \mathrm{k\Omega}$.

[3 marks]

0 3 . 8 Determine the current in the voltmeter at $t = 10\ \mathrm{s}$.

[2 marks]

current = _____ A

19

END OF QUESTIONS

Do not write outside the box

There are no questions printed on this page

DO NOT WRITE ON THIS PAGE
ANSWER IN THE SPACES PROVIDED

Do not write outside the box

Question number	**Additional page, if required.** **Write the question numbers in the left-hand margin.**

Do not write outside the box

Question number	**Additional page, if required.** **Write the question numbers in the left-hand margin.**

Do not write outside the box

Question number	**Additional page, if required.** **Write the question numbers in the left-hand margin.**

Do not write outside the box

There are no questions printed on this page

DO NOT WRITE ON THIS PAGE
ANSWER IN THE SPACES PROVIDED

Copyright information

For confidentiality purposes, all acknowledgements of third-party copyright material are published in a separate booklet. This booklet is published after each live examination series and is available for free download from www.aqa.org.uk.

Permission to reproduce all copyright material has been applied for. In some cases, efforts to contact copyright-holders may have been unsuccessful and AQA will be happy to rectify any omissions of acknowledgements. If you have any queries please contact the Copyright Team.

Copyright © 2021 AQA and its licensors. All rights reserved.