Please check the examination details below before entering your candidate information

Candidate surname	Other names

Pearson Edexcel International GCSE

Centre Number | Candidate Number

Monday 7 January 2019

Morning (Time: 1 hour 30 minutes) | Paper Reference **4MB1/01**

Mathematics B

Paper 1

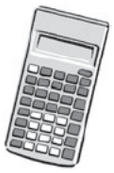

You must have: Ruler graduated in centimetres and millimetres, protractor, compasses, pen, HB pencil, eraser, calculator. Tracing paper may be used.

Total Marks

Instructions

- Use **black** ink or ball-point pen.
- **Fill in the boxes** at the top of this page with your name, centre number and candidate number.
- Answer **all** questions.
- Answer the questions in the spaces provided – *there may be more space than you need.*
- **Calculators may be used.**

Information

- The total mark for this paper is 100.
- The marks for **each** question are shown in brackets – *use this as a guide as to how much time to spend on each question.*

Advice

- Read each question carefully before you start to answer it.
- Check your answers if you have time at the end.
- Without sufficient working, correct answers may be awarded no marks.

Turn over

©2019 Pearson Education Ltd.

Pearson

Answer ALL TWENTY SEVEN questions.

Write your answers in the spaces provided.

You must write down all the stages in your working.

1 A shop sells a tablet computer for \$230
The shop increases the price of the tablet computer by 5%

Calculate the price of the tablet computer after this price increase.

\$

(Total for Question 1 is 2 marks)

2 The nth term of a sequence is given by $5n^2 - 2$

Find the first 3 terms of this sequence.

, ,

(Total for Question 2 is 2 marks)

DO NOT WRITE IN THIS AREA
DO NOT WRITE IN THIS AREA
DO NOT WRITE IN THIS AREA
DO NOT WRITE IN THIS AREA
DO NOT WRITE IN THIS AREA
DO NOT WRITE IN THIS AREA

3 The lengths of the sides of a triangle are in the ratios 4 : 5 : 6
The perimeter of the triangle is 80 cm.

Find the length of the longest side of the triangle.

cm

(Total for Question 3 is 2 marks)

4 Factorise fully $9x^2y + 12xy^2z$

(Total for Question 4 is 2 marks)

5 Make x the subject of $y = \dfrac{8(x+1)}{w}$

(Total for Question 5 is 2 marks)

DO NOT WRITE IN THIS AREA
DO NOT WRITE IN THIS AREA
DO NOT WRITE IN THIS AREA
DO NOT WRITE IN THIS AREA
DO NOT WRITE IN THIS AREA
DO NOT WRITE IN THIS AREA

6 Simplify fully $\dfrac{(2xy^2)^3}{4xy^2}$

(Total for Question 6 is 2 marks)

7

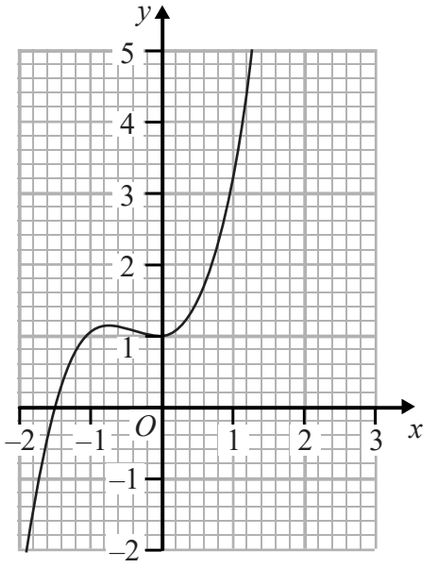

The diagram shows a curve drawn on a grid.

By drawing a suitable straight line on the grid, find an estimate, to one decimal place, of the gradient of the curve at the point when $x = 1$

(Total for Question 7 is 2 marks)

DO NOT WRITE IN THIS AREA
DO NOT WRITE IN THIS AREA
DO NOT WRITE IN THIS AREA
DO NOT WRITE IN THIS AREA
DO NOT WRITE IN THIS AREA
DO NOT WRITE IN THIS AREA

DO NOT WRITE IN THIS AREA
DO NOT WRITE IN THIS AREA
DO NOT WRITE IN THIS AREA
DO NOT WRITE IN THIS AREA
DO NOT WRITE IN THIS AREA
DO NOT WRITE IN THIS AREA

8 (a) Solve the inequality $5x + 4 < 20 - 3x$

(2)

(b)

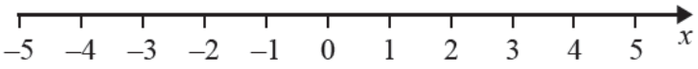

Represent, on the number line below, your solution of the inequality in part (a).

(1)

(Total for Question 8 is 3 marks)

9 The points O, A, B and C are such that $\overrightarrow{OA} = \begin{pmatrix} -2 \\ 4 \end{pmatrix}$, $\overrightarrow{OB} = \begin{pmatrix} 5 \\ -3 \end{pmatrix}$ and $\overrightarrow{AC} = \begin{pmatrix} -1 \\ -1 \end{pmatrix}$

Find $|\overrightarrow{BC}|$

$|\overrightarrow{BC}| =$

(Total for Question 9 is 3 marks)

10 (a) Write 340 000 000 in standard form.

(1)

(b) Calculate, giving your answer in standard form, $(2 \times 10^{99}) \div (5 \times 10^{110})$

(2)

(Total for Question 10 is 3 marks)

11 Given that, for all values of x,

$$2x^2 - 3x + 21 = a(x - b)^2 + c$$

find the value of a, the value of b and the value of c.

$a =$

$b =$

$c =$

(Total for Question 11 is 3 marks)

DO NOT WRITE IN THIS AREA
DO NOT WRITE IN THIS AREA
DO NOT WRITE IN THIS AREA
DO NOT WRITE IN THIS AREA
DO NOT WRITE IN THIS AREA
DO NOT WRITE IN THIS AREA

12

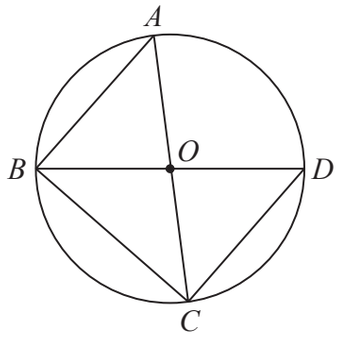

Diagram **NOT** accurately drawn

AOC and *BOD* are diameters of a circle, centre *O*.

Prove that triangle *ABC* and triangle *DCB* are congruent.

(Total for Question 12 is 3 marks)

DO NOT WRITE IN THIS AREA
DO NOT WRITE IN THIS AREA
DO NOT WRITE IN THIS AREA
DO NOT WRITE IN THIS AREA
DO NOT WRITE IN THIS AREA
DO NOT WRITE IN THIS AREA

13

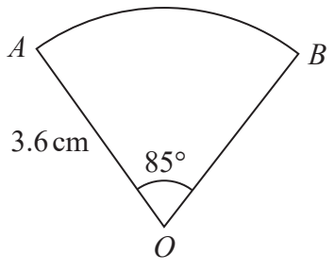

Diagram **NOT** accurately drawn

The diagram shows a sector *OAB* of a circle, centre *O*.

OA = *OB* = 3.6 cm
Angle *AOB* = 85°

Calculate the perimeter, in cm to 3 significant figures, of the sector *OAB*.

cm

(Total for Question 13 is 3 marks)

DO NOT WRITE IN THIS AREA
DO NOT WRITE IN THIS AREA
DO NOT WRITE IN THIS AREA
DO NOT WRITE IN THIS AREA
DO NOT WRITE IN THIS AREA
DO NOT WRITE IN THIS AREA

14

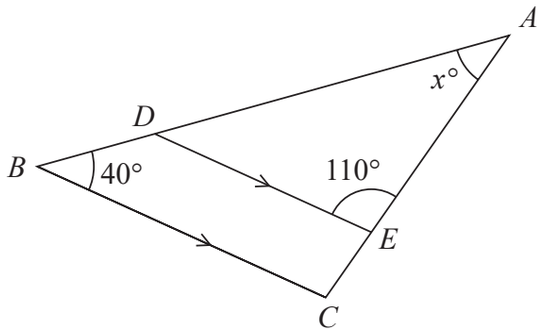

Diagram **NOT** accurately drawn

In the diagram, ABC is a triangle with point D on AB and point E on AC such that DE is parallel to BC.
$\angle ABC = 40°$ $\angle AED = 110°$ $\angle BAC = x°$

Find the value of x.
Give reasons for each stage of your working.

$x =$

(Total for Question 14 is 3 marks)

DO NOT WRITE IN THIS AREA
DO NOT WRITE IN THIS AREA
DO NOT WRITE IN THIS AREA
DO NOT WRITE IN THIS AREA
DO NOT WRITE IN THIS AREA
DO NOT WRITE IN THIS AREA

15 A car travelled at an average speed of 96 km/h for $1\frac{1}{2}$ hours and then travelled at an average speed of 56 km/h for $2\frac{1}{2}$ hours.

Calculate the average speed of the car for the whole journey.

km/h

(Total for Question 15 is 4 marks)

DO NOT WRITE IN THIS AREA
DO NOT WRITE IN THIS AREA
DO NOT WRITE IN THIS AREA
DO NOT WRITE IN THIS AREA
DO NOT WRITE IN THIS AREA
DO NOT WRITE IN THIS AREA

16

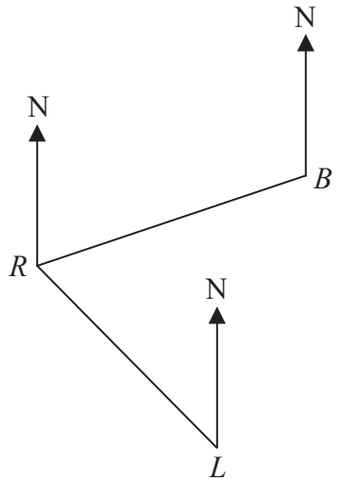

Diagram **NOT** accurately drawn

The diagram shows the position of a rock R, a boat B and a lighthouse L.
The bearing of L from R is 156°

(a) Calculate the bearing of R from L.

°

(1)

Given that the bearing of B from R is 072° and that $RB = RL$,

(b) calculate the bearing of L from B.

°

(3)

(Total for Question 16 is 4 marks)

DO NOT WRITE IN THIS AREA
DO NOT WRITE IN THIS AREA
DO NOT WRITE IN THIS AREA
DO NOT WRITE IN THIS AREA
DO NOT WRITE IN THIS AREA
DO NOT WRITE IN THIS AREA

17

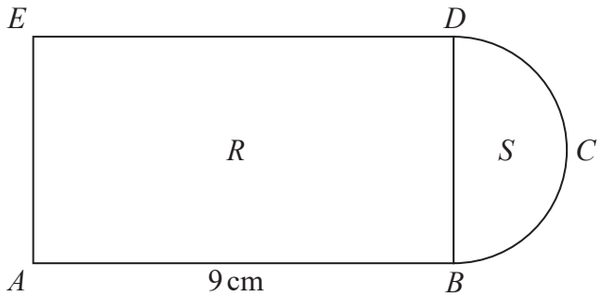

Diagram **NOT** accurately drawn

The diagram shows a shape *ABCDE* made from a rectangle *R* and a semicircle *S*.
The side *DB* of the rectangle is the diameter of the semicircle.

Given that $AB = 9$ cm and that the area of $S = 2\pi$ cm^2

find the area of *R*.

cm^2

(Total for Question 17 is 4 marks)

DO NOT WRITE IN THIS AREA
DO NOT WRITE IN THIS AREA
DO NOT WRITE IN THIS AREA
DO NOT WRITE IN THIS AREA
DO NOT WRITE IN THIS AREA
DO NOT WRITE IN THIS AREA

18

$$\mathbf{A} = \begin{pmatrix} -2 & -4 \\ 1 & 3 \end{pmatrix} \quad \mathbf{BA} = \begin{pmatrix} 2 & -8 \\ 1 & 2 \end{pmatrix}$$

Find the matrix **B**.

$$\begin{pmatrix} \quad & \quad \\ \quad & \quad \end{pmatrix}$$

(Total for Question 18 is 4 marks)

DO NOT WRITE IN THIS AREA
DO NOT WRITE IN THIS AREA
DO NOT WRITE IN THIS AREA
DO NOT WRITE IN THIS AREA
DO NOT WRITE IN THIS AREA
DO NOT WRITE IN THIS AREA

19 A solid cone has a mass of 1200 g, to 2 significant figures.
The area of the base of the cone is 38.5 cm^2, to 1 decimal place.
The height of the cone is 5.0 cm, to 2 significant figures.

Given that

$$\text{density} = \frac{\text{mass}}{\text{volume}}$$

calculate the upper bound of the density of the cone.
Give your answer to 3 significant figures.

g/cm^3

(Total for Question 19 is 4 marks)

DO NOT WRITE IN THIS AREA
DO NOT WRITE IN THIS AREA
DO NOT WRITE IN THIS AREA
DO NOT WRITE IN THIS AREA
DO NOT WRITE IN THIS AREA
DO NOT WRITE IN THIS AREA

20

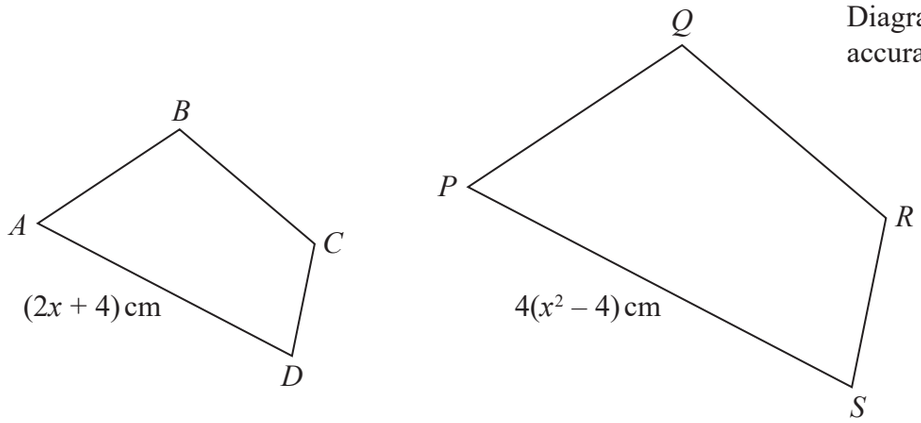

ABCD and *PQRS* are two similar quadrilaterals.

The side *AD* of length $(2x + 4)$ cm is the longest side of quadrilateral *ABCD*.

The side *PS* of length $4(x^2 - 4)$ cm is the longest side of quadrilateral *PQRS*.

The area of the quadrilateral *ABCD* is $10\,\text{cm}^2$

Show that the area, in cm^2, of the quadrilateral *PQRS* is $a(x - b)^2$
where a and b are integers to be found.

(Total for Question 20 is 4 marks)

DO NOT WRITE IN THIS AREA
DO NOT WRITE IN THIS AREA
DO NOT WRITE IN THIS AREA
DO NOT WRITE IN THIS AREA
DO NOT WRITE IN THIS AREA
DO NOT WRITE IN THIS AREA

21

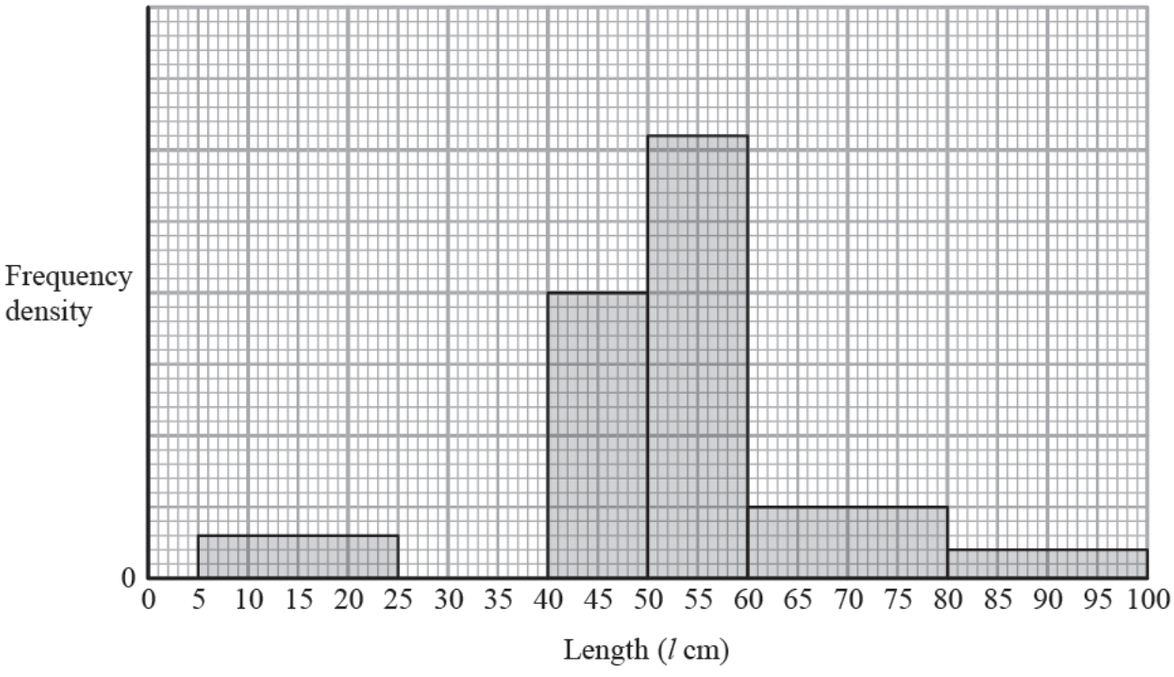

The lengths of cod caught by fishermen in a small fishing boat last month were measured.

The incomplete table and histogram below give information about the length of each cod caught last month.

Length (l cm)	**Number of cod**
$5 < l \leqslant 25$	30
$25 < l \leqslant 40$	75
$40 < l \leqslant 50$	100
$50 < l \leqslant 60$	155
$60 < l \leqslant 80$	
$80 < l \leqslant 100$	20

(a) Complete the table and the histogram.

(2)

P 6 0 7 9 2 A 0 1 6 2 4

DO NOT WRITE IN THIS AREA
DO NOT WRITE IN THIS AREA
DO NOT WRITE IN THIS AREA
DO NOT WRITE IN THIS AREA
DO NOT WRITE IN THIS AREA
DO NOT WRITE IN THIS AREA

Cod that have a length less than 35 cm are returned to the sea.

(b) Calculate an estimate, to one decimal place, of the percentage of cod caught that were returned to the sea from the boat last month.

%

(3)

(Total for Question 21 is 5 marks)

22 The width of a rectangle is x metres.
The length of the rectangle is 7 m longer than the width of the rectangle.

Find the set of values of x for which the area of the rectangle is less than 44 m^2
Show clear algebraic working.

(Total for Question 22 is 5 marks)

DO NOT WRITE IN THIS AREA
DO NOT WRITE IN THIS AREA
DO NOT WRITE IN THIS AREA
DO NOT WRITE IN THIS AREA
DO NOT WRITE IN THIS AREA
DO NOT WRITE IN THIS AREA

23 Josh asks the students in his form how many hours they played sport last week.

The table shows information about his results.

Number of hours (t)	**Frequency**
$0 \leqslant t < 1$	9
$1 \leqslant t < 2$	8
$2 \leqslant t < 3$	5
$3 \leqslant t < 4$	7
$4 \leqslant t < 6$	3
6 or more	0

(a) Find the class interval that contains the median number of hours.

(1)

(b) Calculate an estimate, to 3 significant figures, for the mean number of hours that the students in Josh's form played sport last week.

hours

(4)

(Total for Question 23 is 5 marks)

DO NOT WRITE IN THIS AREA
DO NOT WRITE IN THIS AREA
DO NOT WRITE IN THIS AREA
DO NOT WRITE IN THIS AREA
DO NOT WRITE IN THIS AREA
DO NOT WRITE IN THIS AREA

24 The function f is defined by $\mathrm{f}: x \mapsto 4 + \dfrac{3}{x} \quad x > 0$

(a) Find f(2)

(1)

(b) Find the range of f.

(1)

(c) Express the inverse function f^{-1} in the form $\mathrm{f}^{-1}: x \mapsto \ldots$

(3)

The function g is defined by $\mathrm{g}: x \mapsto 4x - 5$

(d) Express the composite function fg in the form $\mathrm{fg}(x) = \ldots$

(1)

(Total for Question 24 is 6 marks)

DO NOT WRITE IN THIS AREA
DO NOT WRITE IN THIS AREA
DO NOT WRITE IN THIS AREA
DO NOT WRITE IN THIS AREA
DO NOT WRITE IN THIS AREA
DO NOT WRITE IN THIS AREA

25

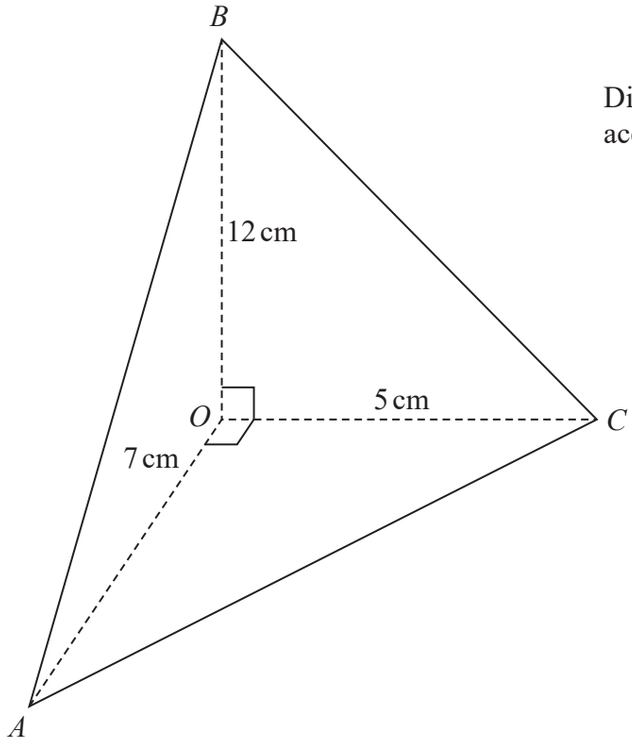

Diagram **NOT** accurately drawn

The diagram shows a pyramid with triangular base *OAC*. The edges *OA*, *OB* and *OC* of the pyramid are perpendicular to each other.

OA = 7 cm *OB* = 12 cm *OC* = 5 cm

(a) Calculate the volume, in cm^3, of the pyramid.

cm^3

(2)

DO NOT WRITE IN THIS AREA
DO NOT WRITE IN THIS AREA
DO NOT WRITE IN THIS AREA
DO NOT WRITE IN THIS AREA
DO NOT WRITE IN THIS AREA
DO NOT WRITE IN THIS AREA

(b) Calculate the area, in cm^2 to 3 significant figures, of triangle *ABC*.

cm^2

(6)

(Total for Question 25 is 8 marks)

Turn over for question 26

DO NOT WRITE IN THIS AREA
DO NOT WRITE IN THIS AREA
DO NOT WRITE IN THIS AREA
DO NOT WRITE IN THIS AREA
DO NOT WRITE IN THIS AREA
DO NOT WRITE IN THIS AREA

26 Solve the simultaneous equations

$$x^2 = 10 - y^2$$
$$x + 2y = 5$$

Show clear algebraic working.

DO NOT WRITE IN THIS AREA
DO NOT WRITE IN THIS AREA
DO NOT WRITE IN THIS AREA
DO NOT WRITE IN THIS AREA
DO NOT WRITE IN THIS AREA
DO NOT WRITE IN THIS AREA

DO NOT WRITE IN THIS AREA
DO NOT WRITE IN THIS AREA
DO NOT WRITE IN THIS AREA
DO NOT WRITE IN THIS AREA
DO NOT WRITE IN THIS AREA
DO NOT WRITE IN THIS AREA

(Total for Question 26 is 6 marks)

Turn over for question 27

27 A curve has equation $y = x^3 - 4x^2 + 2x$

Find the x coordinate of each of the points on the curve at which the gradient of the tangent to the curve is 2

(Total for Question 27 is 6 marks)

TOTAL FOR PAPER IS 100 MARKS

DO NOT WRITE IN THIS AREA
DO NOT WRITE IN THIS AREA
DO NOT WRITE IN THIS AREA