1

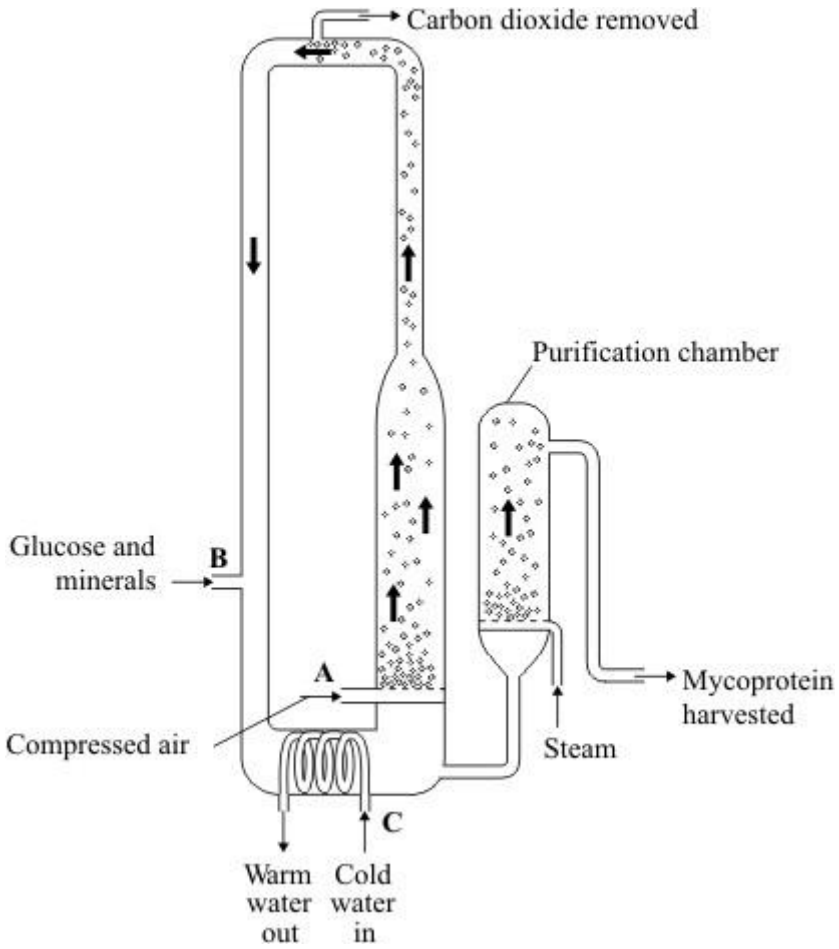

The diagram shows a fermenter. This fermenter is used for growing the fungus *Fusarium* which is used to make mycoprotein.

(a) Bubbles of air enter the fermenter at **A.**

Give **two** functions of the air bubbles.

1. _____

_____

2. _____

_____

(2)

(b) Glucose is added to the fermenter at **B.**

Explain why glucose is added.

_____

_____

(1)

(c) The fermenter is prevented from overheating by the cold water flowing in through the heat exchanger coils at **C.**

Explain what causes the fermenter to heat up.

_____

_____

(1)

(d) It is important to prevent microorganisms other than *Fusarium* from growing in the fermenter.

(i) Why is this important?

_____

_____

(1)

(ii) Suggest **two** ways in which contamination of the fermenter by microorganisms could be prevented.

1. _____

_____

2. _____

_____

(2)

(e) Human cells cannot make some of the amino acids which we need. We must obtain these amino acids from our diet.

The table shows the amounts of four of these amino acids present in mycoprotein, in beef and in wheat.

Name of amino acid	**Amount of amino acid per 100 g in mg**			**Daily amount needed by a 70 kg human in mg**
	Mycoprotein	**Beef**	**Wheat**	
Lysine	910	1600	300	840
Methionine	230	500	220	910
Phenylalanine	540	760	680	980
Threonine	610	840	370	490

A diet book states that mycoprotein is the best source of amino acids for the human diet.

Evaluate this statement.

Remember to include a conclusion in your evaluation.

_____

_____

_____

_____

_____

_____

_____

_____

(4)

(Total 11 marks)

2

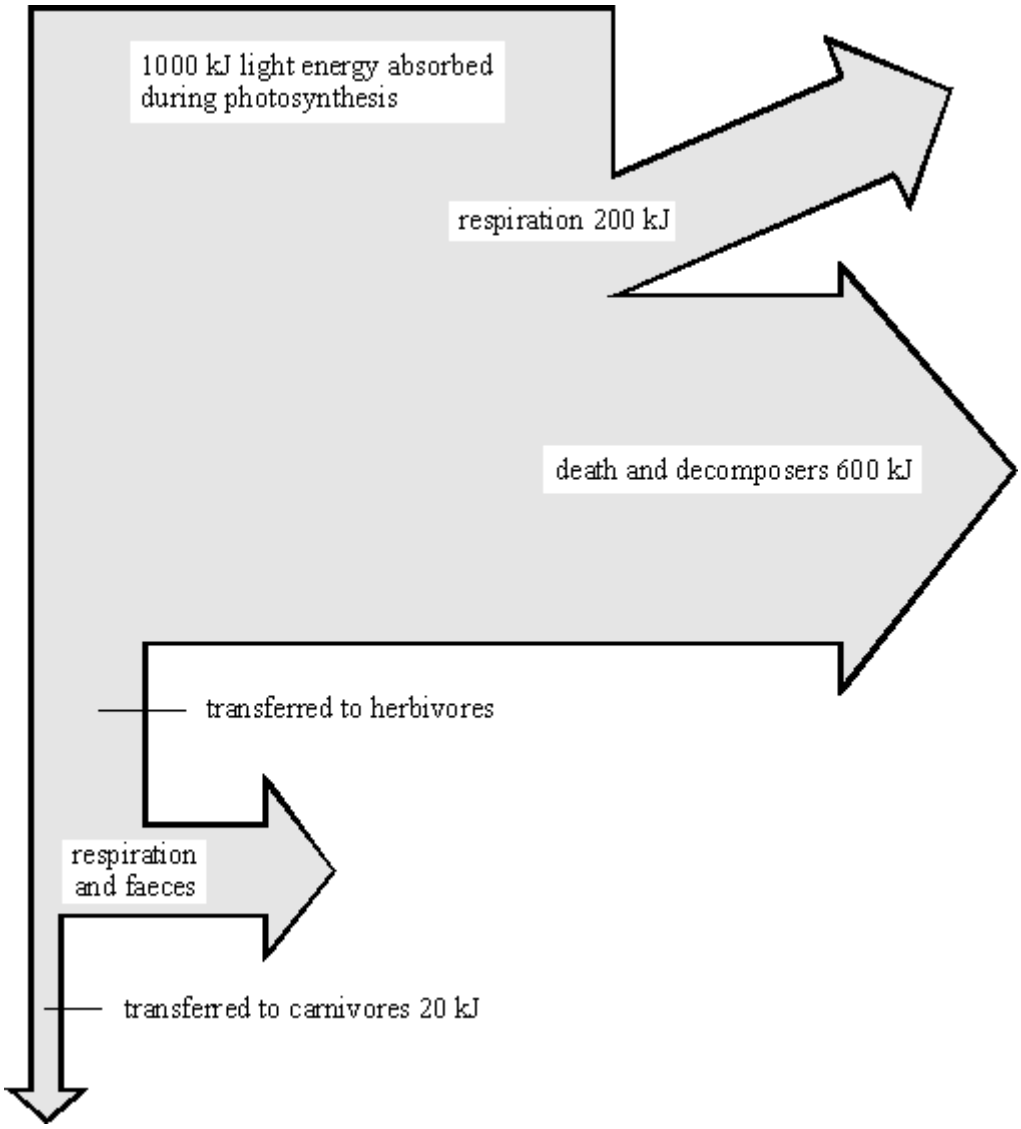

(a) The diagram shows what happens to each 1000 kJ of light energy absorbed by plants growing in a meadow.

Use the information from the diagram to calculate:

(i) how much energy was transferred to herbivores;

_____kJ

(1)

(ii) the percentage of the energy absorbed during photosynthesis that was eventually transferred to carnivores. Show your working.

_____%

(2)

(b) The table gives the energy output from some agricultural food chains.

FOOD CHAIN	ENERGY AVAILABLE TO HUMANS FROM FOOD CHAIN (kJ PER HECTARE OF CROP)
cereal crop ⇒ humans	800 000
cereal crop ⇒ pigs ⇒ humans	90 000
cereal crop ⇒ cattle ⇒ humans	30 000

Explain why the food chain *cereal crop* ⇒ *humans* gives far more energy than the other two food chains.

_____

_____

_____

_____

_____

_____

_____

_____

(3)

(c) The amounts of energy available to humans from the food chain
cereal crop ⇒ *pigs* ⇒ *humans*
can be increased by changing the conditions in which the pigs are kept.

Give **two** changes in conditions which would increase the amount of energy available. In each case explain why changing the condition would increase the available energy.

Change of condition 1 _____

Explanation _____

_____

_____

Change of condition 2 _____

Explanation _____

_____

_____

(4)
(Total 10 marks)

3

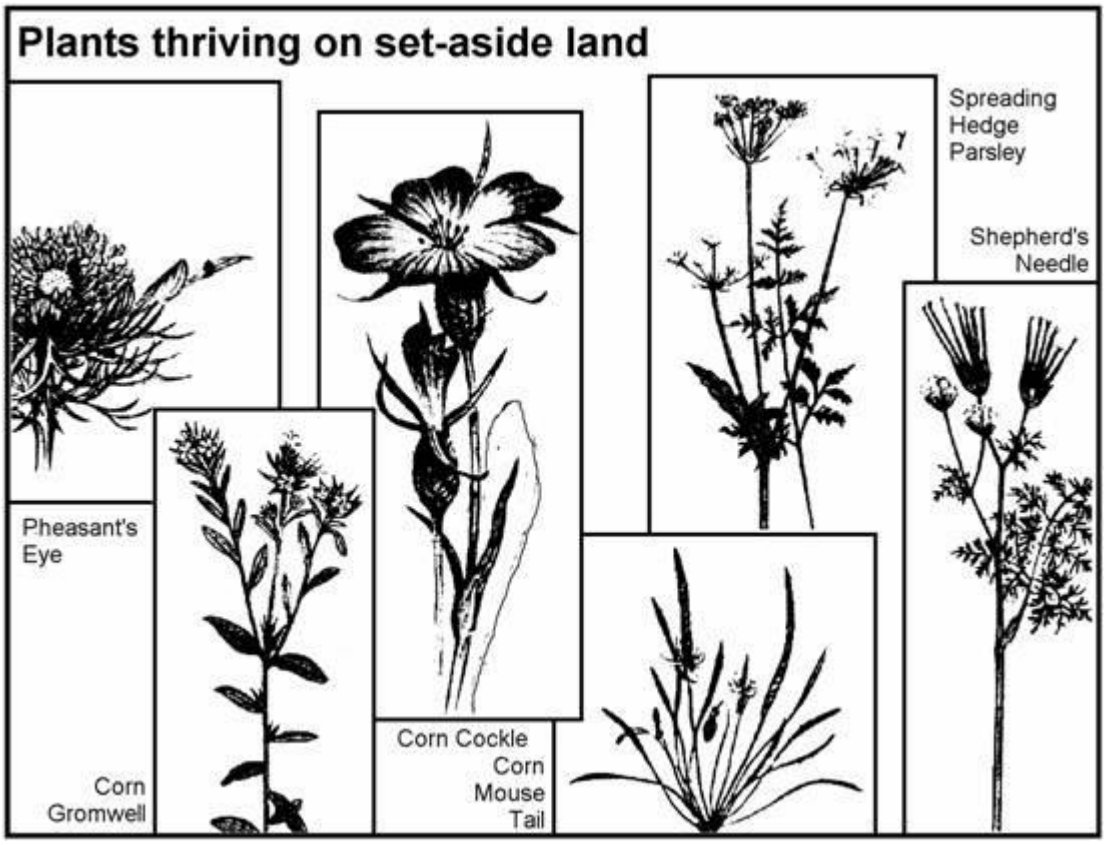

The drawings and text for this question are based on an article from The Independent newspaper.

Some of Britain's rarest wild flowers are likely to make a come-back thanks to an EC set-aside regime in which 15 per cent of arable land has been taken out of production.

As a result of this set-aside, shepherd's needle, pheasant's eye, corn gromwell, corn cockle, spreading hedge parsley and corn mouse tail are now thriving once again. They were once common in and around cereal fields and were even regarded as weeds, but were swept to near extinction by the intensification of agriculture after the Second World War. Their small, pale flowers are hardly seen. These plants cannot compete in fields where modern cereal crops are cultivated. Nor, however, do they flourish in semi-natural or wild habitats where nature is left to its own devices. They need farmland which is lightly tilled and cut once a year.

Dr Nick Sotherton, lowland research manager with the Game Conservancy Council, says that these species will flourish under the new rotational set-aside regime, in which farmers are compensated for taking land out of production in an attempt to end crop surpluses.

EC agriculture ministers are meeting to decide how much land should be used for rotational set-aside – in which a field is taken out of production for just one year before being replanted – and how much should be set-aside permanently. The ultimate set-aside is a wood, and Britain is seeking a forestry option.

The Game Conservancy Council says that the rotational scheme can benefit ground nesting birds as well as rare flowers that will not be helped by longer-term set-aside. But Richard Knight of the Wildlife Advisory Group, says "Non-rotational is better because it gives flora and fauna a chance to get well established".

"Intensification of agriculture" has led to the creation of artificial ecosystems.

(a) Explain how the creation of artificial ecosystems may have led to the near-extinction of the plants seen in the picture above.

_____

_____

_____

_____

_____

_____

(4)

(b) What would you recommend to ministers meeting to decide a policy involving rotational set-aside and permanent set-aside? Explain the reasons for your answer.

_____

_____

_____

_____

_____

(4)

(Total 8 marks)

4

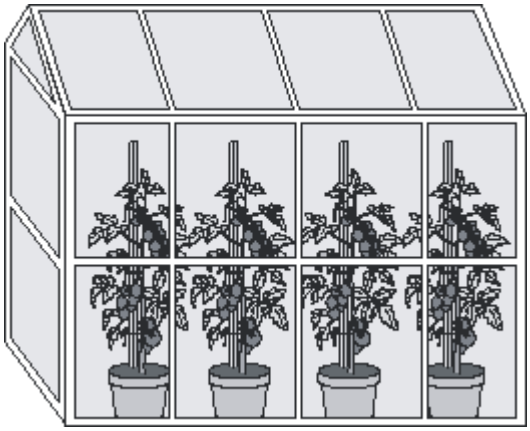

In this country most tomatoes are grown in greenhouses.

(a) Suggest **one** way in which a grower could increase the yield of tomatoes from plants growing in his greenhouse.

_____

_____

(1)

(b) Large supermarkets often import tomatoes from overseas.

(i) Suggest **two** reasons why a supermarket might decide to import tomatoes rather than buy them from British growers.

1. _____

_____

2. _____

_____

(2)

(ii) Importing tomatoes may be more damaging to the environment than selling tomatoes grown in this country.

Explain why.

_____

_____

_____

_____

(2)
(Total 5 marks)

5

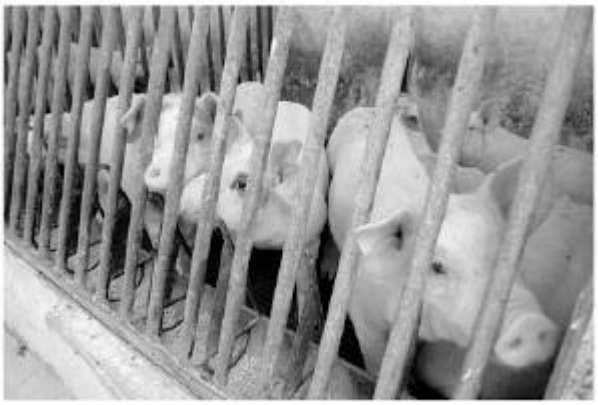

Food security is when a population has enough food to stay healthy.

Lack of food security is a global problem.

One way to maintain food security is to increase the efficiency of food production.

The diagram below shows how some pigs are farmed using intensive methods.

© Ingram Publishing/Thinkstock

(a) Some people think the farming methods shown in the diagram above are unethical.

Suggest **two** other possible disadvantages of intensive farming methods.

1. _____

_____

2. _____

_____

(2)

(b) Explain how the intensive farming of pigs increases the efficiency of food production.

(4)

(c) A newspaper reported that:

'Food security is a serious problem in remote communities in Canada. This is because Aboriginal communities are eating fewer traditional foods.'

One traditional food eaten by Aboriginal communities in Canada is seal.

Look at the table below

Year	Number of seals caught in thousands
2004	362
2005	316
2006	348
2007	224
2008	215
2009	91
2010	67

Calculate the percentage (%) decrease in the number of seals caught from 2004 to 2010.

_____

_____

Decrease in seals = _____ %

(2)

(d) The conclusion in the newspaper might **not** be correct.

Suggest **two** reasons why.

1. _____

_____

2. _____

_____

(2)

(Total 10 marks)

6

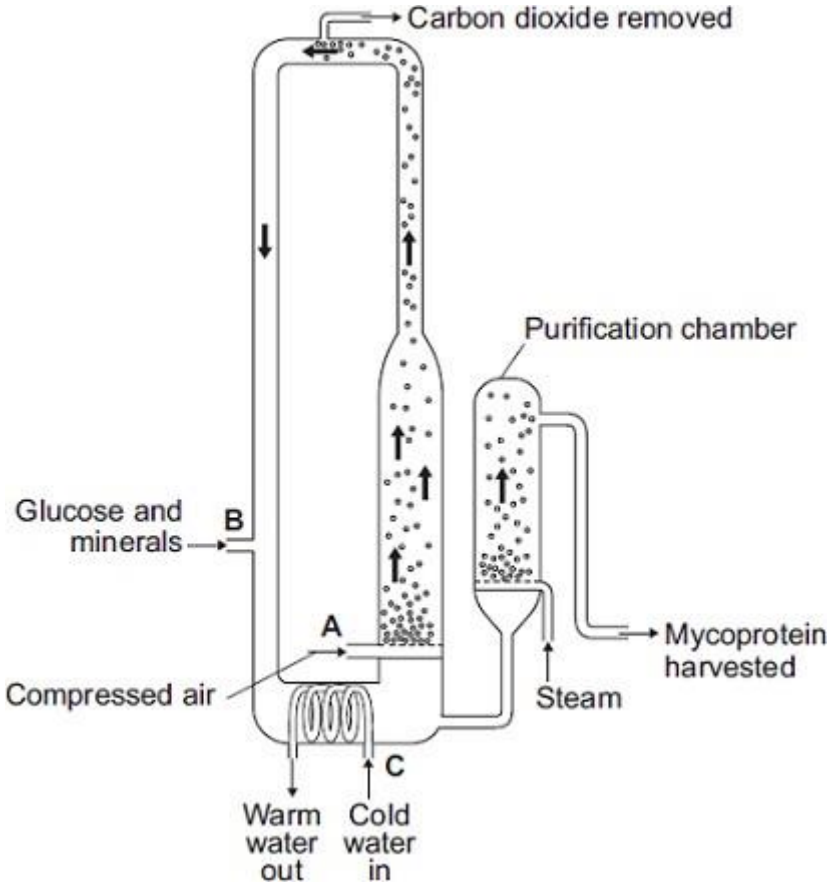

The diagram shows a fermenter. This fermenter is used for growing the fungus *Fusarium*.

Fusarium is used to make mycoprotein.

(a) Bubbles of air enter the fermenter at **A**.

Give **two** functions of the air bubbles.

1. _____

_____

2. _____

_____

(2)

(b) Why is glucose added to the fermenter?

_____

_____

(1)

(c) The fermenter is prevented from overheating by the cold water flowing in through the heat exchanger coils at **C**.

Name the process that causes the fermenter to heat up.

_____

(1)

(d) It is important to prevent microorganisms other than *Fusarium* growing in the fermenter.

(i) Why is this important?

_____

_____

(1)

(ii) Suggest **one** way in which contamination of the fermenter by microorganisms could be prevented.

_____

_____

(1)

(e) Human cells cannot make some of the amino acids which we need. We must obtain these amino acids from our diet.

The table shows the amounts of four of these amino acids present in mycoprotein, in beef and in wheat.

Name of amino acid	**Amount of amino acid per 100 g in mg**			**Daily amount needed by a 70 kg human in mg**
	Mycoprotein	**Beef**	**Wheat**	
Lysine	910	1600	300	840
Methionine	230	500	220	910
Phenylalanine	540	760	680	980
Threonine	610	840	370	490

A diet book states that mycoprotein is the best source of amino acids for the human diet.

Evaluate this statement.

Remember to include a conclusion in your evaluation.

(4)
(Total 10 marks)

7 **Figure 1** shows some information about 'stem cell burgers'.

Figure 1

The first laboratory burger has now been cooked

In July 2013 the first burger grown from cow stem cells was cooked.

Muscle stem cells from cows were grown into strands of beef in a laboratory. About 20 000 strands of beef were then made into a burger. The burger can be cooked and eaten by humans. This type of meat is called cultured meat.

The cultured meat is exactly the same as normal cow muscle tissue and the cells are not genetically modified.

(a) (i) Some scientists think using cultured meat instead of traditionally-produced meat will help reduce global warming.

Suggest **two** reasons why using cultured meat may slow down the rate of global warming.

1. _____

_____

2. _____

_____

(2)

(ii) Suggest **two** other possible advantages of producing cultured meat instead of farmed meat.

Do **not** refer to cost in your answer.

1. _____

_____

2. _____

_____

(2)

(b)

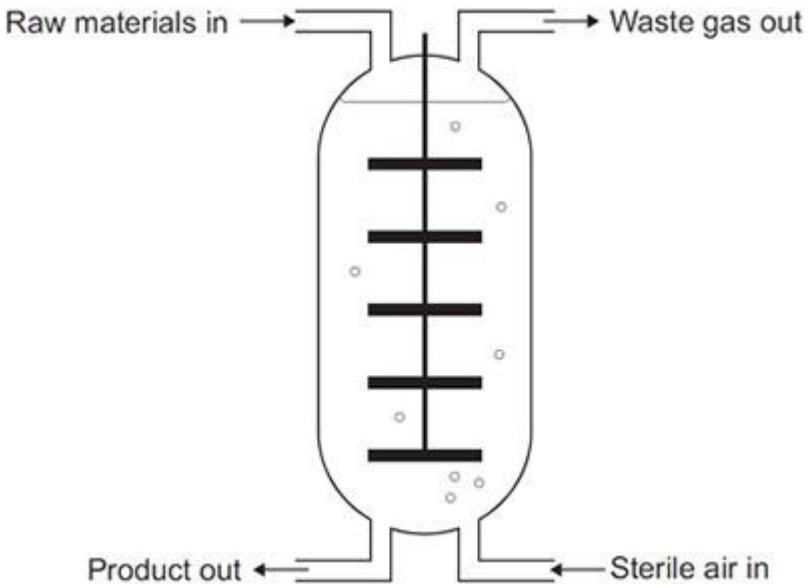

Figure 2

Mycoprotein is one type of food that is mass-produced.

Figure 2 shows a fermenter used to produce mycoprotein.

Describe how mycoprotein is produced.

(4)

(Total 8 marks)

Mark schemes

1 (a) circulation / mixing / described

1

or

temperature maintenance

supply oxygen

*do **not** allow oxygen for anaerobic respiration*

or

for aerobic conditions

or

for faster respiration

1

(b) any **one** from:

- energy supply / fuel
  or use in respiration

  *do **not** allow just food / growth*

  ignore reference to aerobic / anaerobic

- material for growth
  or to make mycoprotein

1

(c) (heat / energy) from respiration

allow exothermic reactions

allow description eg breakdown of glucose / catabolism

ignore metabolism

ignore aerobic / anaerobic

1

(d) (i) any **one** from:

- compete (with Fusarium) for food / oxygen
  or reduce yield of Fusarium

- make toxic waste products
  or they might cause disease / pathogenic
  or harmful to people / Fusarium

  *do **not** allow harmful unqualified*

1

(ii) any **two** from:

- steam / heat treat / sterilise fermenter (before use)
  not *just clean*
  allow sterilisation unqualified for ***1*** *mark*
- steam / heat treat / sterilise glucose / minerals / nutrients / water (before use)
  not *just use pure glucose*
- filter / sterilise air intake
- check there are no leaks

2

(e) any **three** from:

- beef is best **or** beef is better than mycoprotein(*)
- mycoprotein <u>mainly</u> better than wheat(*)
- more phenylalanine in wheat than in mycoprotein(*)
  allow equivalent numerical statements(*)
- but no information given on other amino acids / costs / foods

3

<u>overall conclusion</u>:

statement is incorrect

or

it would be the best source for vegetarians

or

for given amino acids, beef is the best source

or

three foods provide insufficient data to draw a valid conclusion

1

[11]

2 (a) (i) 200 kJ

for 1 mark

1

(ii) 2

gains 2 marks
(if answer incorrect, 20 / 1000 × 100 gains 1 mark)

2

(b) *ideas that*
energy lost by animal (pig / cattle) / extra stage / extra trophic level
in waste materials e.g.
in muscular activity / movement
in keeping body temperature higher than surroundings / lost as heat

any three for 1 mark each
references to respiration regarded as neutral

3

(c) *ideas that*
controlling (high) temperature of surroundings / keeping indoors / insulating
reduces energy transferred from animal as heat / animal uses body heat to maintain temperature restricting movement (e.g. caging or keeping in darkness)
reduces muscular contraction / muscular activity

each for 1 mark
accept respiration as explanation once only if neither explanation point has received credit
reject give more food / different food

4

[10]

3 (a) 4 of:
intensification due to need to improve efficiency of energy transfer;
has led to developing fast growing crop varieties;
native plants cannot compete with these;
for e.g. light/water/minerals;
effect of herbicides;
pesticides killing pollinating insects

each for 1 mark

4

(b) recommend a variety of measures; (can be implied)
because rotational will allow these species to continue;
permanent will allow others;
leading to conservation of a wide range of species

each for 1 mark

4

[8]

4 (a) any **one** from:

- increase / give light
- increase temperature / make warmer

award marks if the method by which these could be done is given
eg leave lights on all night **or** use a heater

- increase / give CO_2
- add fertiliser / nutrients / minerals / named
  allow nitrogen
  ignore 'food'

1

(b) (i) any **two** from:

- cheaper
  allow grow faster / more grown
- better quality / flavour
  ignore size
- available all year
  accept converse if clear that answer refers to use of British tomatoes
  allow 'Fair Trade'

2

(ii) any **two** from:

- greater distance **or** more food miles **or** more transport

idea of more needed only once

- transport needs (more) energy / fuel
- reference to eg greenhouse effect / global warming / pollution / CO_2 release / carbon footprint
  ignore ozone

2

[5]

5 (a) any **two** from:

- diseases spread more rapidly
- antibiotics can build up in the food chain
  or
  over use of antibiotics
- increased use of fossil fuels (to heat the barn)

2

(b) **Level 2 (3–4 marks):**
Clear statements made identifying the farming methods which are linked to relevant explanations of how this increases the efficiency of food production.

Level 1 (1–2 marks):
Simple statements made identifying the farming methods used, but no attempt to link to explanations of how this increases the efficiency of food production.

0 marks:
No relevant content.

Indicative content

statements:

- kept inside or in a temperature controlled environment
- kept enclosed or in a restricted environment

explanations:

- less energy / heat is lost in controlling body temperature
- less energy required for movement
- so more energy is available for growth
- less energy / heat is transferred to the environment

4

(c) (362 − 67 = 295) / 362 × 100

1

81 / 81.49 / 81.5

*allow 81 / 81.49 / 81.5 with no working shown for **2** marks*

1

(d) aboriginal people can eat other foods (so they may not be in food insecurity)

1

we do not know if other (traditional) food sources have declined

1

[10]

6 (a) circulating / mixing / described **or** temperature maintenance

1

supply oxygen
or for aerobic conditions
or for faster respiration

*do **not** allow oxygen for anaerobic respiration*

1

(b) energy supply / fuel / use in respiration

*do **not** allow just food / growth*

ignore reference to aerobic / anaerobic

or material for growth / to make mycoprotein

1

(c) <u>respiration</u>

allow exothermic reaction

allow catabolism

ignore metabolism

ignore aerobic / anaerobic

1

(d) (i) any **one** from:

- compete (with *Fusarium*) for food / oxygen **or** reduce yield of *Fusarium*
- make toxic waste products or they might cause disease / pathogenic **or** harmful to people / to *Fusarium*

*do **not** allow harmful unqualified*

1

(ii) steam / heat treat / sterilise fermenter (before use)

***not** just clean*

or
steam / heat treat / sterilise
glucose / minerals / nutrients / water (before use)
or
filter / sterilise air intake
or
check there are no leaks

*allow sterilisation unqualified **not** just use pure glucose*

1

(e) any **three** from:

- beef is best or beef is better than mycoprotein
- mycoprotein <u>mainly</u> better than wheat
- more phenylalanine in wheat than in mycoprotein

  allow equivalent numerical statements

- but no information given on other amino acids / costs / foods

3

<u>overall conclusion:</u>

statement is incorrect because
either
it would be the best source for vegetarians
or
for given amino acids, beef is the best source
or
three foods provide insufficient data to draw a valid conclusion

1

[10]

7 (a) (i) fewer cows

1

any **one** from:

- less methane

  *do **not** allow CH^4*

- less CO_2 in the atmosphere because of less deforestation **or** less plants consumed.

  *allow less CO_2 released into the atmosphere because less fuel used e.g. to heat cowsheds **or** to transport meat*

  *do **not** allow CO^2*

1

(ii) any **two** from:

- could be mass produced to feed an increasing population
- disease free meat
- no / low fat
- no harm to animals or less intensive farming

  allow (may be) suitable for vegetarians

- antibiotic free meat
- more land available for farming crops

  allow no energy loss along a food chain

2

(b) fungus / Fusarium

1

with glucose (syrup)

1

in aerobic conditions **or** in presence of oxygen

ignore air

1

mycoprotein is harvested / purified

allow ammonia added (as source of nitrogen)

ignore stirring / mixing and temperature

1

[8]