AQA, OCR, Edexcel

GCSE

# GCSE Maths

## Plotting Harder Graphs Answers

Name:

Mathsmadeeasy.co.uk

Total Marks: /12

Maths Made Easy © Complete Tuition Ltd 2017

# Harder graphs

1.

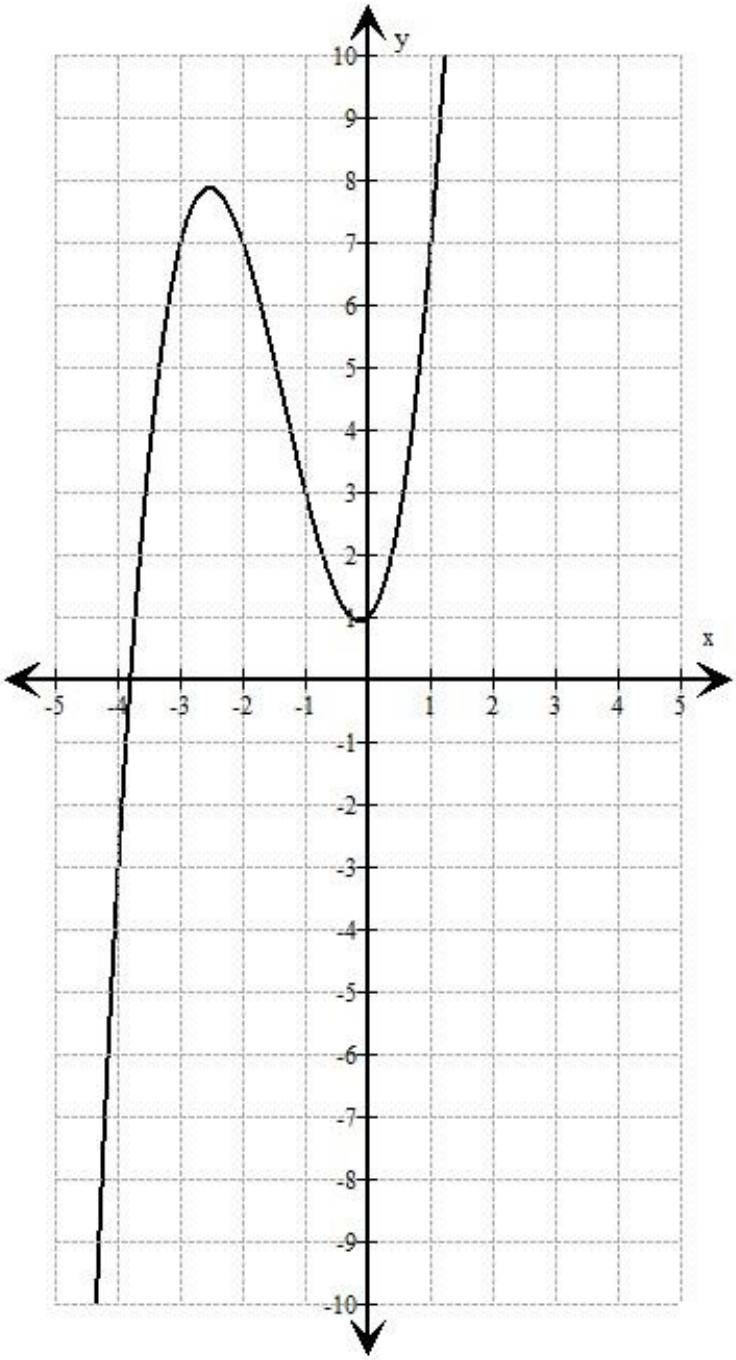

Draw the Graph of $y = x^3 + 4x^2 + x + 1$ for the values of x between -4 and 2.

| $x$ | -4 | -3 | -2 | -1 | 0 | 1 | 2 |
|---|---|---|---|---|---|---|---|
| $y$ | -3 | 7 | 7 | 3 | 1 | 7 | 27 |

(6 Marks)

Maths Made Easy © Complete Tuition Ltd 2017

2.

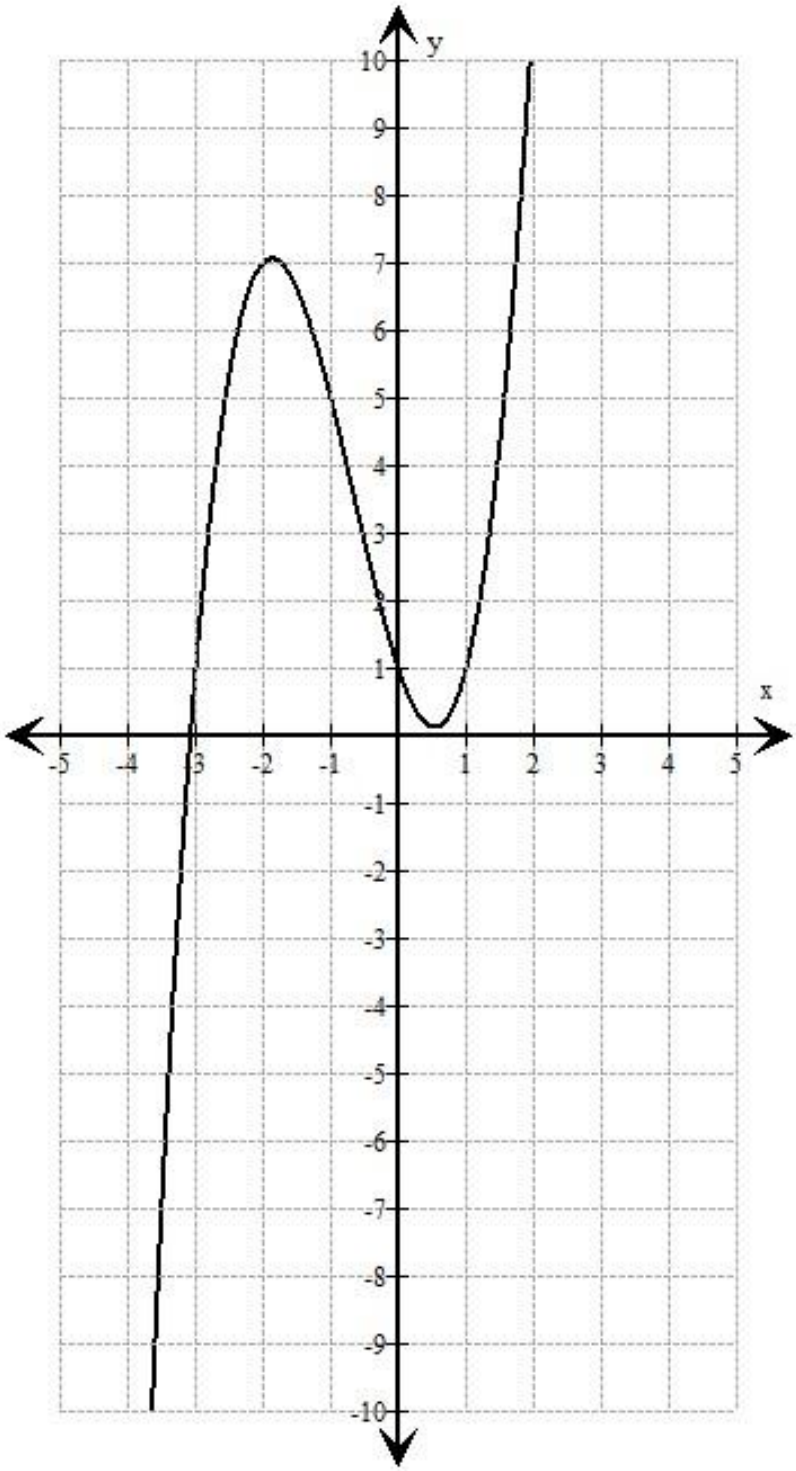

Draw the graph of $y$ = x^3+2x^2-3x+1 for the values of x between -4 and 2.

| $x$ | -4 | -3 | -2 | -1 | 0 | 1 | 2 |
|---|---|---|---|---|---|---|---|
| $y$ | -19 | 1 | 7 | 5 | 1 | 1 | 11 |

(6 Marks)

Maths Made Easy © Complete Tuition Ltd 2017

3.

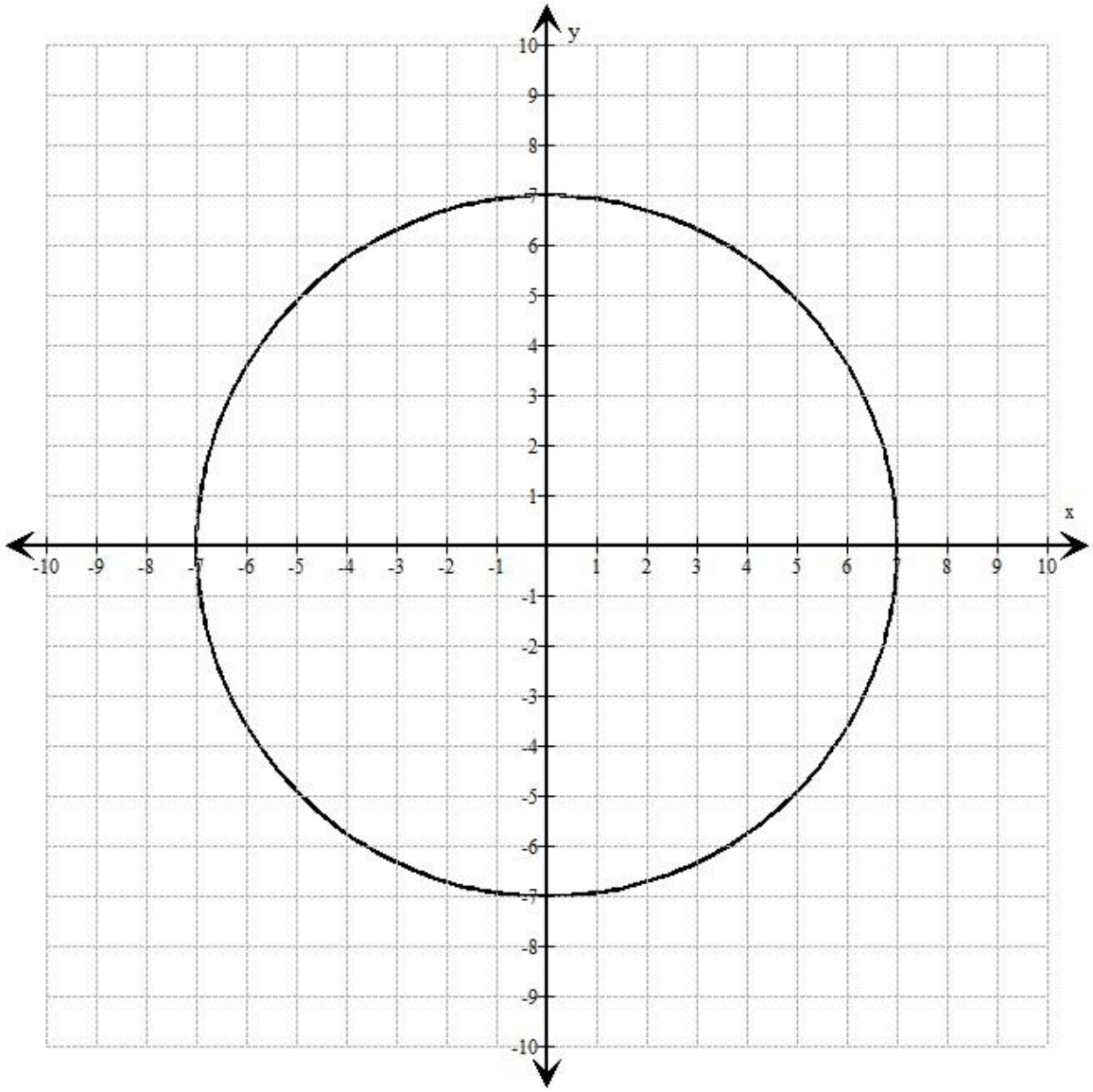

Draw the graph of $y^2 + x^2 = 49$ on the grid axis below:

(3 Marks)

Maths Made Easy © Complete Tuition Ltd 2017

4.

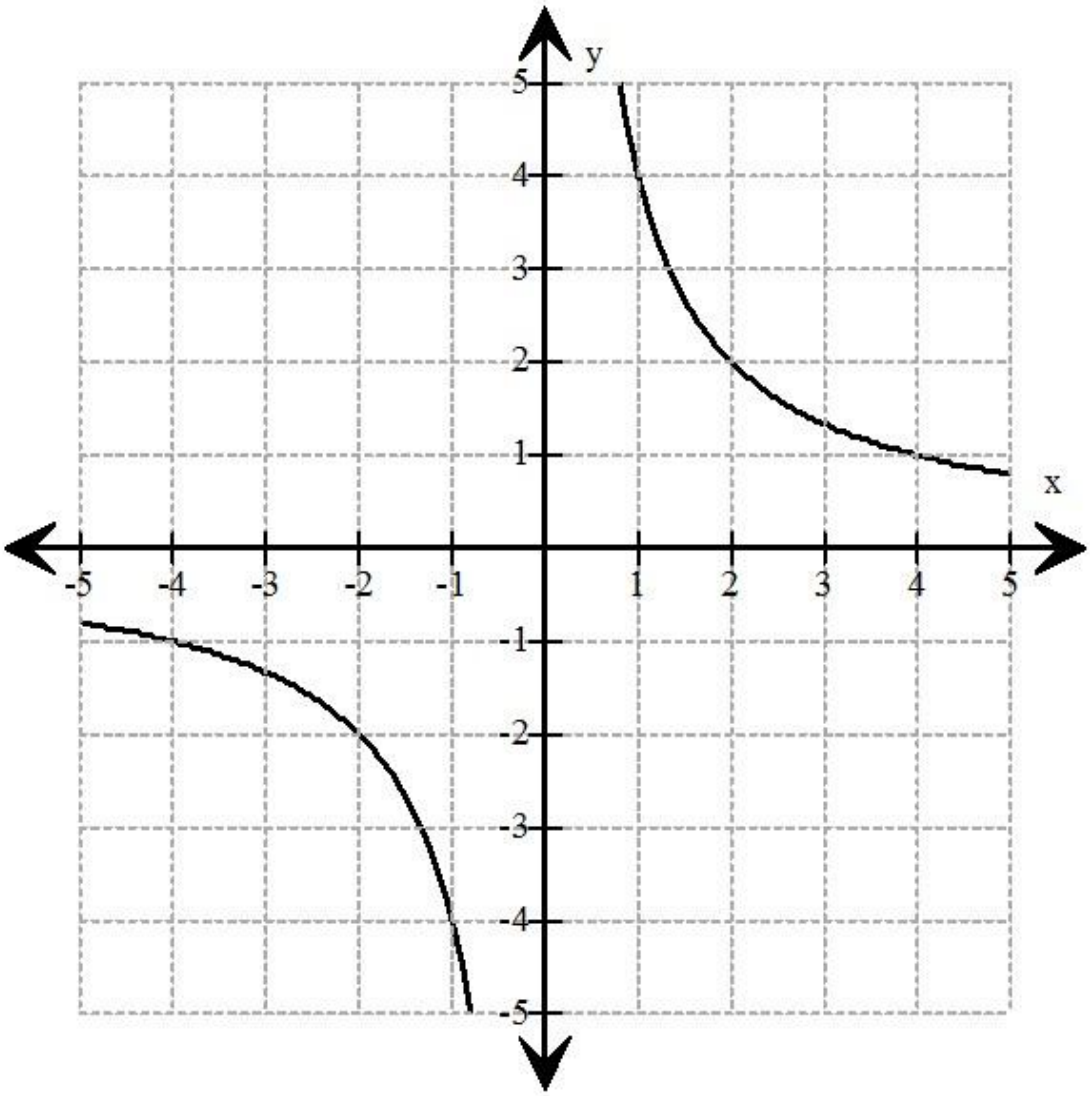

Draw the graph of $y = \frac{4}{x}$ for the values of x between -5 and 5. (Hard)

| $x$ | -5 | -4 | -3 | -2 | -1 | 0 | 1 | 2 | 3 | 4 | 5 |
|---|---|---|---|---|---|---|---|---|---|---|---|
| $y$ | -4/5 | -1 | -4/3 | -2 | -4 | | 4 | 2 | 4/3 | 1 | 4/5 |

(4 Marks)

5.

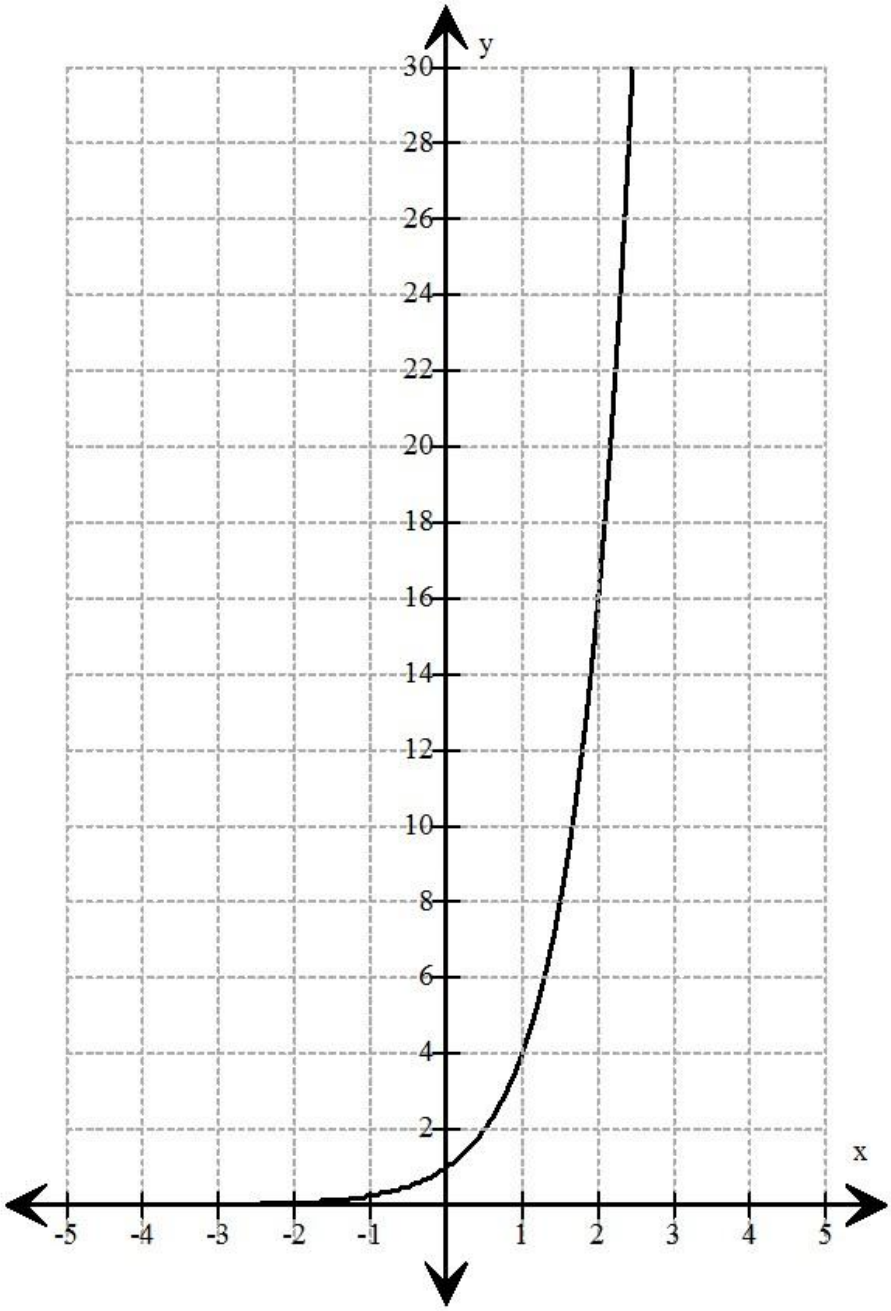

Draw the graph of $y = 4^x$ for values of x from -2 to 2. (Hard)

| x | -2 | -1 | 0 | 1 | 2 |
|---|---|---|---|---|---|
| y | 1/8 | ¼ | 1 | 4 | 16 |

(5 Marks)

Maths Made Easy © Complete Tuition Ltd 2017