AQA, OCR, Edexcel

GCSE

GCSE Maths

Inequality Graphs Answers

Name:

M M E

Mathsmadeeasy.co.uk

Total Marks: /16

Maths Made Easy © Complete Tuition Ltd 2017

Graphing Inequalities

1. On the axes below, shade the region which satisfies all the inequalities
   a.

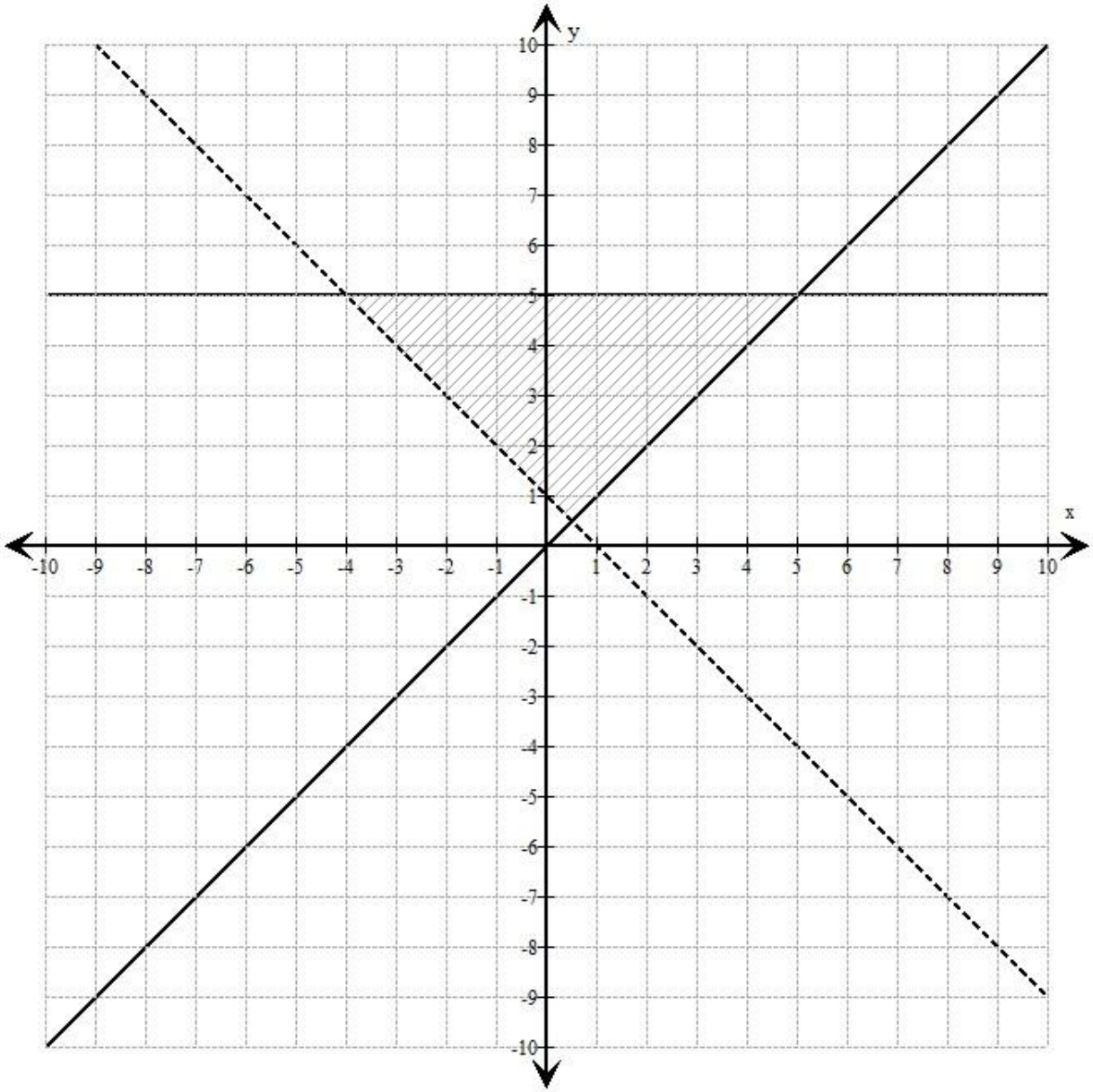

$y \leq 5\,,\;\; y \geq x,\;\; y > -x + 1$

(4 Marks)

Maths Made Easy © Complete Tuition Ltd 2017

b.

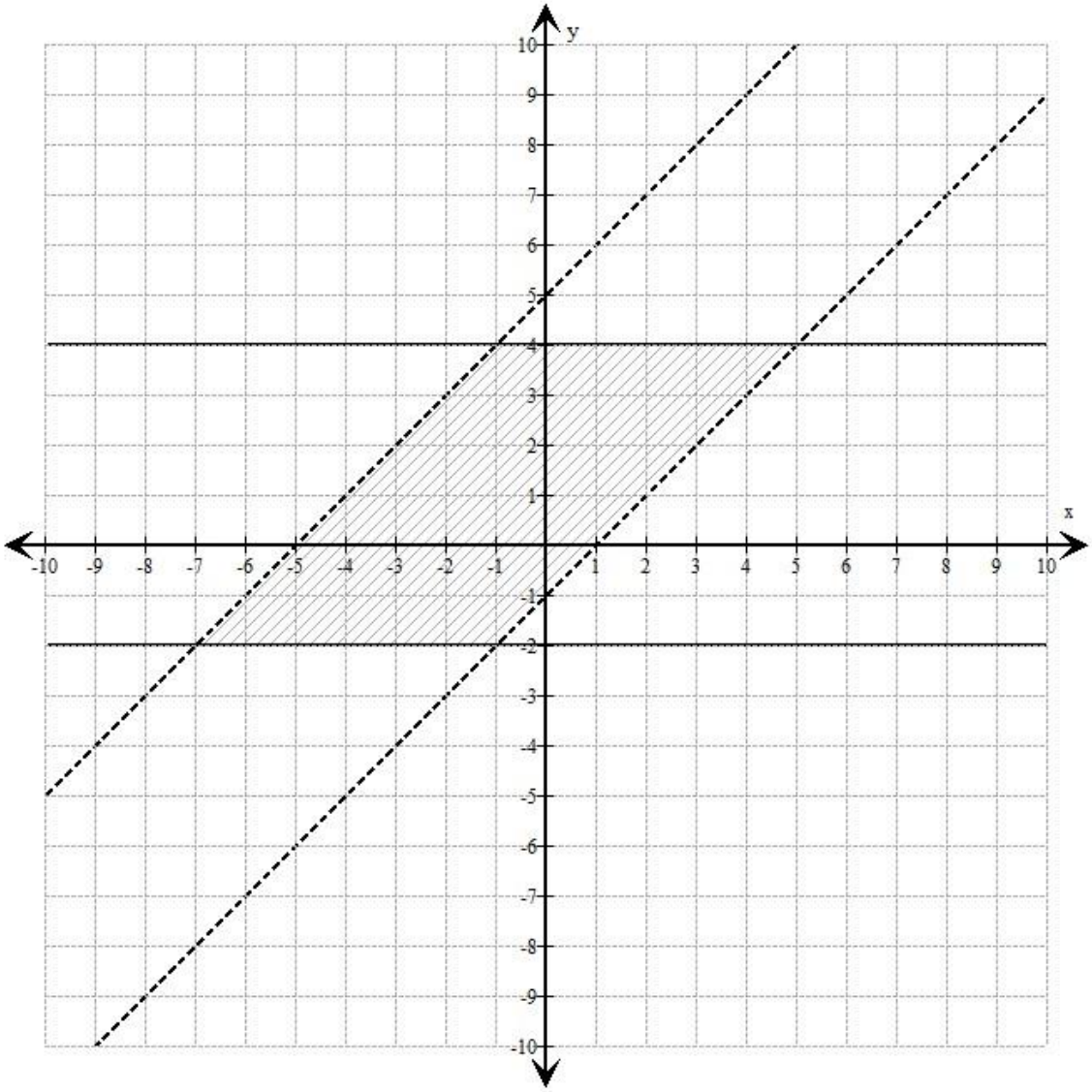

$y \leq 4, \quad y \geq -2, \quad y > x - 1, \quad y < x + 5$

(4 Marks)

Maths Made Easy © Complete Tuition Ltd 2017

c.

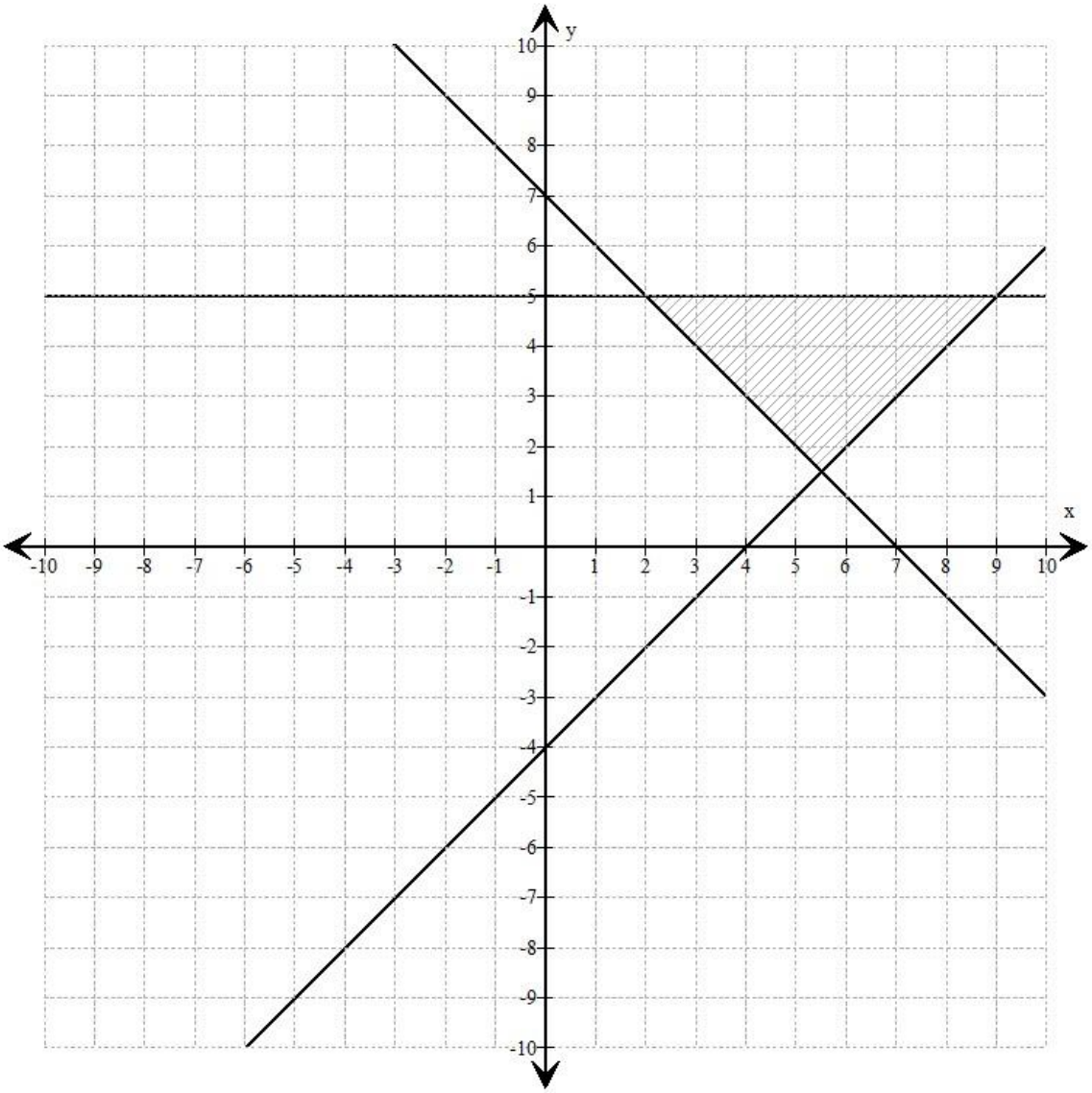

$y \leq 5, \qquad y \geq 7 - x, \qquad y \geq x - 4$

(4 marks)

d.

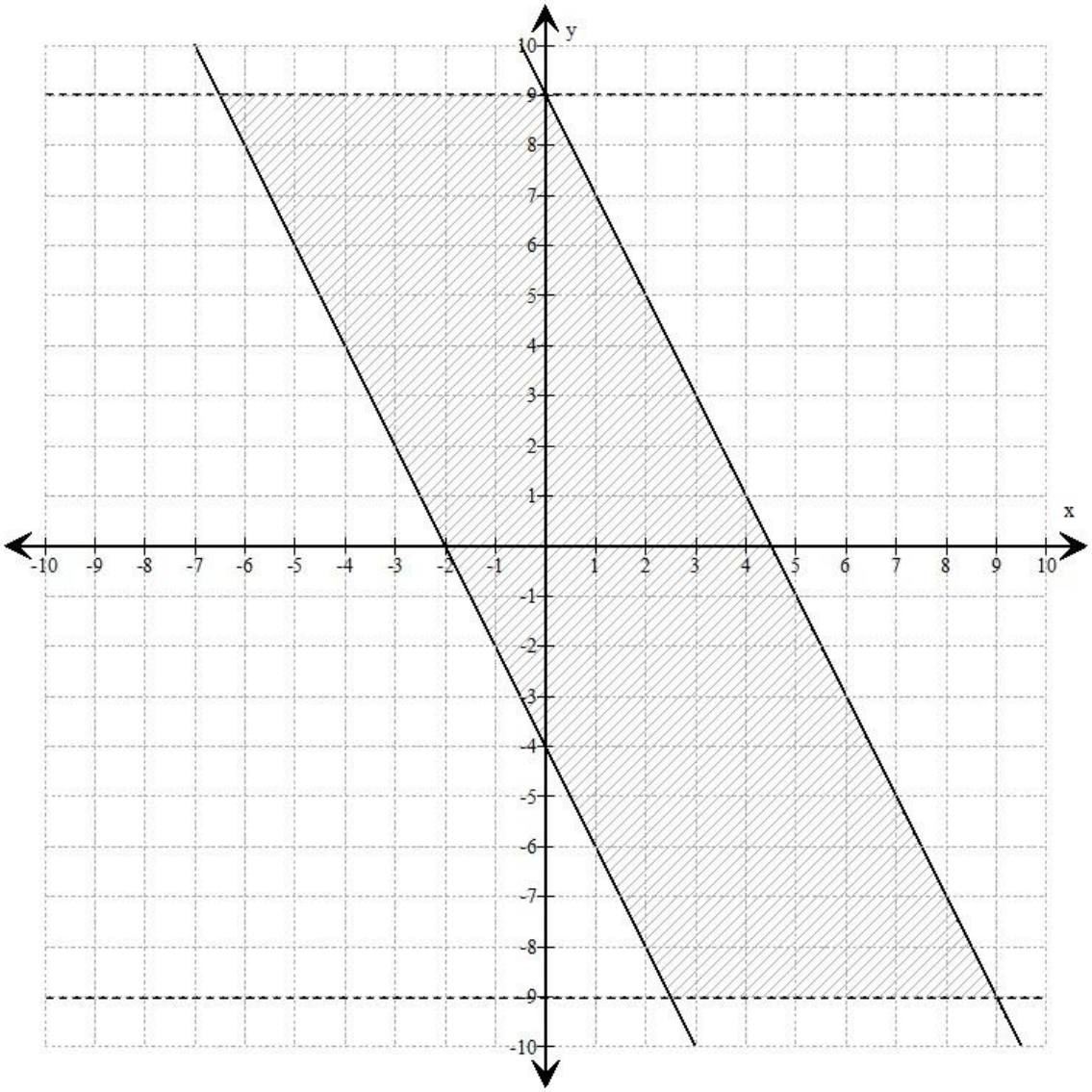

$y < 9, \qquad y > -9, \qquad y \leq 9 - 2x, \qquad y \geq -2x - 4$

(4 Marks)