Oxford Cambridge and RSA

Tuesday 7 June 2022 – Afternoon

A Level Mathematics A

H240/01 Pure Mathematics

Time allowed: 2 hours

You must have:
- the Printed Answer Booklet
- a scientific or graphical calculator

INSTRUCTIONS
- Use black ink. You can use an HB pencil, but only for graphs and diagrams.
- Write your answer to each question in the space provided in the **Printed Answer Booklet**. If you need extra space use the lined pages at the end of the Printed Answer Booklet. The question numbers must be clearly shown.
- Fill in the boxes on the front of the Printed Answer Booklet.
- Answer **all** the questions.
- Where appropriate, your answer should be supported with working. Marks might be given for using a correct method, even if your answer is wrong.
- Give non-exact numerical answers correct to **3** significant figures unless a different degree of accuracy is specified in the question.
- The acceleration due to gravity is denoted by $g\,\mathrm{m\,s^{-2}}$. When a numerical value is needed use $g = 9.8$ unless a different value is specified in the question.
- Do **not** send this Question Paper for marking. Keep it in the centre or recycle it.

INFORMATION
- The total mark for this paper is **100**.
- The marks for each question are shown in brackets **[ ]**.
- This document has **8** pages.

ADVICE
- Read each question carefully before you start your answer.

© OCR 2022 [603/1038/8]
DC (LK/SG) 306468/3
OCR is an exempt Charity

Formulae
A Level Mathematics A (H240)

Arithmetic series

$S_n = \frac{1}{2}n(a+l) = \frac{1}{2}n\{2a+(n-1)d\}$

Geometric series

$$S_n = \frac{a(1-r^n)}{1-r}$$

$$S_\infty = \frac{a}{1-r} \quad \text{for } |r| < 1$$

Binomial series

$$(a+b)^n = a^n + {}^n\mathrm{C}_1 a^{n-1}b + {}^n\mathrm{C}_2 a^{n-2}b^2 + \ldots + {}^n\mathrm{C}_r a^{n-r}b^r + \ldots + b^n \qquad (n \in \mathbb{N})$$

where ${}^n\mathrm{C}_r = {}_n\mathrm{C}_r = \binom{n}{r} = \frac{n!}{r!(n-r)!}$

$$(1+x)^n = 1 + nx + \frac{n(n-1)}{2!}x^2 + \ldots + \frac{n(n-1)\ldots(n-r+1)}{r!}x^r + \ldots \qquad (|x| < 1, n \in \mathbb{R})$$

Differentiation

$\mathrm{f}(x)$	$\mathrm{f}'(x)$
$\tan kx$	$k\sec^2 kx$
$\sec x$	$\sec x \tan x$
$\cot x$	$-\mathrm{cosec}^2 x$
$\mathrm{cosec}\, x$	$-\mathrm{cosec}\, x \cot x$

Quotient rule $y = \frac{u}{v}$, $\frac{\mathrm{d}y}{\mathrm{d}x} = \frac{v\frac{\mathrm{d}u}{\mathrm{d}x} - u\frac{\mathrm{d}v}{\mathrm{d}x}}{v^2}$

Differentiation from first principles

$$\mathrm{f}'(x) = \lim_{h \to 0} \frac{\mathrm{f}(x+h) - \mathrm{f}(x)}{h}$$

Integration

$$\int \frac{\mathrm{f}'(x)}{\mathrm{f}(x)}\,\mathrm{d}x = \ln|\mathrm{f}(x)| + c$$

$$\int \mathrm{f}'(x)\big(\mathrm{f}(x)\big)^n\,\mathrm{d}x = \frac{1}{n+1}\big(\mathrm{f}(x)\big)^{n+1} + c$$

Integration by parts $\int u\frac{\mathrm{d}v}{\mathrm{d}x}\,\mathrm{d}x = uv - \int v\frac{\mathrm{d}u}{\mathrm{d}x}\,\mathrm{d}x$

Small angle approximations

$\sin\theta \approx \theta$, $\cos\theta \approx 1 - \frac{1}{2}\theta^2$, $\tan\theta \approx \theta$ where θ is measured in radians

© OCR 2022

Trigonometric identities

$\sin(A \pm B) = \sin A \cos B \pm \cos A \sin B$

$\cos(A \pm B) = \cos A \cos B \mp \sin A \sin B$

$\tan(A \pm B) = \dfrac{\tan A \pm \tan B}{1 \mp \tan A \tan B} \qquad \left(A \pm B \neq (k + \tfrac{1}{2})\pi\right)$

Numerical methods

Trapezium rule: $\int_a^b y\,\mathrm{d}x \approx \frac{1}{2}h\{(y_0 + y_n) + 2(y_1 + y_2 + \ldots + y_{n-1})\}$, where $h = \dfrac{b-a}{n}$

The Newton-Raphson iteration for solving $\mathrm{f}(x) = 0$: $x_{n+1} = x_n - \dfrac{\mathrm{f}(x_n)}{\mathrm{f}'(x_n)}$

Probability

$\mathrm{P}(A \cup B) = \mathrm{P}(A) + \mathrm{P}(B) - \mathrm{P}(A \cap B)$

$\mathrm{P}(A \cap B) = \mathrm{P}(A)\mathrm{P}(B \mid A) = \mathrm{P}(B)\mathrm{P}(A \mid B)$ **or** $\mathrm{P}(A \mid B) = \dfrac{\mathrm{P}(A \cap B)}{\mathrm{P}(B)}$

Standard deviation

$\sqrt{\dfrac{\Sigma(x-\bar{x})^2}{n}} = \sqrt{\dfrac{\Sigma x^2}{n} - \bar{x}^2}$ **or** $\sqrt{\dfrac{\Sigma f(x-\bar{x})^2}{\Sigma f}} = \sqrt{\dfrac{\Sigma f x^2}{\Sigma f} - \bar{x}^2}$

The binomial distribution

If $X \sim \mathrm{B}(n, p)$ then $\mathrm{P}(X = x) = \dbinom{n}{x} p^x (1-p)^{n-x}$, mean of X is np, variance of X is $np(1-p)$

Hypothesis test for the mean of a normal distribution

If $X \sim \mathrm{N}(\mu, \sigma^2)$ then $\overline{X} \sim \mathrm{N}\left(\mu, \dfrac{\sigma^2}{n}\right)$ and $\dfrac{\overline{X} - \mu}{\sigma / \sqrt{n}} \sim \mathrm{N}(0, 1)$

Percentage points of the normal distribution

If Z has a normal distribution with mean 0 and variance 1 then, for each value of p, the table gives the value of z such that $\mathrm{P}(Z \leqslant z) = p$.

p	0.75	0.90	0.95	0.975	0.99	0.995	0.9975	0.999	0.9995
z	0.674	1.282	1.645	1.960	2.326	2.576	2.807	3.090	3.291

Kinematics

Motion in a straight line	Motion in two dimensions
$v = u + at$	$\mathbf{v} = \mathbf{u} + \mathbf{a}t$
$s = ut + \frac{1}{2}at^2$	$\mathbf{s} = \mathbf{u}t + \frac{1}{2}\mathbf{a}t^2$
$s = \frac{1}{2}(u + v)t$	$\mathbf{s} = \frac{1}{2}(\mathbf{u} + \mathbf{v})t$
$v^2 = u^2 + 2as$	
$s = vt - \frac{1}{2}at^2$	$\mathbf{s} = \mathbf{v}t - \frac{1}{2}\mathbf{a}t^2$

Answer **all** the questions.

1

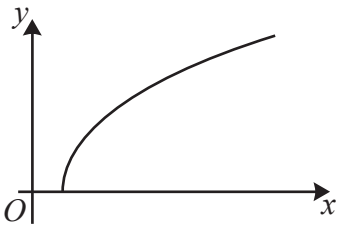

The diagram shows part of the curve $y = \sqrt{x^2 - 1}$.

(a) Use the trapezium rule with 4 intervals to find an estimate for $\int_1^3 \sqrt{x^2 - 1}\,\mathrm{d}x$.

Give your answer correct to **3** significant figures. **[4]**

(b) State whether the value from part **(a)** is an under-estimate or an over-estimate, giving a reason for your answer. **[1]**

(c) Explain how the trapezium rule could be used to obtain a more accurate estimate. **[1]**

2 **(a)** Given that a and b are real numbers, find a counterexample to disprove the statement that, if $a > b$, then $a^2 > b^2$. **[1]**

(b) A student writes the statement that $\sin x° = 0.5 \Longleftrightarrow x° = 30°$.

(i) Explain why this statement is incorrect. **[1]**

(ii) Write a corrected version of this statement. **[1]**

(c) Prove that the sum of four consecutive multiples of 4 is always a multiple of 8. **[3]**

3 **(a)** **In this question you must show detailed reasoning.**

Find the coordinates of the points of intersection of the curves with equations $y = x^2 - 2x + 1$ and $y = -x^2 + 6x - 5$. **[4]**

(b)

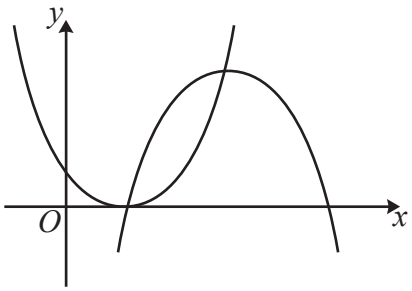

The diagram shows the curves $y = x^2 - 2x + 1$ and $y = -x^2 + 6x - 5$.
This diagram is repeated in the Printed Answer Booklet.

On the diagram in the Printed Answer Booklet, draw the line $y = 2x - 2$. **[2]**

(c) Show on your diagram in the Printed Answer Booklet the region of the x-y plane within which all three of the following inequalities are satisfied.

$y \geqslant x^2 - 2x + 1$ $\qquad$ $y \leqslant -x^2 + 6x - 5$ $\qquad$ $y \leqslant 2x - 2$

You should indicate the region for which all the inequalities hold by labelling the region R. **[1]**

4 **(a)** Write $2x^2 + 6x + 7$ in the form $p(x+q)^2 + r$, where p, q and r are constants. **[3]**

(b) State the coordinates of the minimum point on the graph of $y = 2x^2 + 6x + 7$. **[2]**

(c) Hence deduce

- the minimum value of $2\tan^2\theta + 6\tan\theta + 7$,
- the smallest positive value of θ, in degrees, for which the minimum value occurs. **[3]**

5 **(a)** The graph of $y = 2^x$ can be transformed to the graph of $y = 2^{x+4}$ **either** by a translation **or** by a stretch.

(i) Give full details of the translation. **[2]**

(ii) Give full details of the stretch. **[2]**

(b) **In this question you must show detailed reasoning.**

Solve the equation $\log_2(8x) = 1 - \log_2(1 - x)$. **[4]**

6 **(a)** Find the first four terms in the expansion of $(3+2x)^5$ in ascending powers of x. **[4]**

(b) Hence determine the coefficient of y^3 in the expansion of $(3+2y+4y^2)^5$. **[4]**

7 A curve has equation $2x^3+6xy-3y^2=2$.

Show that there are no points on this curve where the tangent is parallel to $y=x$. **[8]**

8 **(a)** Substance A is decaying exponentially such that its mass is m grams at time t minutes. Find the missing values of m and t in the following table.

t	0	10		50
m	1250	750	450	

[2]

(b) Substance B is also decaying exponentially, according to the model $m=160\mathrm{e}^{-0.055t}$, where m grams is its mass after t minutes.

(i) Determine the value of t for which the mass of substance B is half of its original mass. **[3]**

(ii) Determine the rate of decay of substance B when $t=15$. **[3]**

(c) State whether substance A or substance B is decaying at a faster rate, giving a reason for your answer. **[1]**

9 Use the substitution $x=2\sin\theta$ to show that $\int_1^{\sqrt{3}}\sqrt{4-x^2}\,\mathrm{d}x=\frac{1}{3}\pi$. **[7]**

10

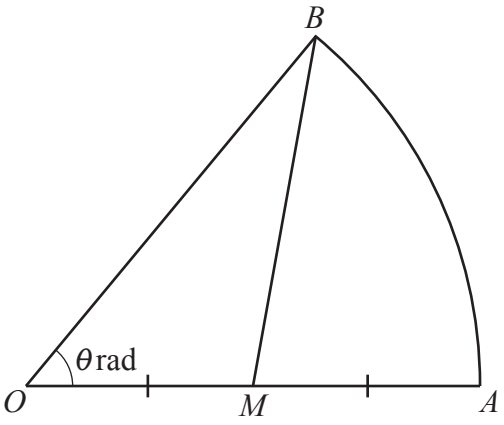

The diagram shows a sector OAB of a circle with centre O and radius OA. The angle AOB is θ radians. M is the mid-point of OA. The ratio of areas $OMB : MAB$ is 2:3.

(a) Show that $\theta = 1.25 \sin\theta$. **[4]**

The equation $\theta = 1.25 \sin\theta$ has only one root for $\theta > 0$.

(b) This root can be found by using the iterative formula $\theta_{n+1} = 1.25 \sin\theta_n$ with a starting value of $\theta_1 = 0.5$.

- Write down the values of θ_2, θ_3 and θ_4.
- Hence find the value of this root correct to **3** significant figures. **[3]**

(c) The diagram in the Printed Answer Booklet shows the graph of $y = 1.25 \sin\theta$, for $0 \leqslant \theta \leqslant \pi$.

- Use this diagram to show how the iterative process used in **(b)** converges to this root.
- State the type of convergence. **[3]**

(d) Draw a suitable diagram to show why using an iterative process with the formula $\theta_{n+1} = \sin^{-1}(0.8\theta_n)$ does not converge to the root found in **(b)**. **[2]**

11 The gradient function of a curve is given by $\dfrac{dy}{dx} = \dfrac{3x^2 \ln x}{e^{3y}}$.

The curve passes through the point (e, 1).

(a) Find the equation of this curve, giving your answer in the form $e^{3y} = f(x)$. **[6]**

(b) Show that, when $x = e^2$, the y-coordinate of this curve can be written as $y = a + \frac{1}{3}\ln(be^3 + c)$, where a, b and c are constants to be determined. **[3]**

12 A curve has parametric equations $x = \frac{1}{t}$, $y = 2t$. The point P is $\left(\frac{1}{p}, 2p\right)$.

(a) Show that the equation of the tangent at P can be written as $y = -2p^2x + 4p$. **[4]**

The tangent to this curve at P crosses the x-axis at the point A and the normal to this curve at P crosses the x-axis at the point B.

(b) Show that the ratio $PA : PB$ is $1 : 2p^2$. **[8]**

END OF QUESTION PAPER

OCR
Oxford Cambridge and RSA

Copyright Information

OCR is committed to seeking permission to reproduce all third-party content that it uses in its assessment materials. OCR has attempted to identify and contact all copyright holders whose work is used in this paper. To avoid the issue of disclosure of answer-related information to candidates, all copyright acknowledgements are reproduced in the OCR Copyright Acknowledgements Booklet. This is produced for each series of examinations and is freely available to download from our public website (www.ocr.org.uk) after the live examination series.

If OCR has unwittingly failed to correctly acknowledge or clear any third-party content in this assessment material, OCR will be happy to correct its mistake at the earliest possible opportunity.

For queries or further information please contact The OCR Copyright Team, The Triangle Building, Shaftesbury Road, Cambridge CB2 8EA.

OCR is part of Cambridge University Press & Assessment, which is itself a department of the University of Cambridge.

© OCR 2022