AQA, OCR, Edexcel

GCSE Science

GCSE Biology

Abiotic and Biotic Factors Questions

Name:

M M E

Mathsmadeeasy.co.uk

Total Marks: /22

Maths Made Easy © Complete Tuition Ltd 2017

Q1: Explain what a biotic factor is.

_____

(1 mark)

Q2: Give 3 examples of abiotic factors.

1. _____
2. _____
3. _____

(3 marks)

Q3: Describe how temperature can be a limiting factor in plant growth and the effect seen in animals.

_____

_____

_____

_____

_____

(3 marks)

Q4: Give an example of an abiotic factor affecting the type of fish seen in deep water.

_____

(1 mark)

Maths Made Easy © Complete Tuition Ltd 2017

Q5:

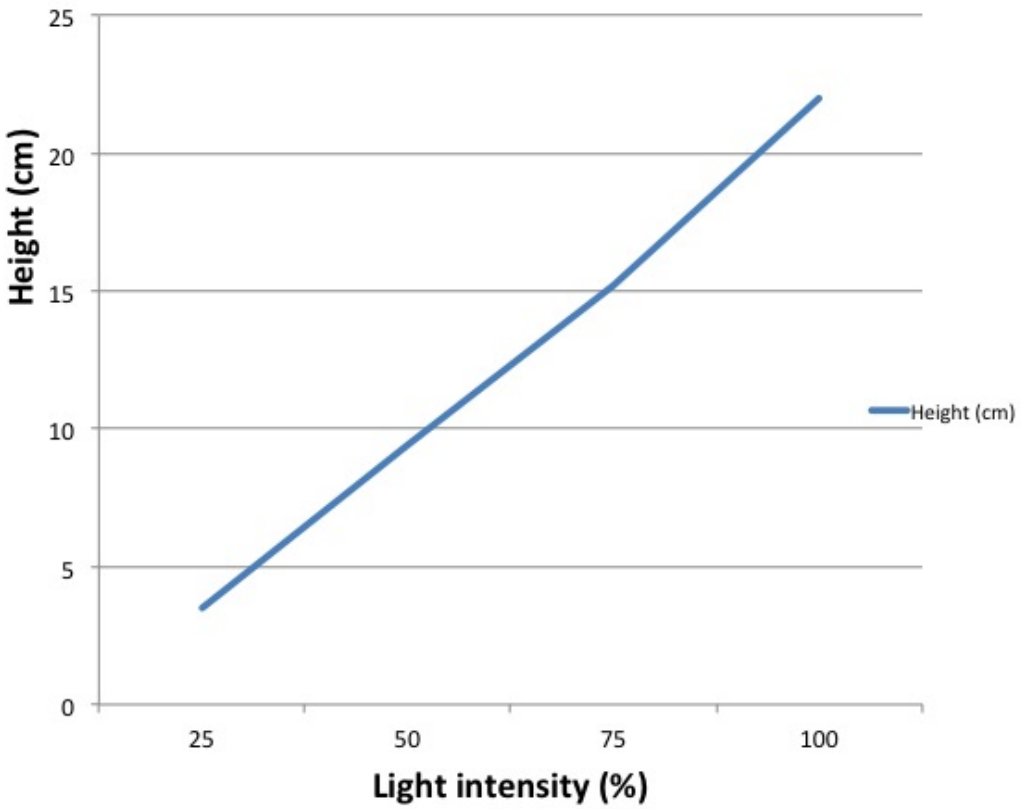

The graph below shows the growth seen in a plant exposed to varying light levels.

i) Describe the results seen in the graph above.

_____

_____

(2 marks)

i) From the information shown in the graph what can be concluded from the graph?

_____

(1 mark)

Q6: Give an explanation of a biotic factor.

_____

(1 mark)

Q7: Give 2 examples of biotic factors.

1. _____
2. _____

(2 marks)

Maths Made Easy © Complete Tuition Ltd 2017

Q8: A new animal pathogen has been detected in an ancient oak woodland. Explain the possible affects on the communities present in the Oak woodland.

(2 marks)

Q9: Explain the term interspecific competition.

(1 mark)

Q10:

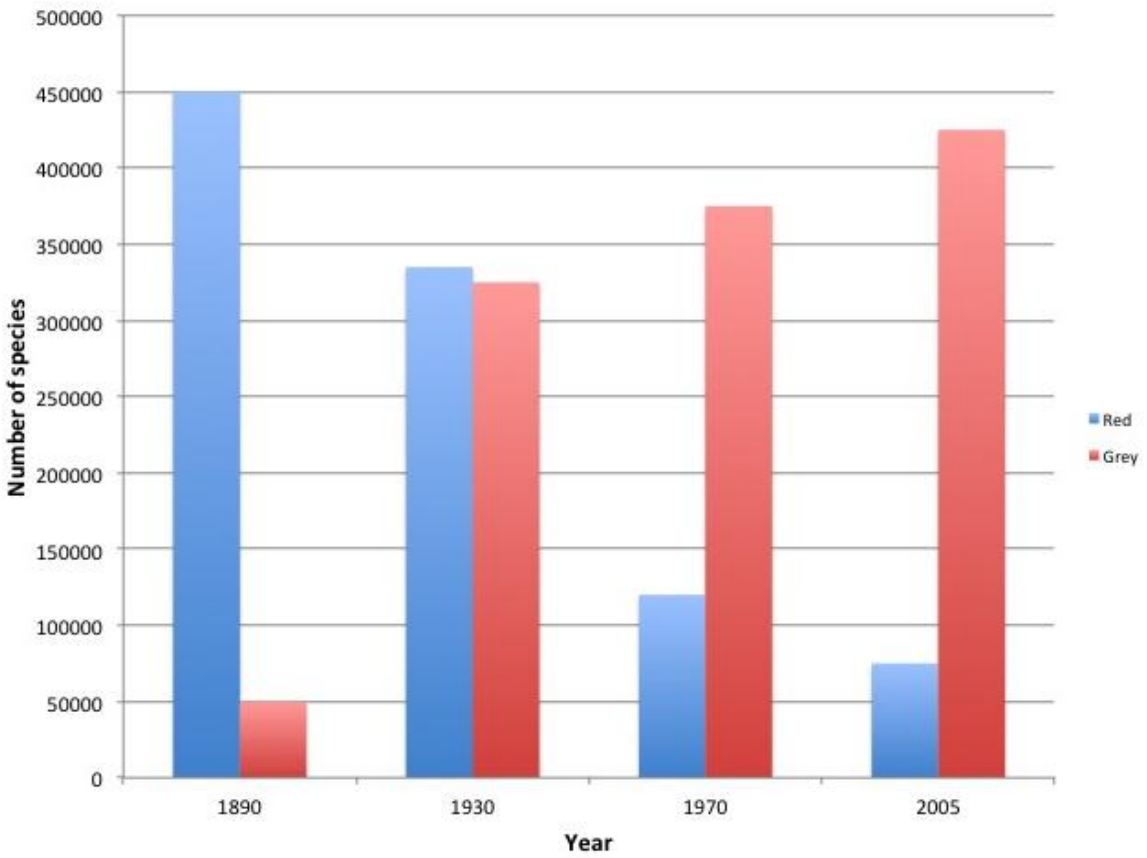

i) Using the graph below explain the interspecific competition between red and grey squirrels.

(4 marks)

ii) Due to the increase in grey squirrels, protection schemes for red squirrels have been put in place.

Give an example of how schemes are working to protect red squirrel populations.

_____

(1 mark)

Maths Made Easy © Complete Tuition Ltd 2017