AQA, OCR, Edexcel

GCSE Science

GCSE Biology

Health Issues Questions

Name:

Mathsmadeeasy.co.uk

Total Marks: /20

Maths Made Easy © Complete Tuition Ltd 2017

Q1: Give a description of health as defined by the World Health Organisation.

(3 marks)

Q2: Give a definition and an example of a communicable disease.

(2 marks)

Q3: Give a definition and an example of a non-communicable disease.

(2 marks)

Q4: A patient is a long-term smoker. Explain why the patient is prone to communicable lung infections.

(2 marks)

Maths Made Easy © Complete Tuition Ltd 2017

Q5: Draw a line to the correct description.

	Treated with pesticides
Influenza	Can be spread by coughs and sneezes
Malaria	Spread by poor hand hygiene
Cholera	Spread during the life cycle of an insect
	Spread though poor water sanitation

(3 marks)

Maths Made Easy © Complete Tuition Ltd 2017

Q6:

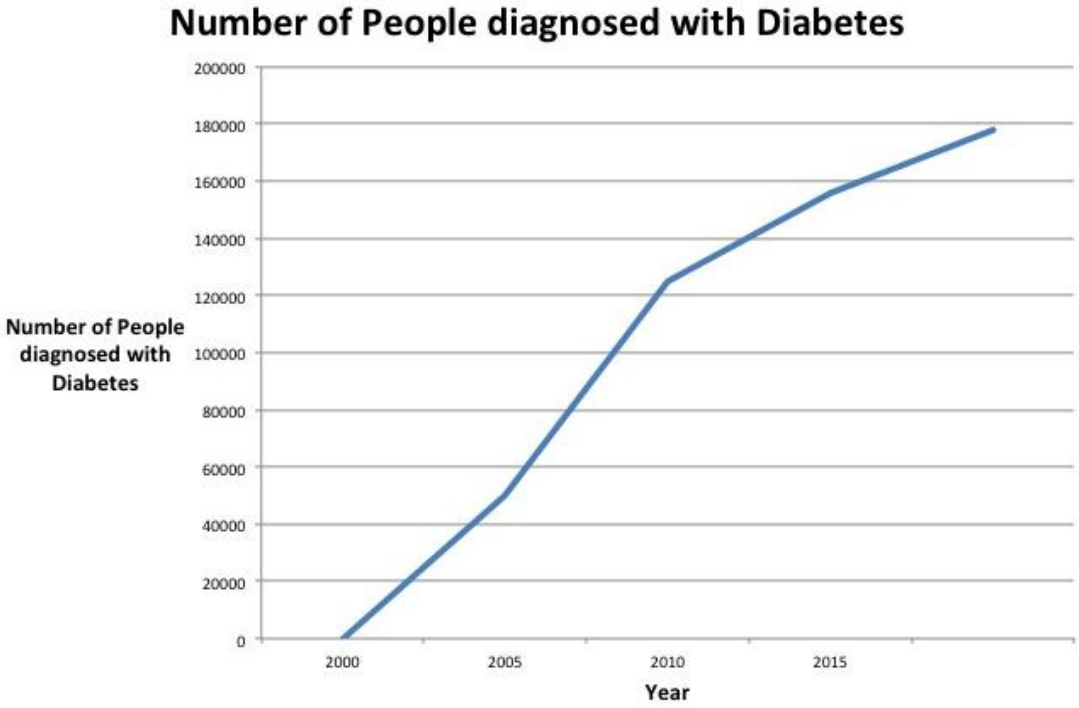

Figure 1 shows the number of new cases of diabetes diagnosed

i) Describe the trend seen in the incidence of diabetes.

_____

_____

_____

_____

(2 marks)

ii) Give an example of ways the incidence of diabetes could be reduced.

_____

(1 mark)

Maths Made Easy © Complete Tuition Ltd 2017

Q7:

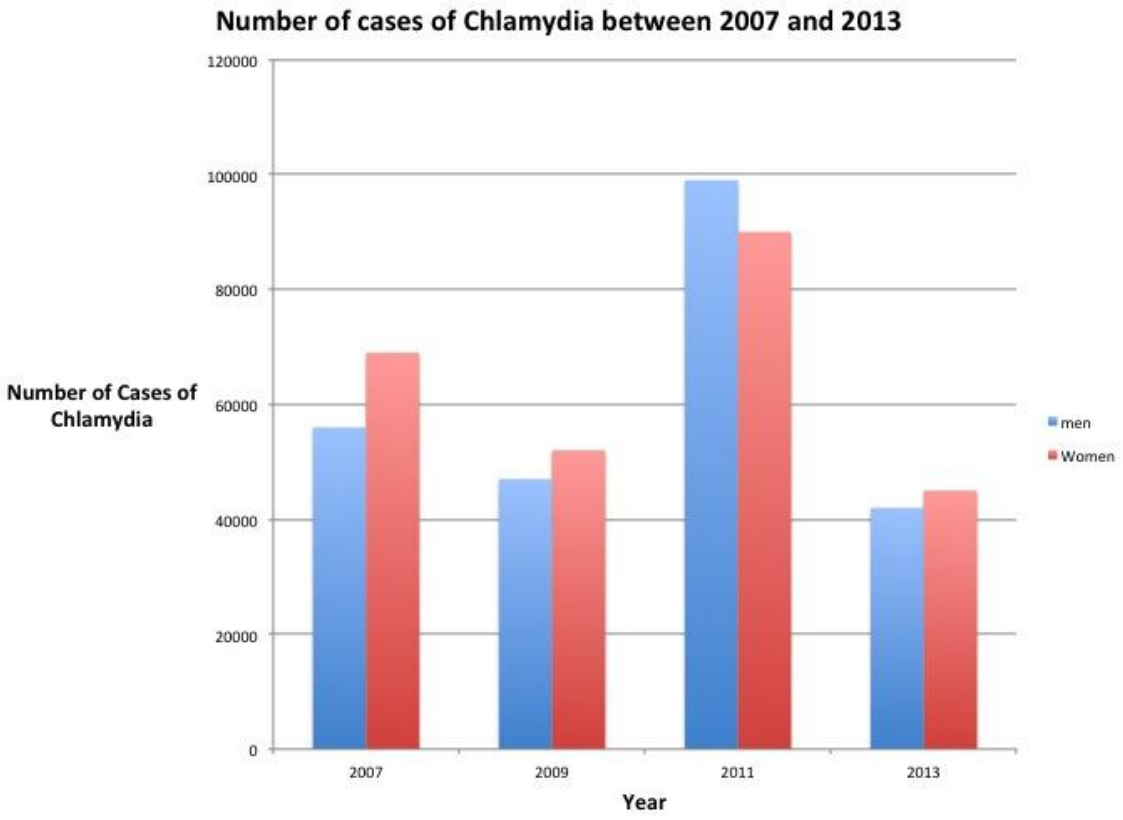

Figure 2 shows chlamydia infection rates in men and women.

i) Discuss the incidence of chlamydia in men between 2007 and 2013.

(2 marks)

ii) Give suggestions as to the reduction in cases in both men and women in 2013.

(2 marks)

Maths Made Easy © Complete Tuition Ltd 2017

iii) Chlamydia is a treatable sexually transmitted infection. How would a chlamydia patient be treated?

_____

(1 mark)

Maths Made Easy © Complete Tuition Ltd 2017